Nombre:

Encuentra el área de cada sección sombreada. Cada bloque tiene 1 unidad cuadrada (u^2)

1)

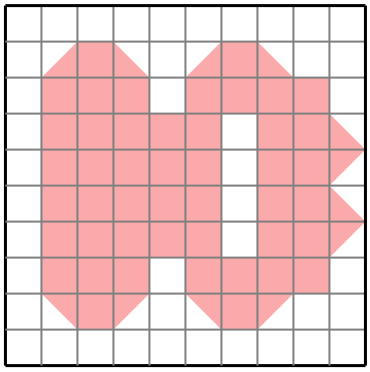

2)

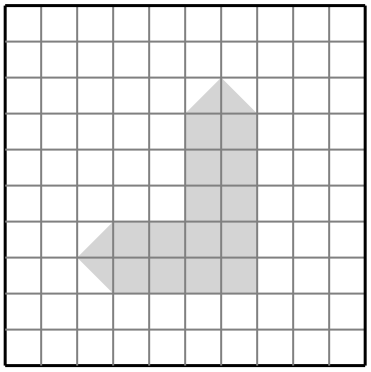

3)

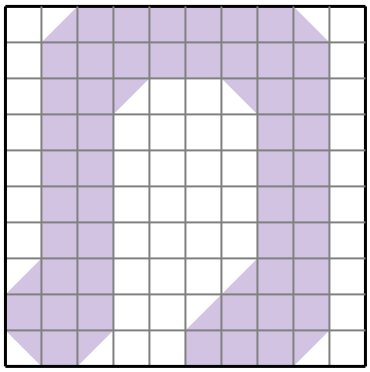

4)

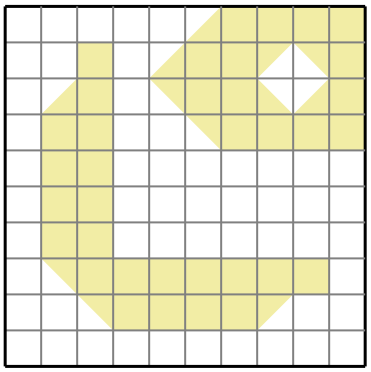

5)

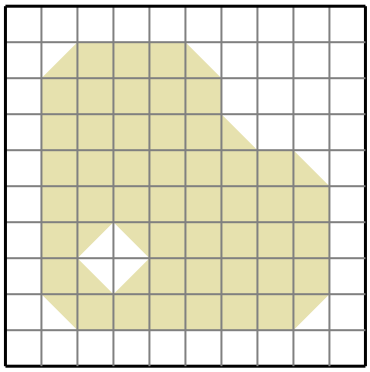

6)

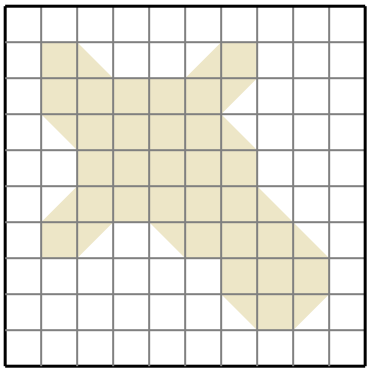

7)

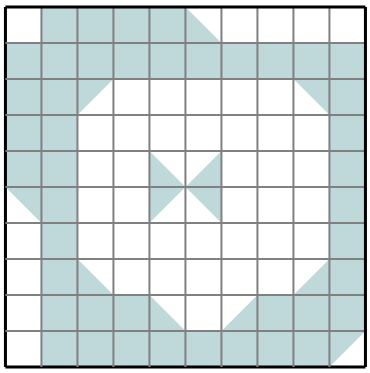

8)

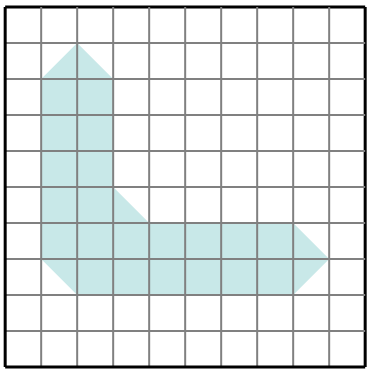

Respuestas

1. _____
2. _____
3. _____
4. _____
5. _____
6. _____
7. _____
8. _____

1-8	88	75	63	50	38	25	13	0

Nombre: **Clave De Respuestas**

Encuentra el área de cada sección sombreada. Cada bloque tiene 1 unidad cuadrada (u^2)

1)

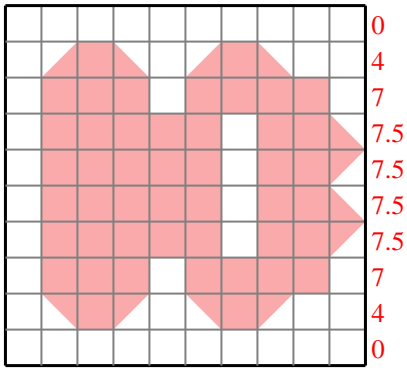

0
4
7
7.5
7.5
7.5
7.5
7
4
0

2)

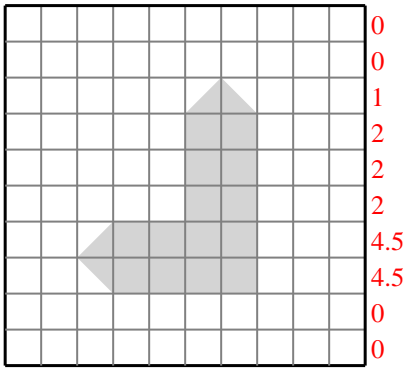

0
0
1
2
2
2
4.5
4.5
0
0

3)

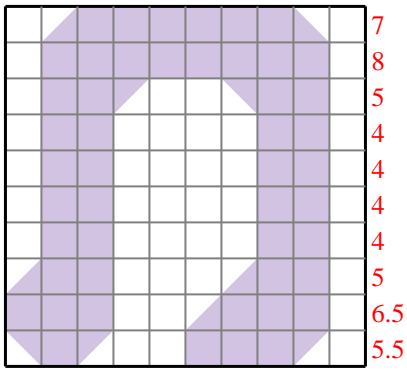

7
8
5
4
4
4
4
5
6.5
5.5

4)

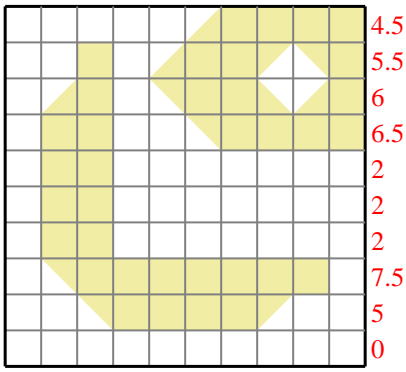

4.5
5.5
6
6.5
2
2
2
7.5
5
0

5)

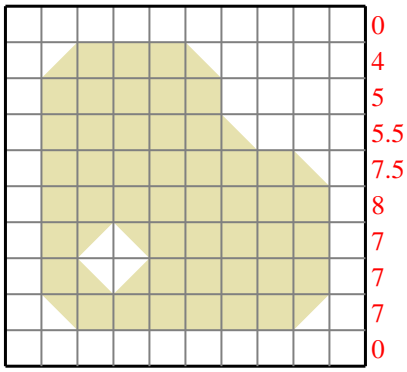

0
4
5
5.5
7.5
8
7
7
7
0

6)

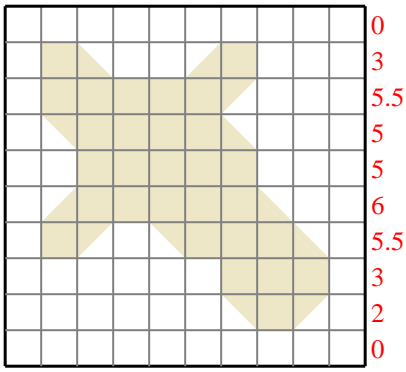

0
3
5.5
5
5
6
5.5
3
2
0

7)

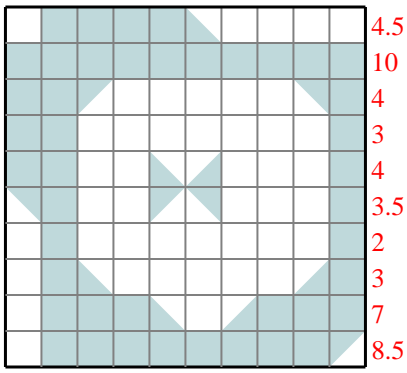

4.5
10
4
3
4
3.5
2
3
7
8.5

8)

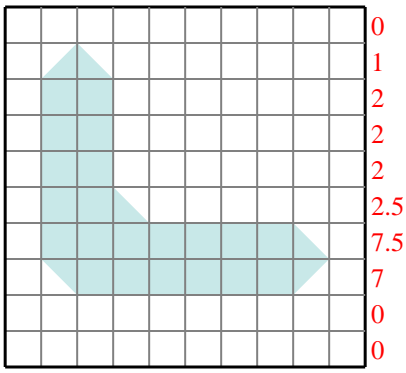

0
1
2
2
2
2.5
7.5
7
0
0

Respuestas

1. **52 u^2**
2. **16 u^2**
3. **53 u^2**
4. **41 u^2**
5. **51 u^2**
6. **35 u^2**
7. **49.5 u^2**
8. **24 u^2**

1-8	88	75	63	50	38	25	13	0