Contando Grupos de Diez

Nombre:

Determina la cantidad de grupos de diez. Luego encuentra el número total de bloques más pequeños.

Ej)

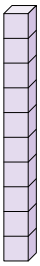

1)

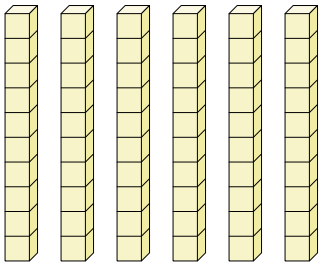

2)

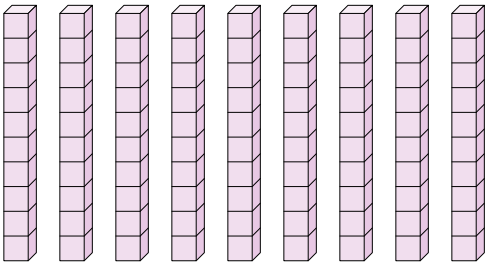

3)

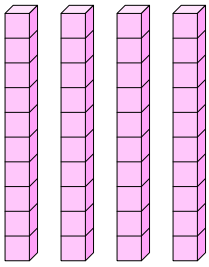

4)

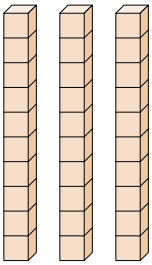

5)

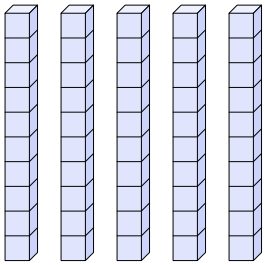

6)

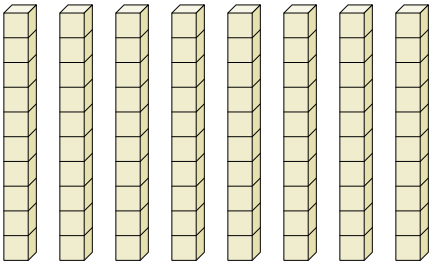

7)

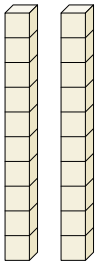

8)

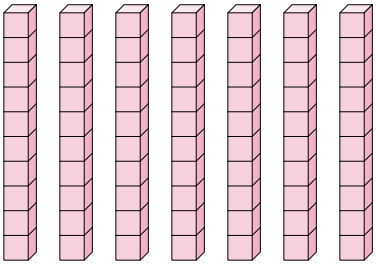

Respuestas

Ej.	1	10
1.		
2.		
3.		
4.		
5.		
6.		
7.		
8.		

1-8	88	75	63	50	38	25	13	0

Nombre: **Clave De Respuestas**

Determina la cantidad de grupos de diez. Luego encuentra el número total de bloques más pequeños.

Ej)

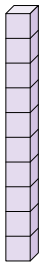

1)

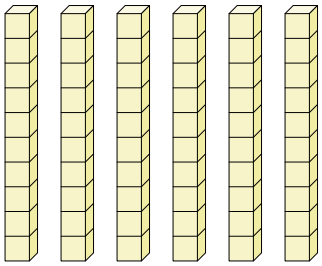

2)

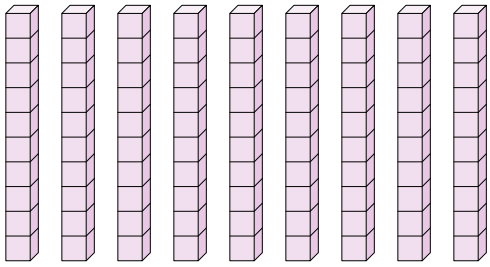

3)

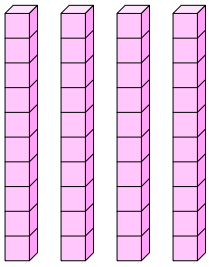

4)

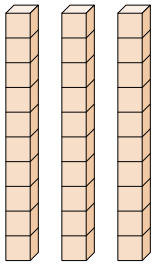

5)

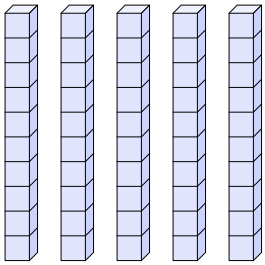

6)

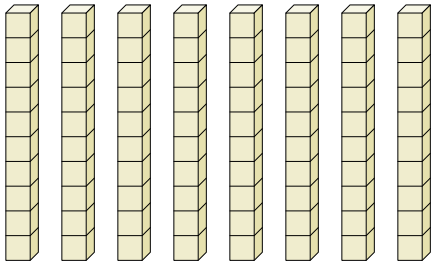

7)

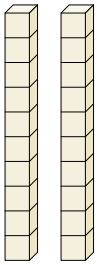

8)

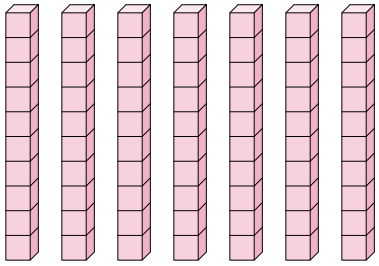

Respuestas

Ej.	1	10
1.	6	60
2.	9	90
3.	4	40
4.	3	30
5.	5	50
6.	8	80
7.	2	20
8.	7	70

1-8	88	75	63	50	38	25	13	0