Contando Objetos

Nombre:

**Cuenta la cantidad de cada de los diferentes objetivos.**

1) 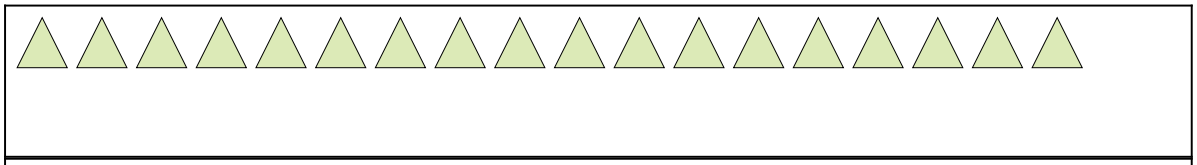

2) 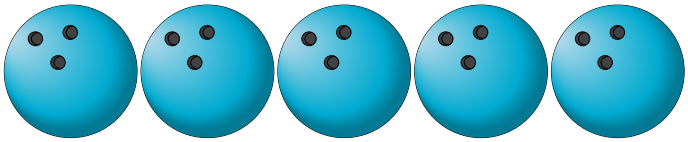

3) 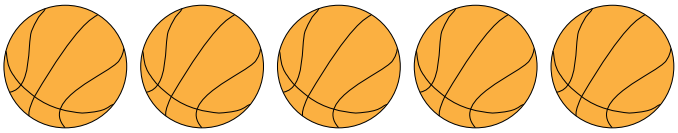

4) 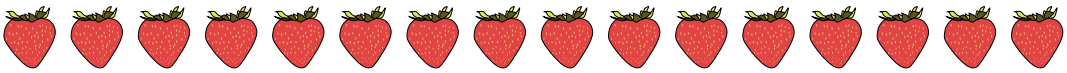

5) 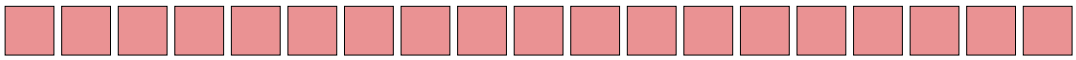

6) 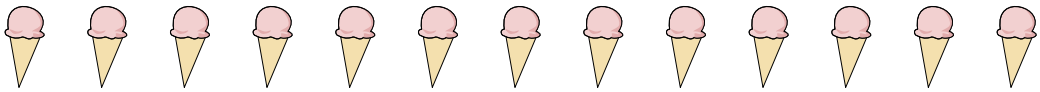

7) 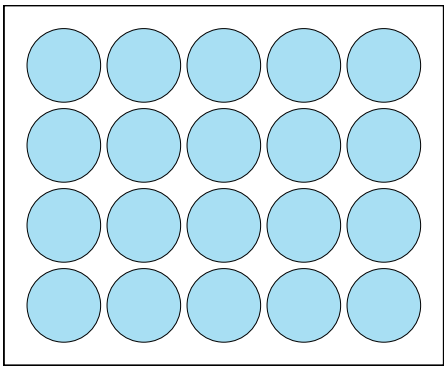

8) 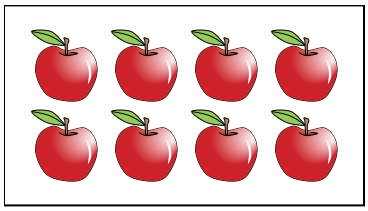

9) 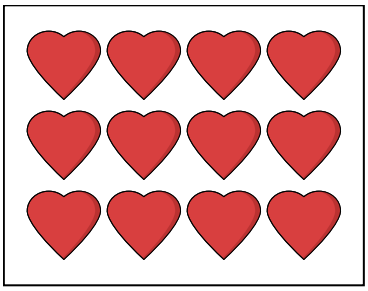

10) 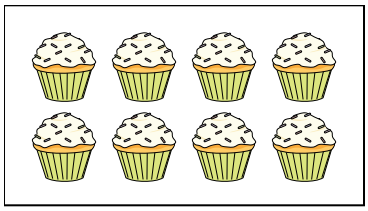

**Respuestas**

1. _____
2. _____
3. _____
4. _____
5. _____
6. _____
7. _____
8. _____
9. _____
10. _____



| 1-10 | 90 | 80 | 70 | 60 | 50 | 40 | 30 | 20 | 10 | 0 |
|---|---|---|---|---|---|---|---|---|---|---|

Nombre: **Clave De Respuestas**

**Cuenta la cantidad de cada de los diferentes objetivos.**

1) 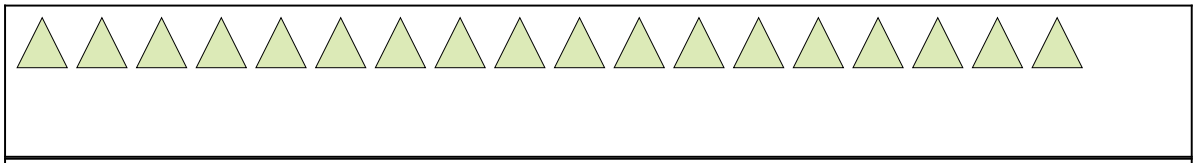

2) 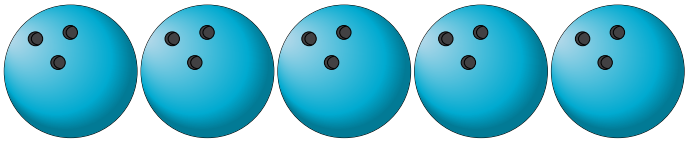

3) 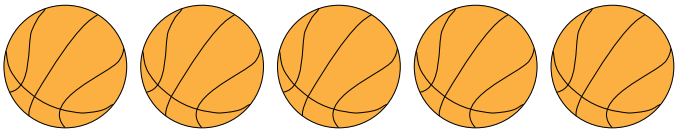

4) 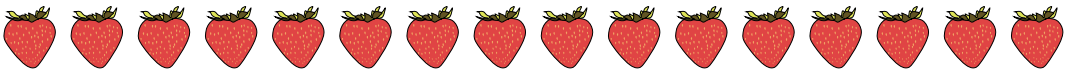

5) 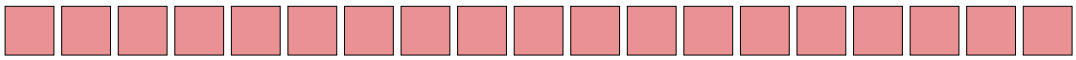

6) 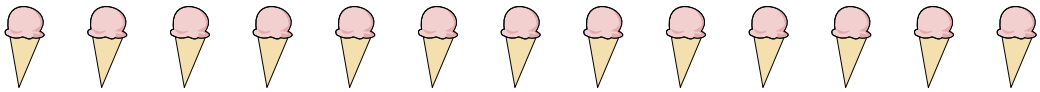

7) 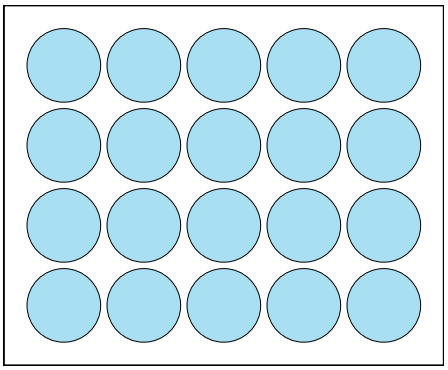

8) 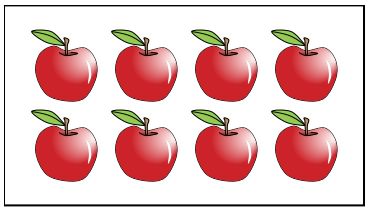

9) 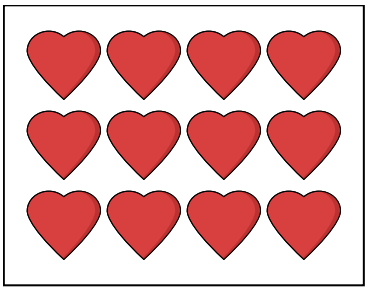

10) 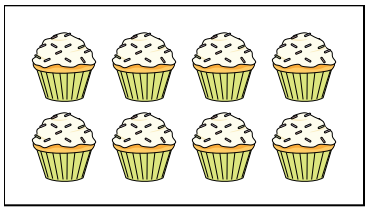

**Respuestas**

1. **18**
2. **5**
3. **5**
4. **16**
5. **19**
6. **13**
7. **20**
8. **8**
9. **12**
10. **8**



| 1-10 | 90 | 80 | 70 | 60 | 50 | 40 | 30 | 20 | 10 | 0 |
|---|---|---|---|---|---|---|---|---|---|---|