Contando Objetos Nombre:

Cuenta la cantidad de cada de los diferentes objetivos.

1)

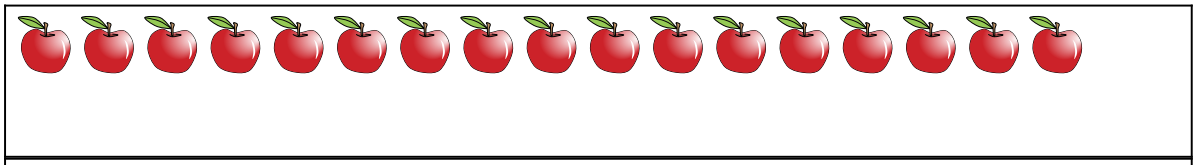

2)

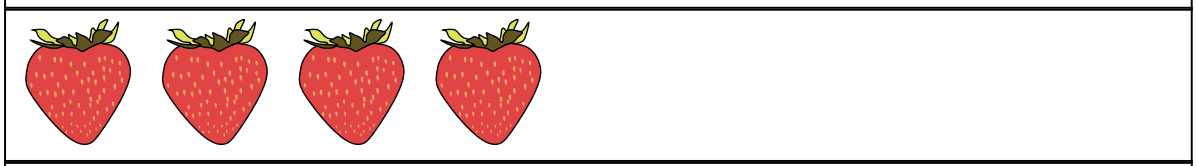

3)

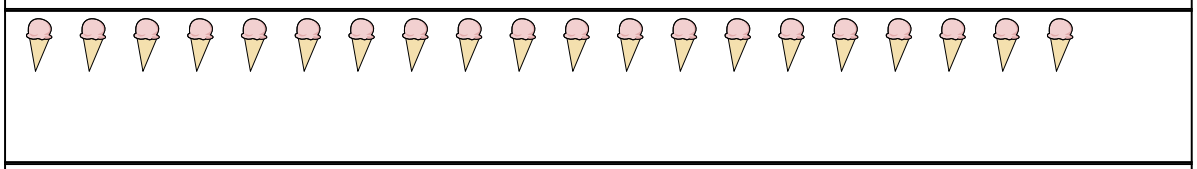

4)

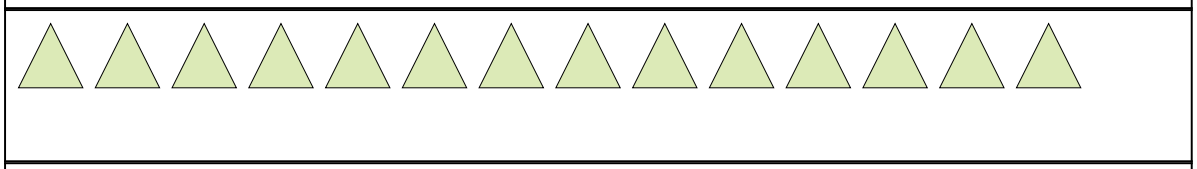

5)

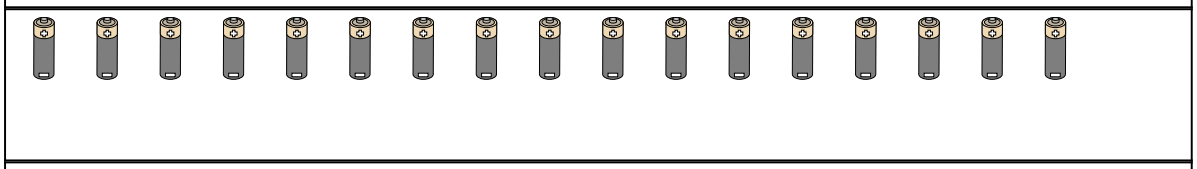

6)

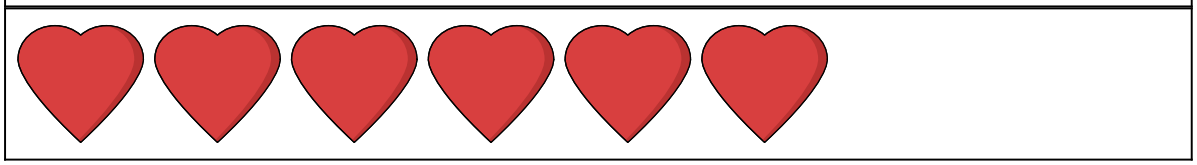

7)

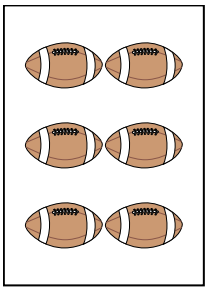

8)

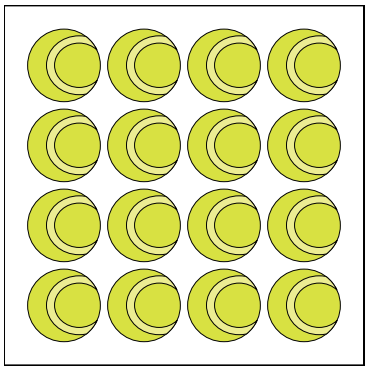

9)

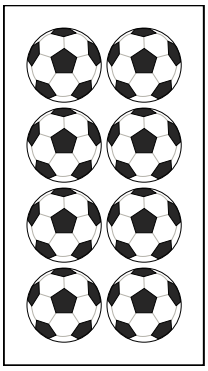

10)

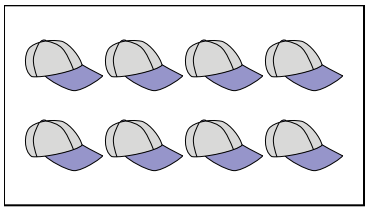

Respuestas

1. _____
2. _____
3. _____
4. _____
5. _____
6. _____
7. _____
8. _____
9. _____
10. _____

1-10	90	80	70	60	50	40	30	20	10	0

Contando Objetos

Nombre: **Clave De Respuestas**

Cuenta la cantidad de cada de los diferentes objetivos.

1) 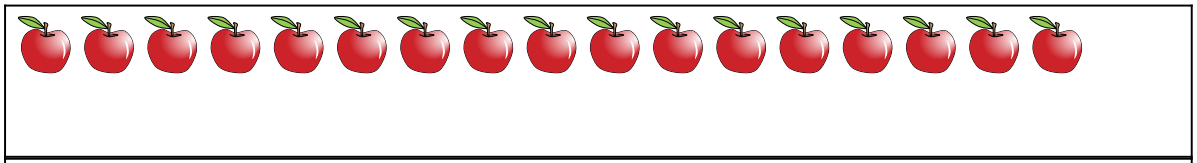

2) 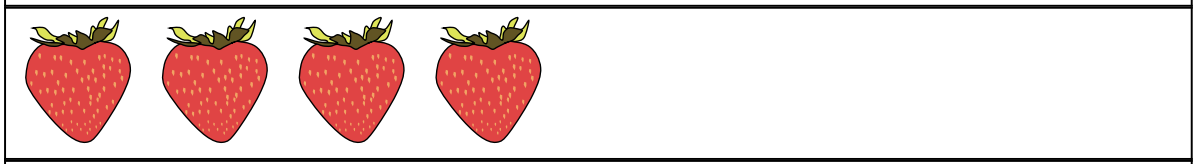

3) 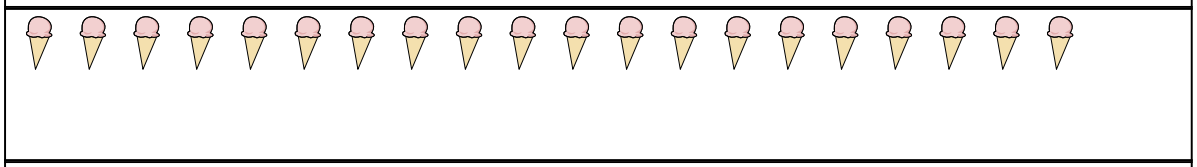

4) 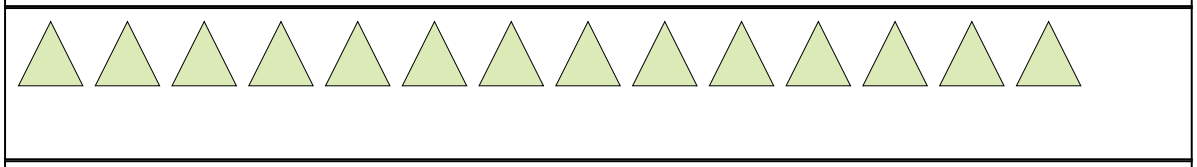

5) 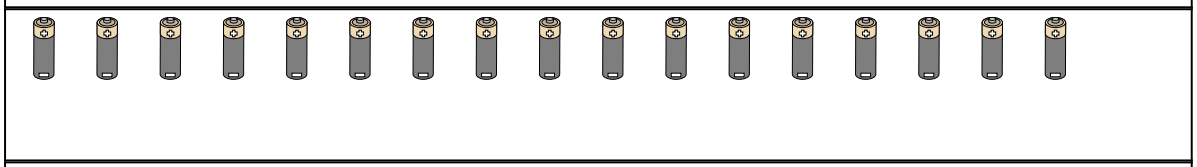

6) 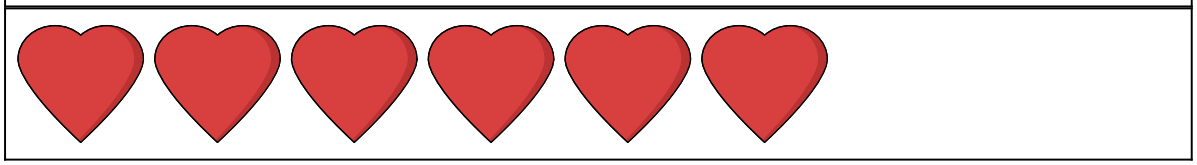

7) 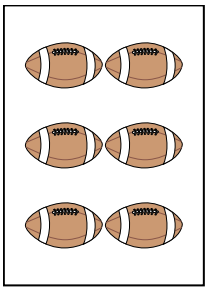

8) 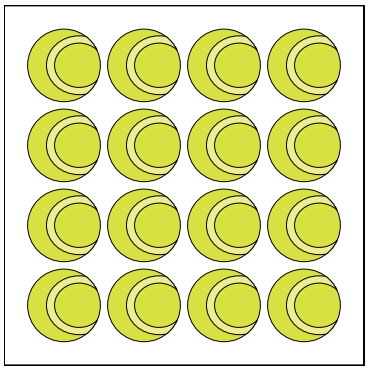

9) 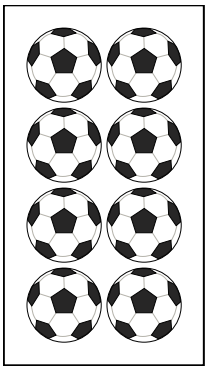

10) 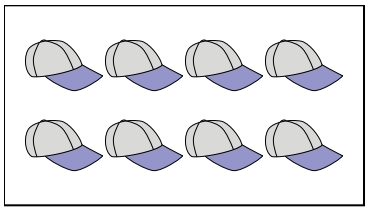

Respuestas

1. **17**
2. **4**
3. **20**
4. **14**
5. **17**
6. **6**
7. **6**
8. **16**
9. **8**
10. **8**

1-10	90	80	70	60	50	40	30	20	10	0