Contando Objetos

Nombre:

Cuenta la cantidad de cada de los diferentes objetivos.

1) 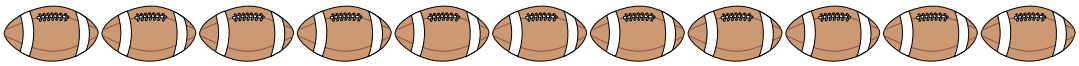

2) 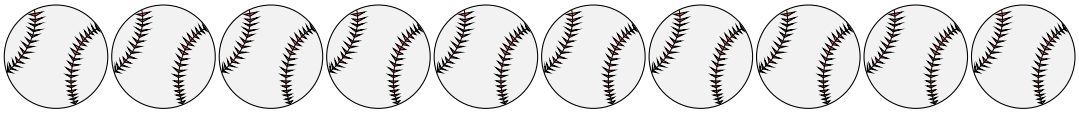

3) 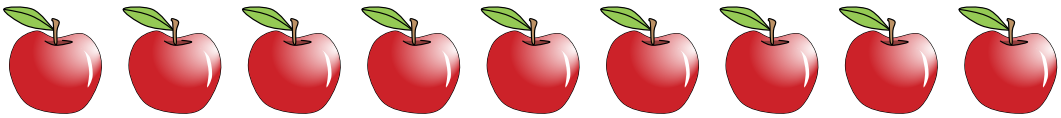

4) 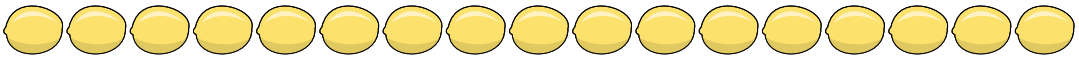

5) 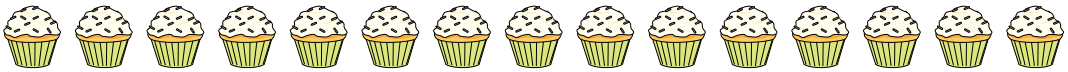

6) 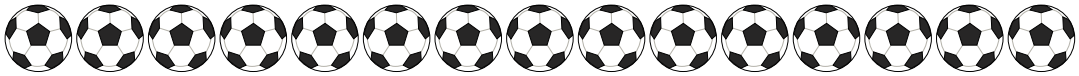

7) 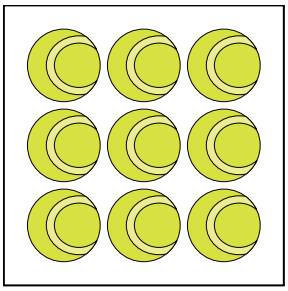

8) 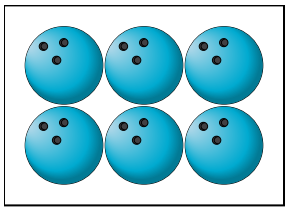

9) 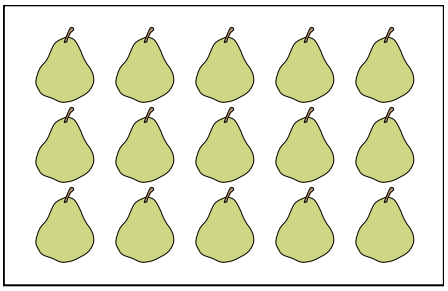

10) 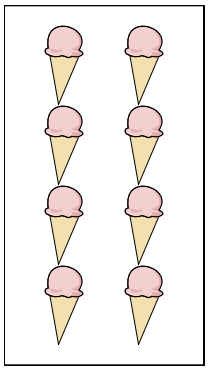

Respuestas

1. _____
2. _____
3. _____
4. _____
5. _____
6. _____
7. _____
8. _____
9. _____
10. _____

Contando Objetos

Nombre: **Clave De Respuestas**

Cuenta la cantidad de cada de los diferentes objetivos.

1) 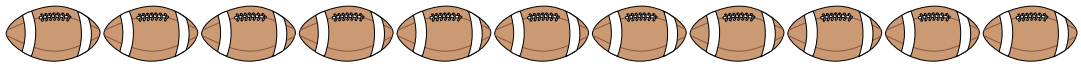

2) 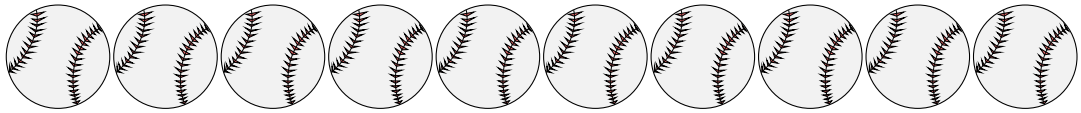

3) 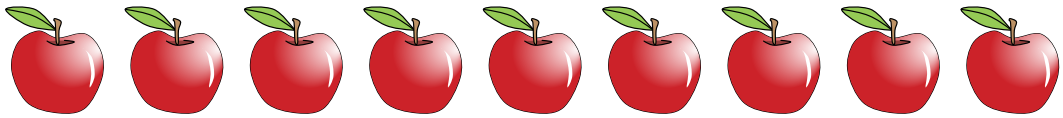

4) 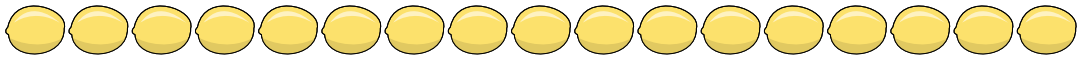

5) 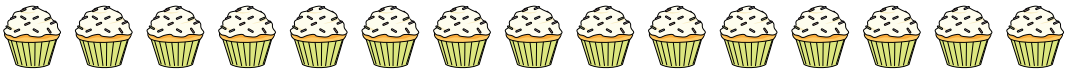

6) 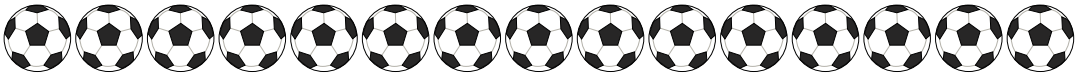

7) 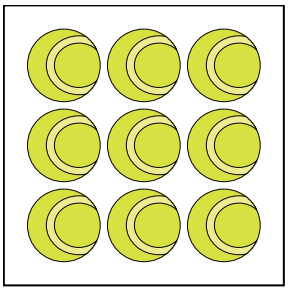

8) 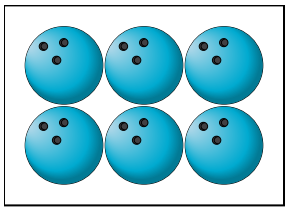

9) 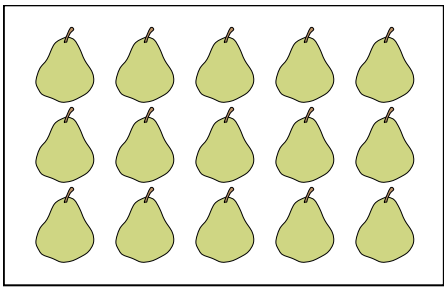

10) 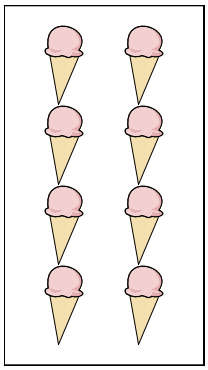

Respuestas

1. **11**
2. **10**
3. **9**
4. **17**
5. **15**
6. **15**
7. **9**
8. **6**
9. **15**
10. **8**

1-10	90	80	70	60	50	40	30	20	10	0