Determina el valor decimal (visual) Nombre:

Determina la cantidad sombreada del total. Escribe tu respuesta como un decimal.

1) 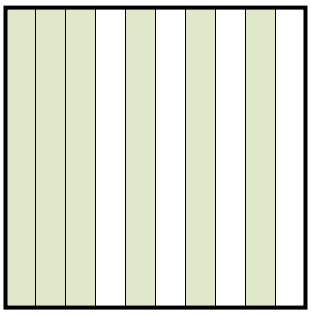

2) 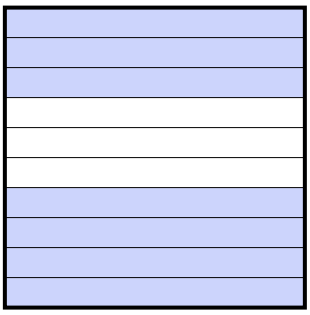

3) 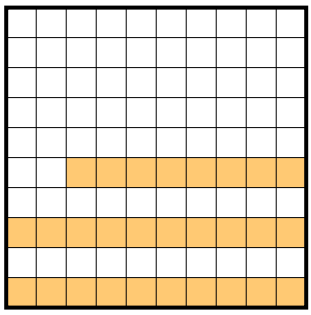

4) 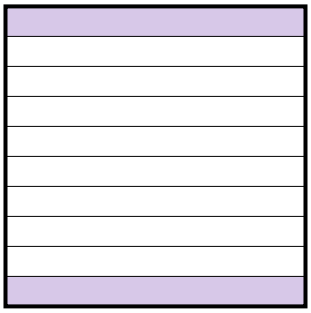

5) 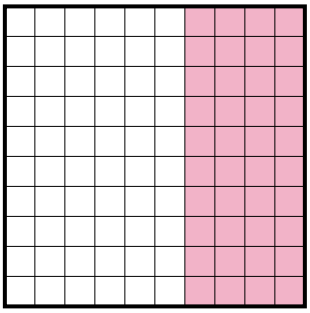

6) 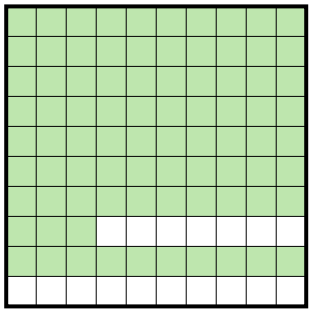

7) 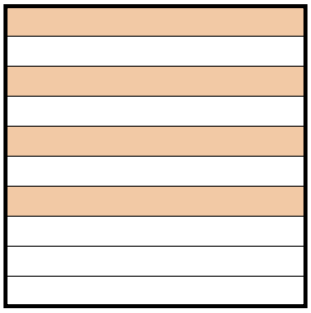

8) 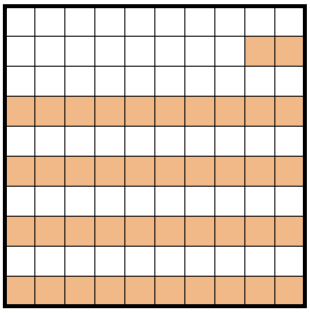

9) 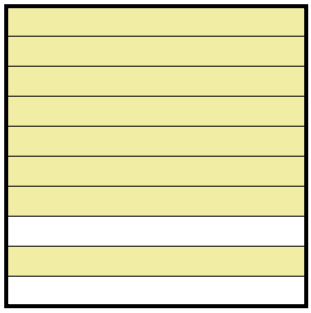

10) 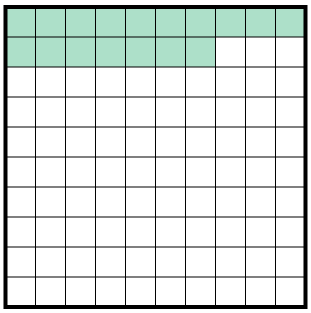

11) 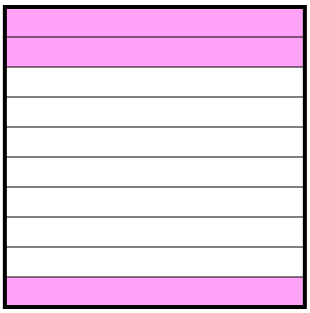

12) 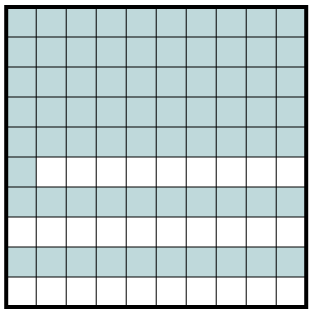

Respuestas

1. _____
2. _____
3. _____
4. _____
5. _____
6. _____
7. _____
8. _____
9. _____
10. _____
11. _____
12. _____

1-10	92	83	75	67	58	50	42	33	25	17
11-12	8	0								

Determina el valor decimal (visual)

Nombre: **Clave De Respuestas**

Determina la cantidad sombreada del total. Escribe tu respuesta como un decimal.

1)

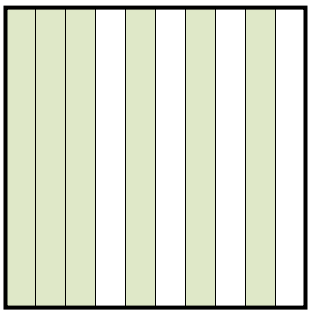

2)

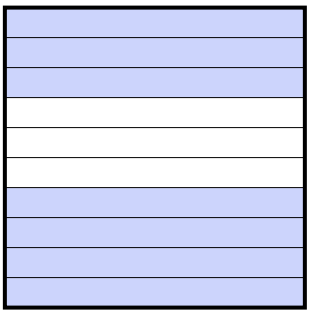

3)

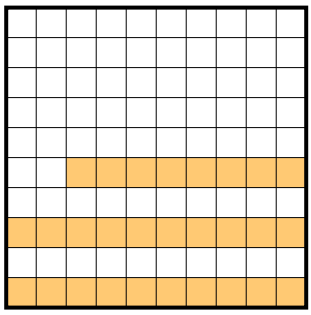

4)

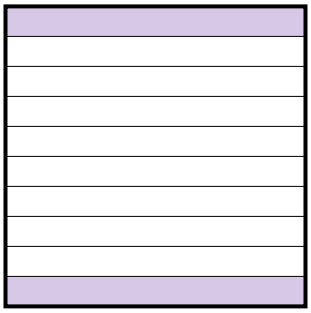

5)

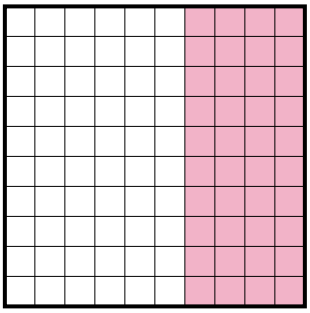

6)

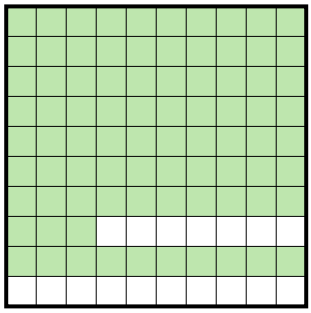

7)

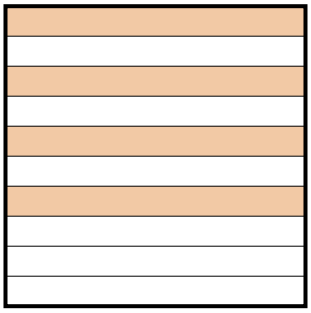

8)

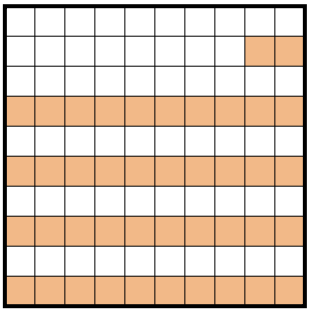

9)

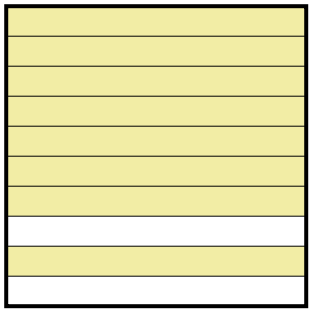

10)

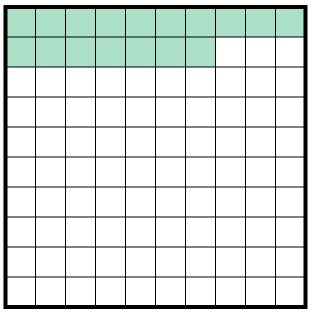

11)

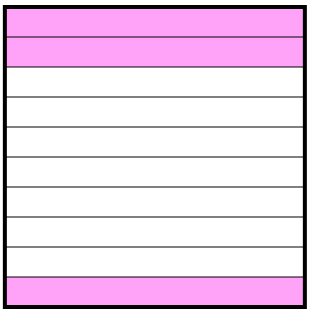

12)

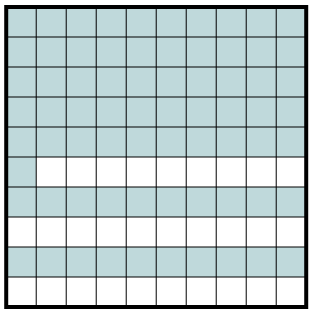

Respuestas

1. **0.6**
2. **0.7**
3. **0.28**
4. **0.2**
5. **0.4**
6. **0.83**
7. **0.4**
8. **0.42**
9. **0.8**
10. **0.17**
11. **0.3**
12. **0.71**

1-10	92	83	75	67	58	50	42	33	25	17
11-12	8	0								