Comparando las longitudes de objetos

Nombre:

Ordenar los objetos del más chico al más grande

1)

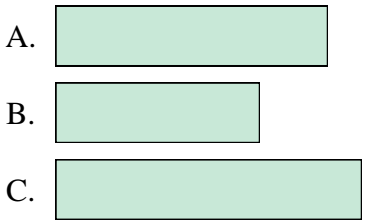

2)

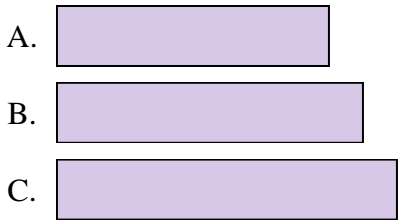

3)

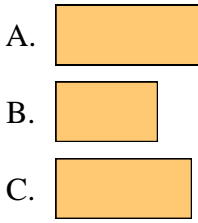

4)

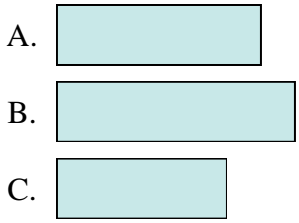

5)

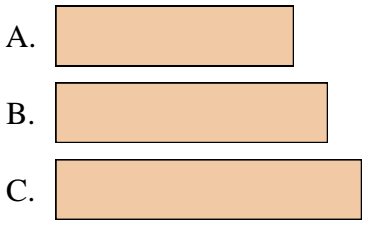

6)

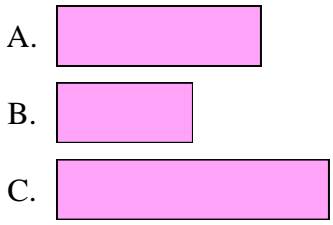

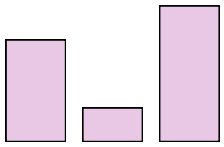

7) A. B. C.

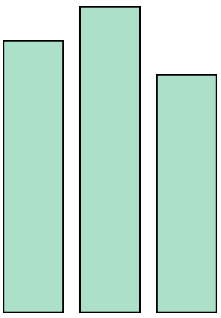

8) A. B. C.

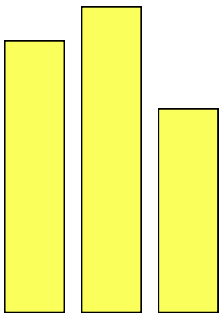

9) A. B. C.

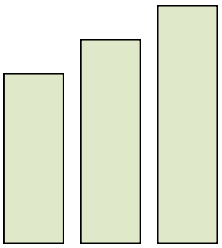

10) A. B. C.

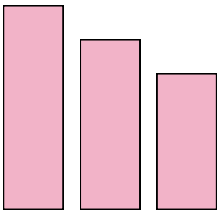

11) A. B. C.

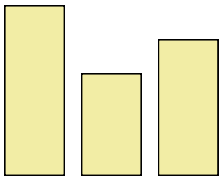

12) A. B. C.

Respuestas

1. _____
2. _____
3. _____
4. _____
5. _____
6. _____
7. _____
8. _____
9. _____
10. _____
11. _____
12. _____

1-10	92	83	75	67	58	50	42	33	25	17
11-12	8	0								

Comparando las longitudes de objetos

Nombre: **Clave De Respuestas**

Ordenar los objetos del más chico al más grande

1) A. B. C.

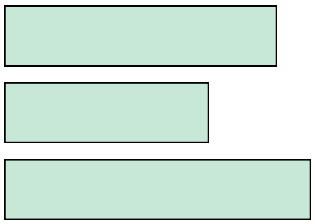

2) A. B. C.

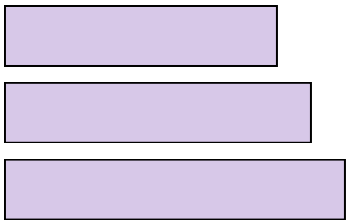

3) A. B. C.

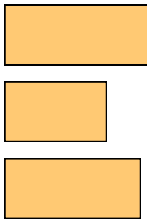

4) A. B. C.

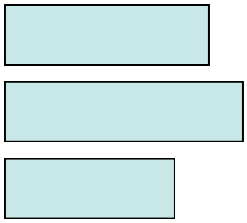

5) A. B. C.

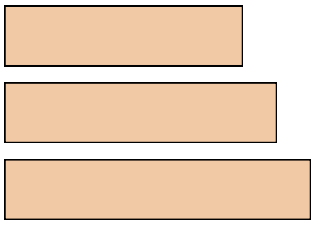

6) A. B. C.

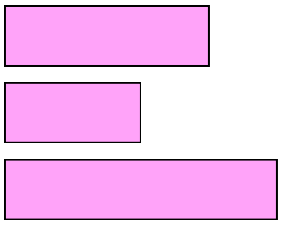

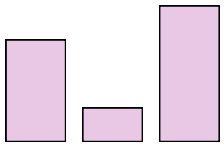

7) A. B. C.

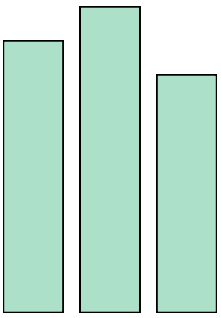

8) A. B. C.

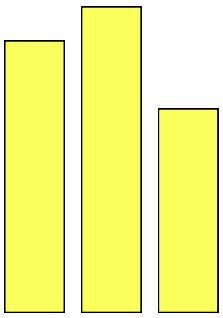

9) A. B. C.

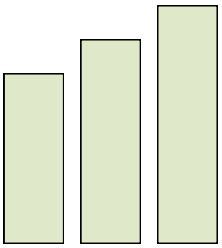

10) A. B. C.

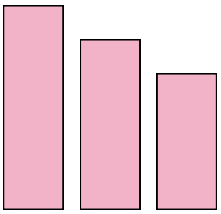

11) A. B. C.

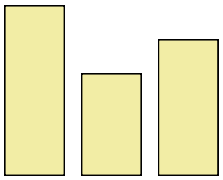

12) A. B. C.

Respuestas

1. **B, A, C**
2. **A, B, C**
3. **B, C, A**
4. **C, A, B**
5. **A, B, C**
6. **B, A, C**
7. **B, A, C**
8. **C, A, B**
9. **C, A, B**
10. **A, B, C**
11. **C, B, A**
12. **B, C, A**

1-10	92	83	75	67	58	50	42	33	25	17
11-12	8	0								