Re-escribiendo Problemas de Multiplicación

Nombre:

Expresar cada grupo como un problema de multiplicación.

Ej)

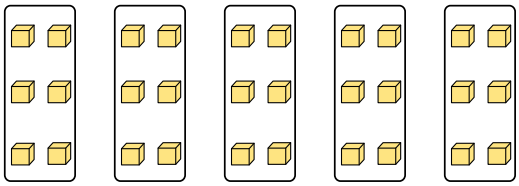

1)

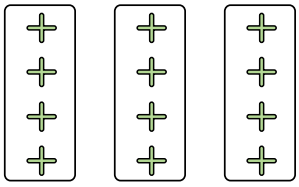

2)

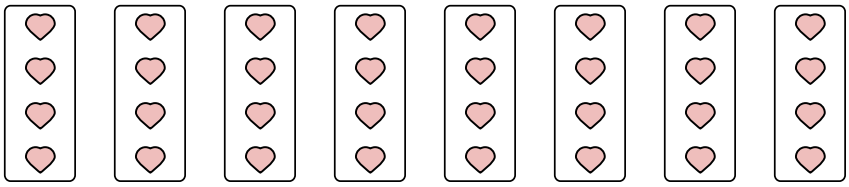

3)

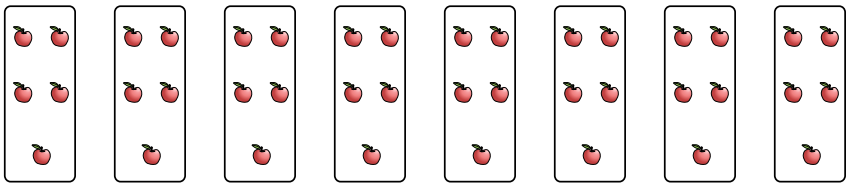

4)

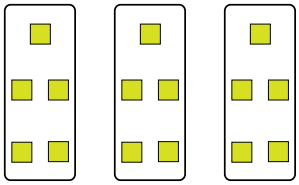

5)

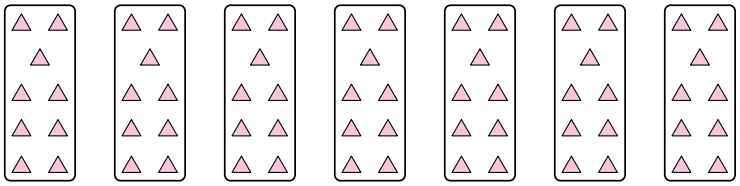

6)

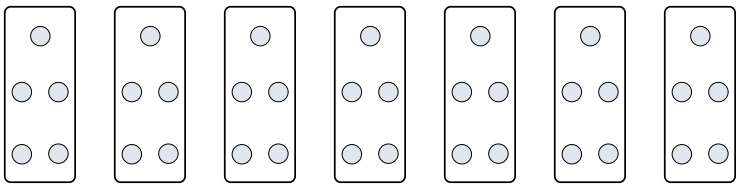

7)

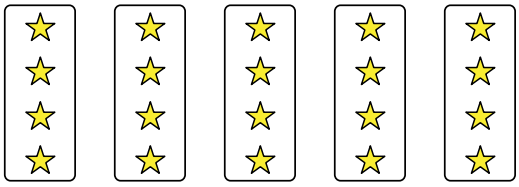

8)

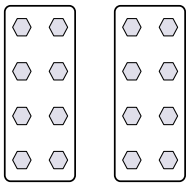

Respuestas

Ej. 5×6=30

1. _____

2. _____

3. _____

4. _____

5. _____

6. _____

7. _____

8. _____

1-8	88	75	63	50	38	25	13	0

Re-escribiendo Problemas de Multiplicación Nombre: **Clave De Respuestas**

Expresar cada grupo como un problema de multiplicación.

Ej)

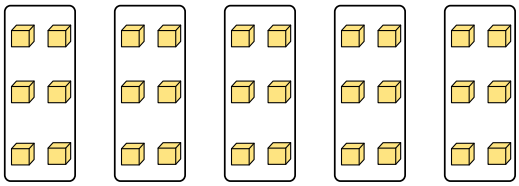

1)

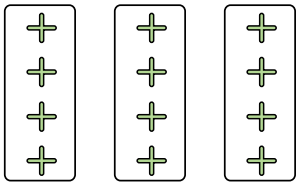

2)

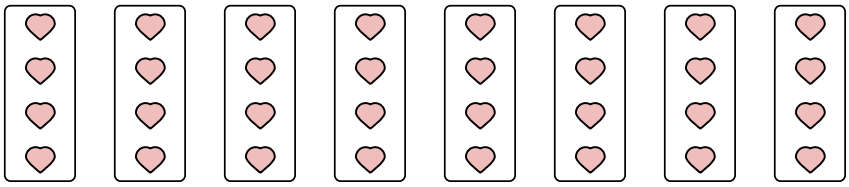

3)

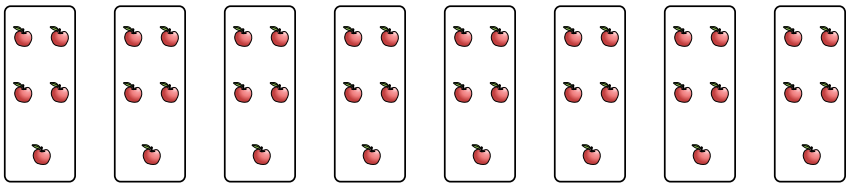

4)

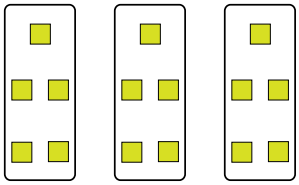

5)

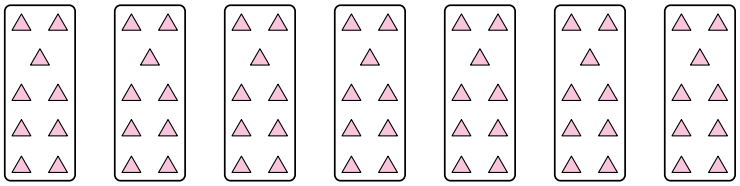

6)

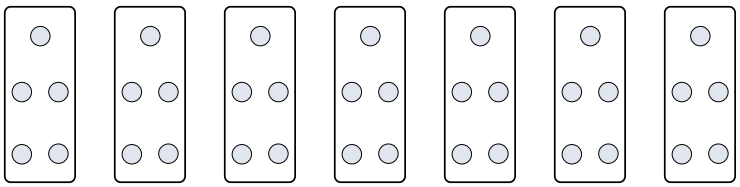

7)

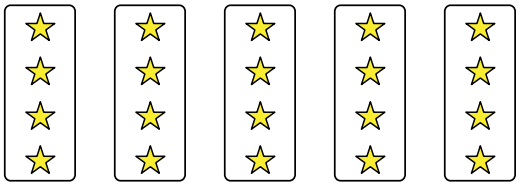

8)

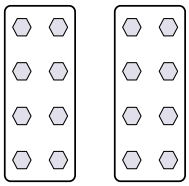

Respuestas

Ej. 5×6=30

1. 3×4=12
2. 8×4=32
3. 8×5=40
4. 3×5=15
5. 7×9=63
6. 7×5=35
7. 5×4=20
8. 2×8=16

1-8	88	75	63	50	38	25	13	0