Re-escribiendo Problemas de Multiplicación

Nombre:

Expresar cada grupo como un problema de multiplicación.

Ej) 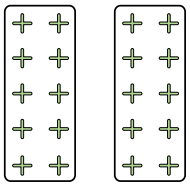

1) 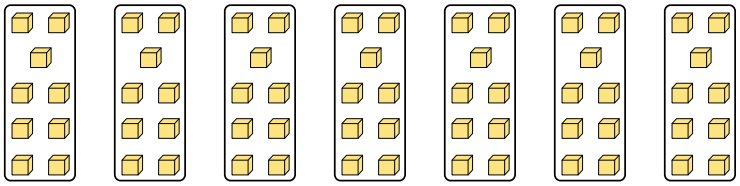

2) 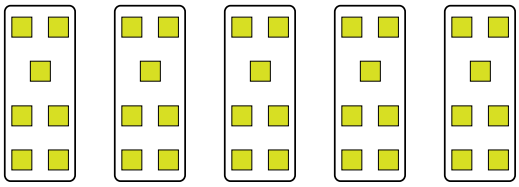

3) 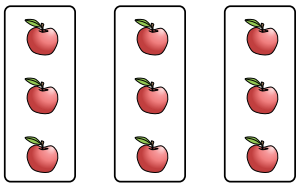

4) 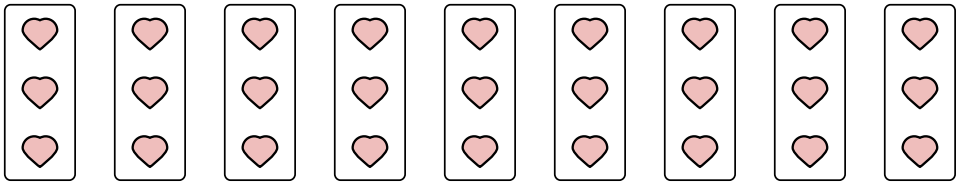

5) 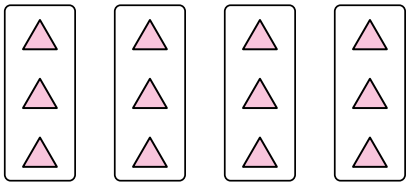

6) 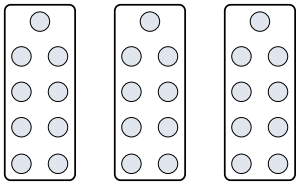

7) 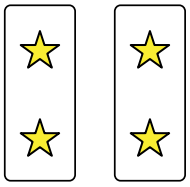

8) 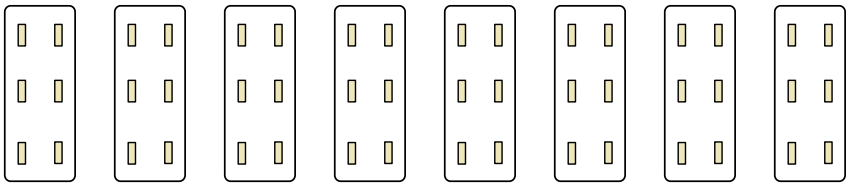

Respuestas

Ej. 2×10=20

1. _____
2. _____
3. _____
4. _____
5. _____
6. _____
7. _____
8. _____

1-8	88	75	63	50	38	25	13	0

Expresar cada grupo como un problema de multiplicación.

Ej) 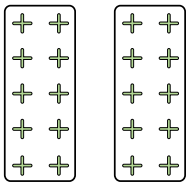

1) 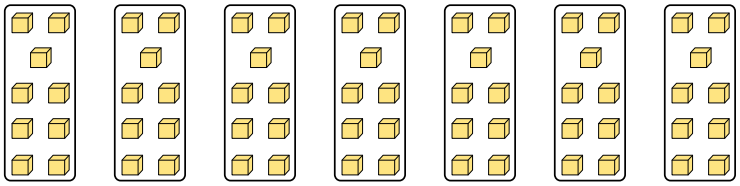

2) 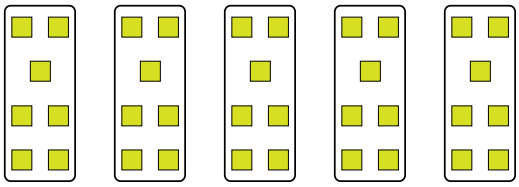

3) 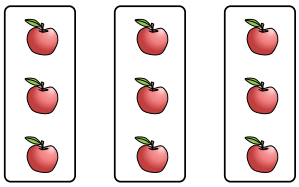

4) 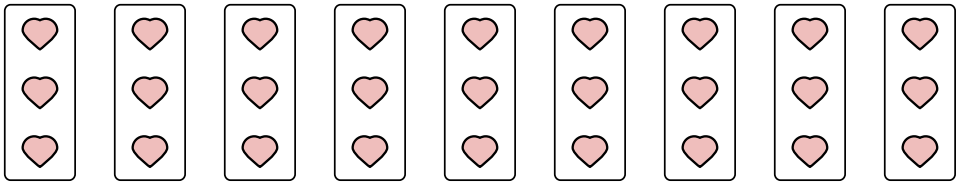

5) 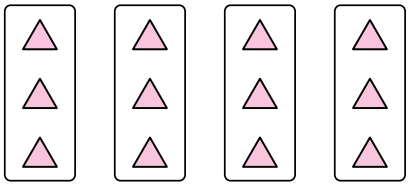

6) 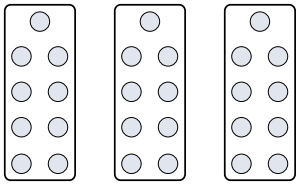

7) 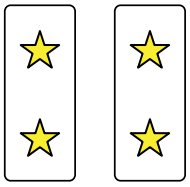

8) 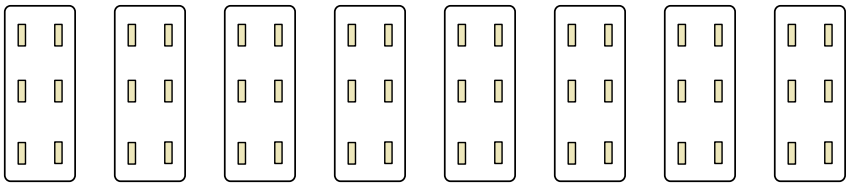

Respuestas

Ej. 2×10=20

1. 7×9=63
2. 5×7=35
3. 3×3=9
4. 9×3=27
5. 4×3=12
6. 3×9=27
7. 2×2=4
8. 8×6=48

1-8	88	75	63	50	38	25	13	0