Re-escribiendo Problemas de Multiplicación

Nombre:

Expresar cada grupo como un problema de multiplicación.

Ej) 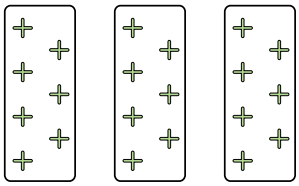

1) 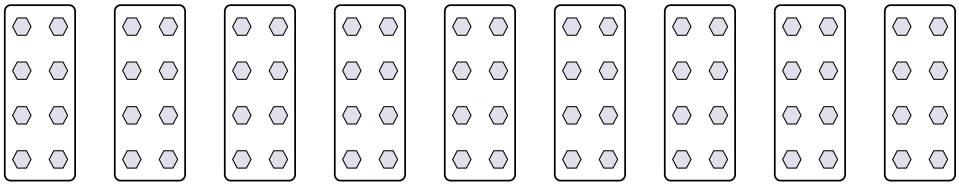

2) 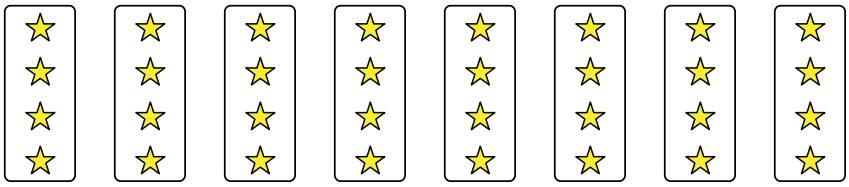

3) 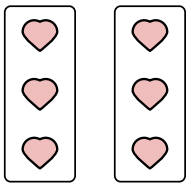

4) 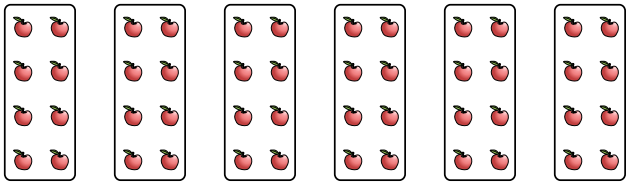

5) 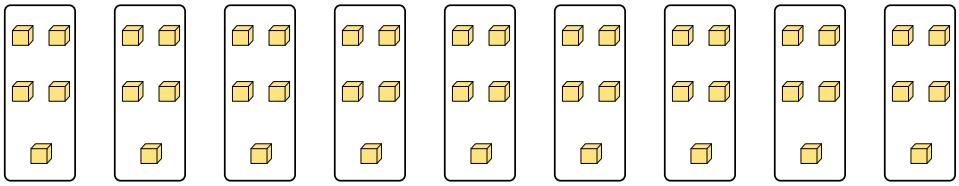

6) 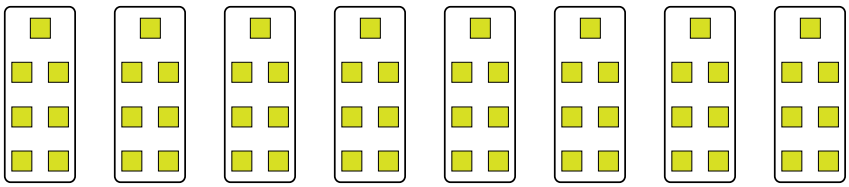

7) 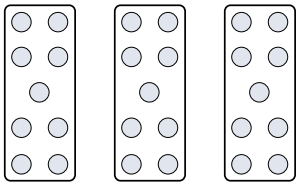

8) 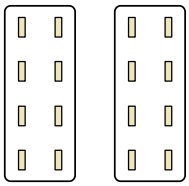

Respuestas

Ej. 3×7=21

1. _____
2. _____
3. _____
4. _____
5. _____
6. _____
7. _____
8. _____

1-8	88	75	63	50	38	25	13	0

Expresar cada grupo como un problema de multiplicación.

Ej)

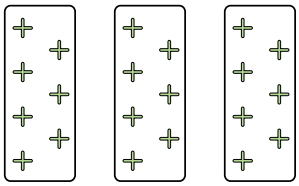

1)

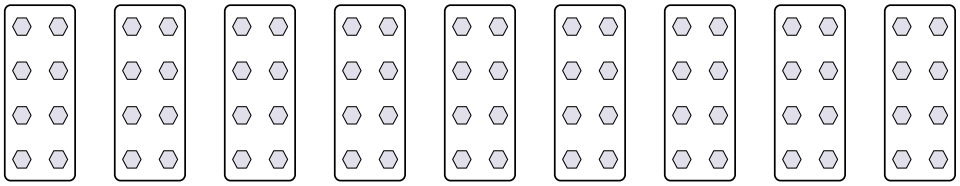

2)

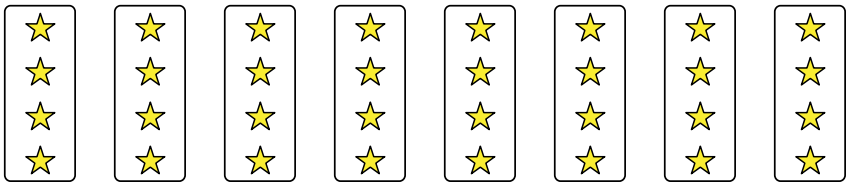

3)

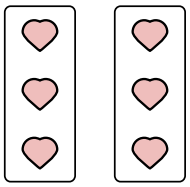

4)

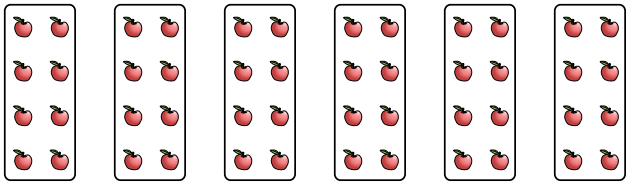

5)

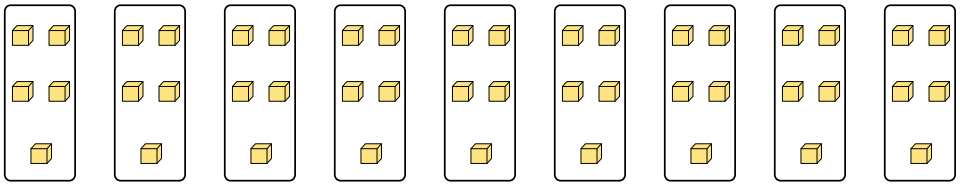

6)

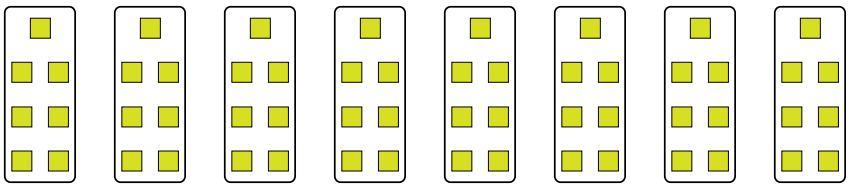

7)

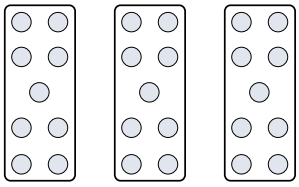

8)

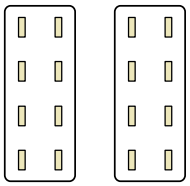

Respuestas

Ej.	3×7=21
1.	9×8=72
2.	8×4=32
3.	2×3=6
4.	6×8=48
5.	9×5=45
6.	8×7=56
7.	3×9=27
8.	2×8=16

1-8	88	75	63	50	38	25	13	0