Re-escribiendo Problemas de Multiplicación

Nombre:

Expresar cada grupo como un problema de multiplicación.

Ej)

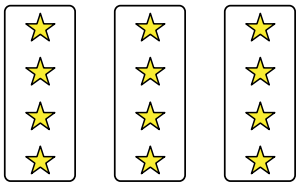

1)

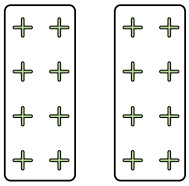

2)

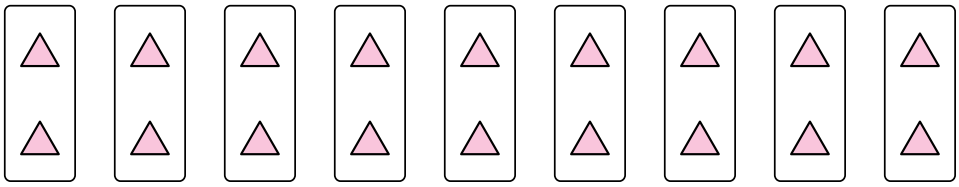

3)

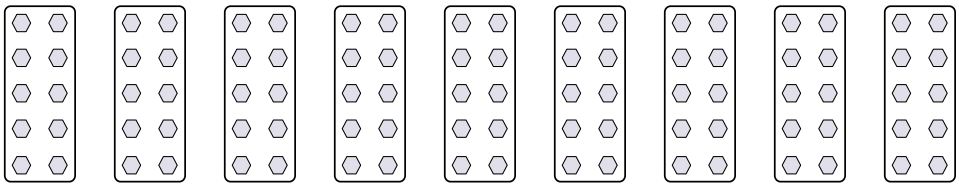

4)

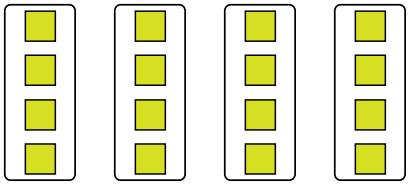

5)

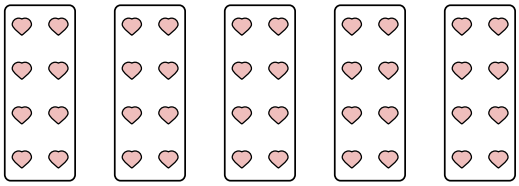

6)

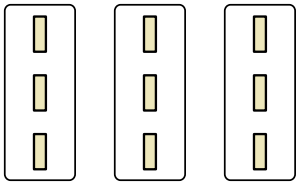

7)

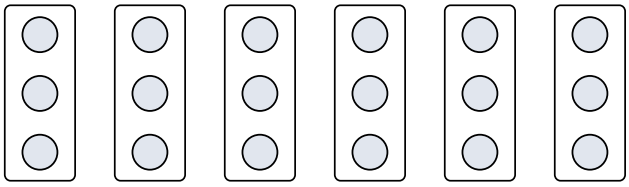

8)

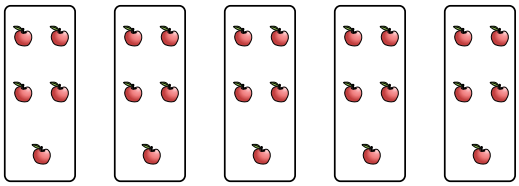

Respuestas

Ej. 3×4=12

1. _____

2. _____

3. _____

4. _____

5. _____

6. _____

7. _____

8. _____

Re-escribiendo Problemas de Multiplicación

Nombre: **Clave De Respuestas**

Expresar cada grupo como un problema de multiplicación.

Ej)

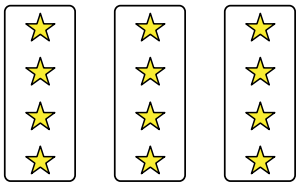

1)

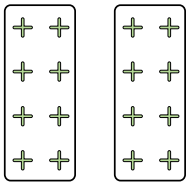

2)

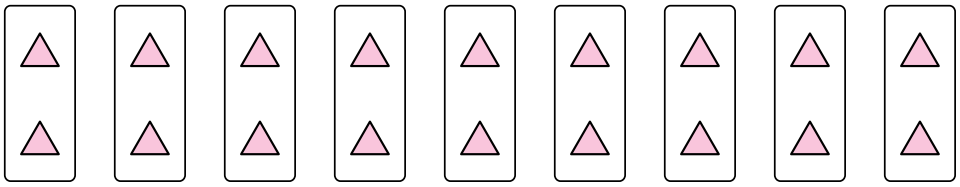

3)

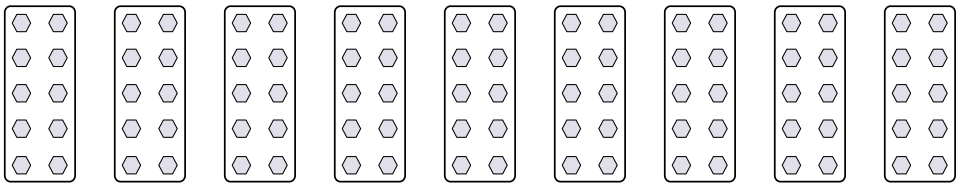

4)

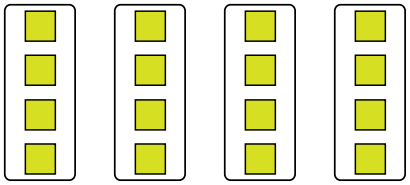

5)

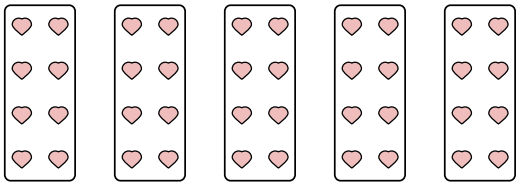

6)

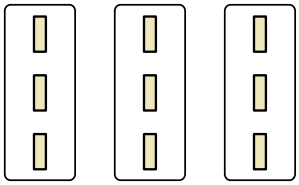

7)

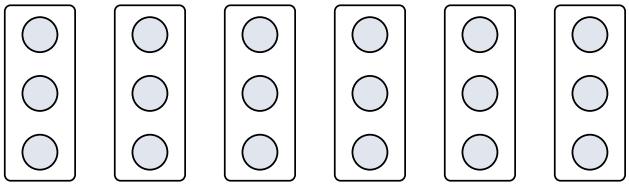

8)

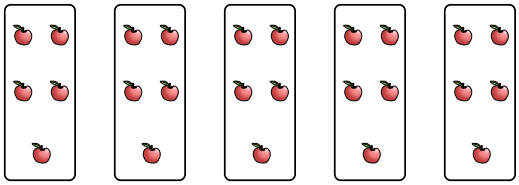

Respuestas

Ej. 3×4=12

1. 2×8=16

2. 9×2=18

3. 9×10=90

4. 4×4=16

5. 5×8=40

6. 3×3=9

7. 6×3=18

8. 5×5=25