Redondeando a Cientos (Con Rectas Numéricas)

Nombre:

Usar las rectas numéricas para redondear cada número al 100 más cercano.

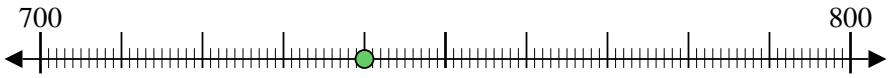

Ej) 740

1)

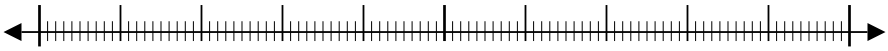

89,483

2)

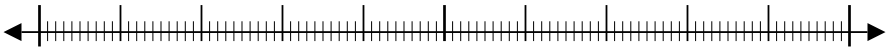

87,676

3)

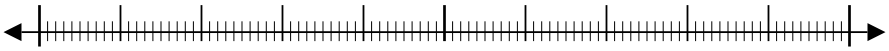

1,518

4) 311

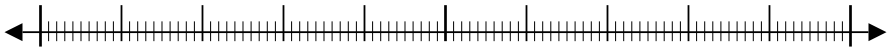

5)

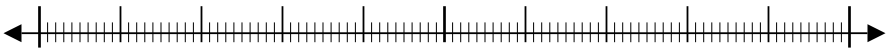

64,679

6)

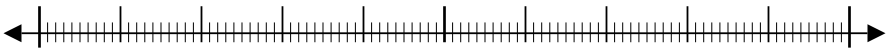

6,323

7)

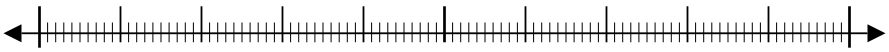

5,106

8)

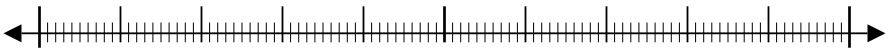

83,727

9) 260

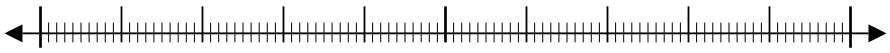

10)

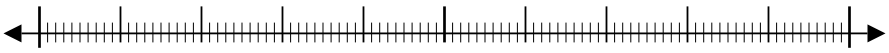

3,459

Respuestas

Ej. 700

1. _____
2. _____
3. _____
4. _____
5. _____
6. _____
7. _____
8. _____
9. _____
10. _____

Redondeando a Cientos (Con Rectas Numéricas) Nombre: **Clave De Respuestas**

Usar las rectas numéricas para redondear cada número al 100 más cercano.

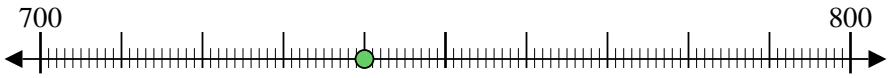

Ej) 740

1)

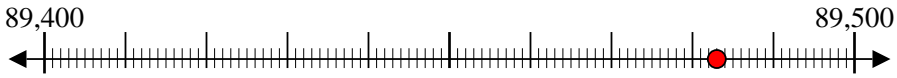

89,483

2)

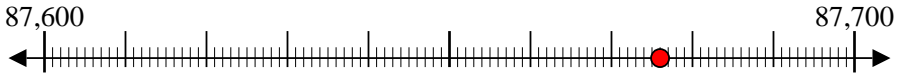

87,676

3)

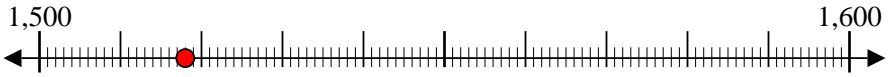

1,518

4) 311

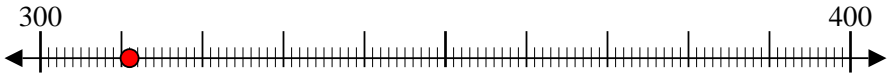

5)

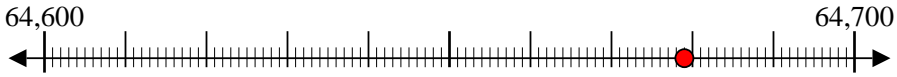

64,679

6)

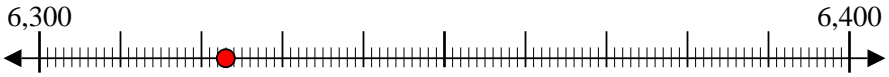

6,323

7)

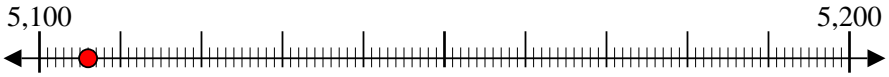

5,106

8)

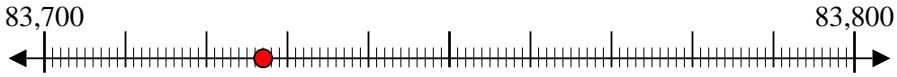

83,727

9) 260

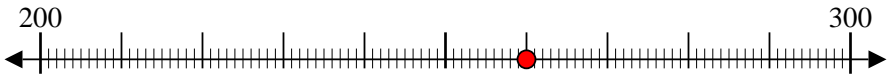

10)

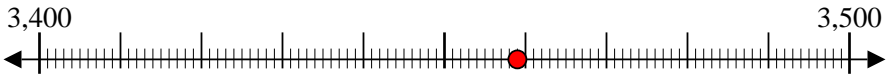

3,459

Respuestas

Ej.	700
1.	89,500
2.	87,700
3.	1,500
4.	300
5.	64,700
6.	6,300
7.	5,100
8.	83,700
9.	300
10.	3,500