Identificando formas irregulares

Nombre:

Identificar el tipo de forma mostrado.

1)

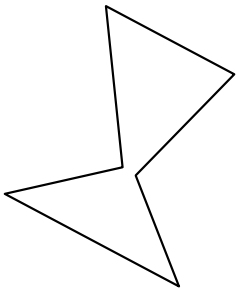

2)

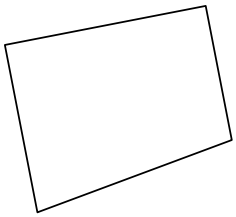

3)

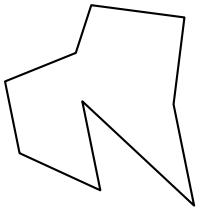

4)

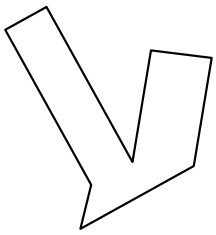

5)

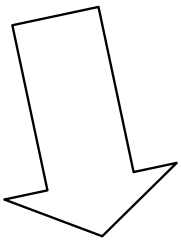

6)

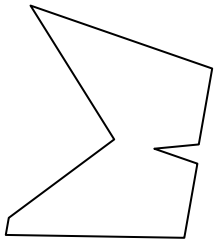

7)

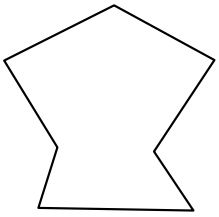

8)

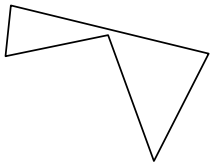

9)

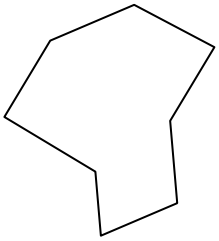

10)

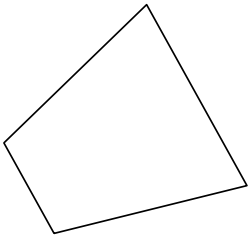

11)

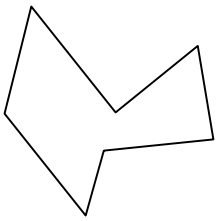

12)

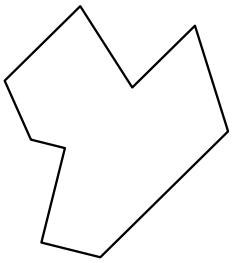

13)

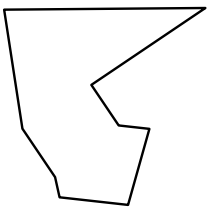

14)

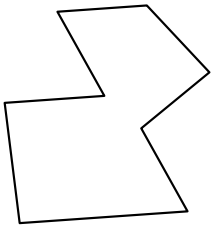

15)

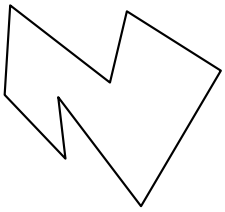

Respuestas

1. _____
2. _____
3. _____
4. _____
5. _____
6. _____
7. _____
8. _____
9. _____
10. _____
11. _____
12. _____
13. _____
14. _____
15. _____

1-10	93	87	80	73	67	60	53	47	40	33
11-15	27	20	13	7	0					

Nombre: **Clave De Respuestas**

Identificar el tipo de forma mostrado.

1)

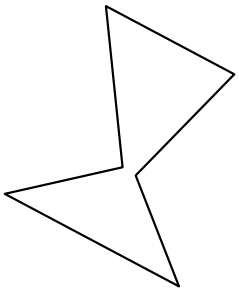

2)

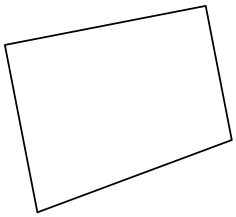

3)

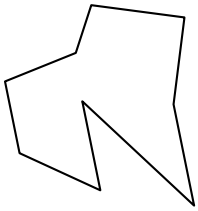

4)

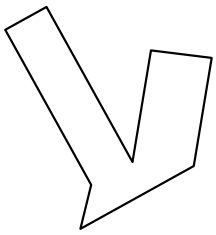

5)

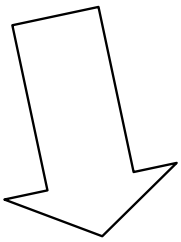

6)

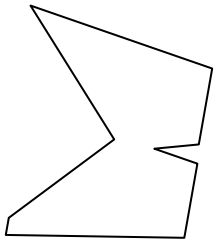

7)

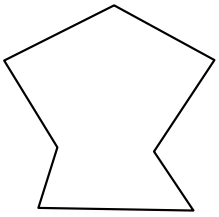

8)

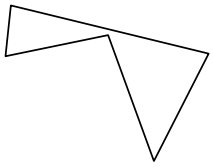

9)

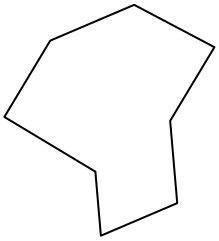

10)

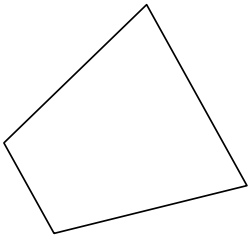

11)

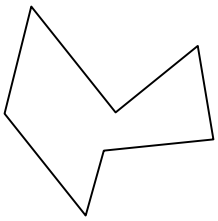

12)

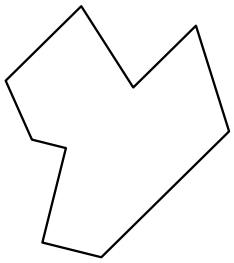

13)

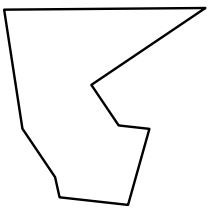

14)

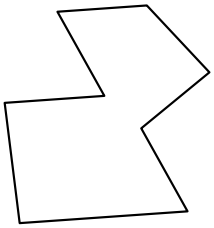

15)

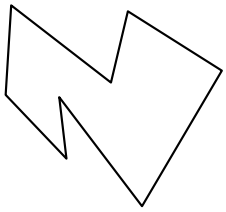

Respuestas

1. hexágono
2. cuadrilátero
3. nonagono
4. octágonos
5. heptágono
6. nonagono
7. heptágono
8. pentágono
9. octágonos
10. cuadrilátero
11. heptágono
12. nonagono
13. nonagono
14. octágonos
15. octágonos

1-10	93	87	80	73	67	60	53	47	40	33
11-15	27	20	13	7	0					