Identificando Formas Regulares e Irregulares

Nombre:

Determinar si la forma mostrada es una forma regular o irregular.

1)

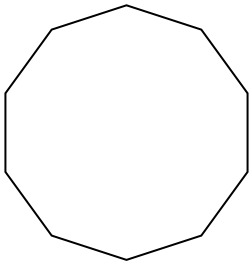

2)

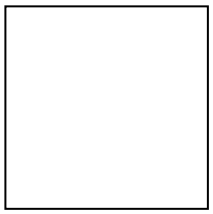

3)

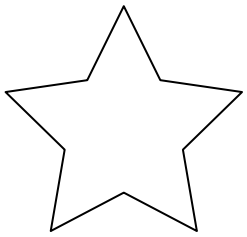

4)

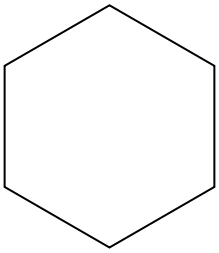

5)

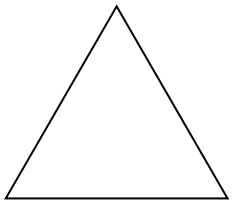

6)

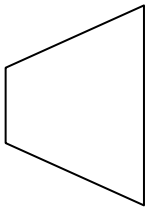

7)

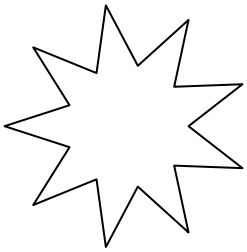

8)

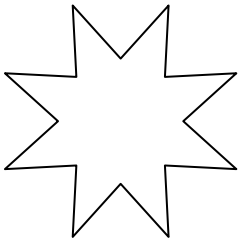

9)

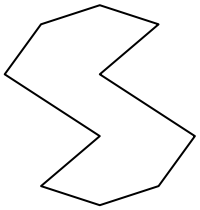

10)

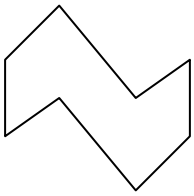

11)

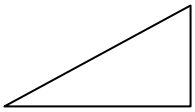

12)

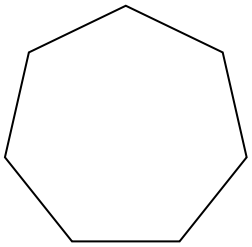

13)

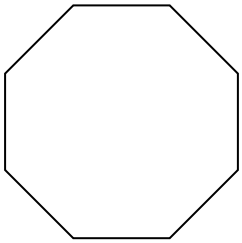

14)

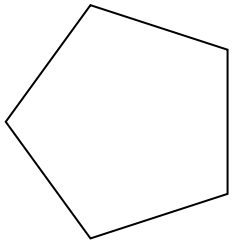

15)

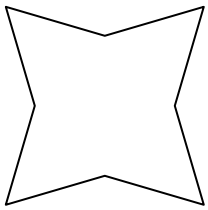

Respuestas

1. _____
2. _____
3. _____
4. _____
5. _____
6. _____
7. _____
8. _____
9. _____
10. _____
11. _____
12. _____
13. _____
14. _____
15. _____

1-10	93	87	80	73	67	60	53	47	40	33
11-15	27	20	13	7	0					

Nombre: **Clave De Respuestas**

Determinar si la forma mostrada es una forma regular o irregular.

1)

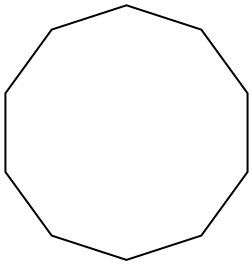

2)

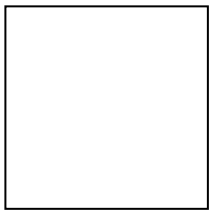

3)

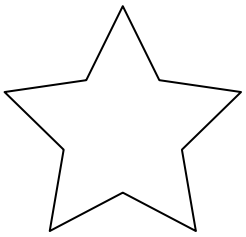

4)

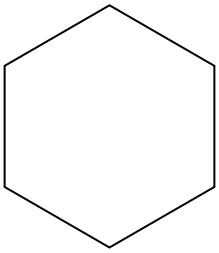

5)

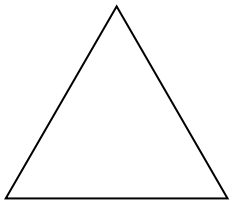

6)

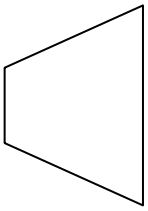

7)

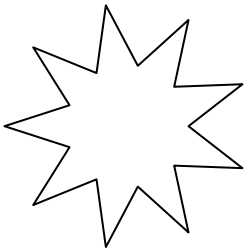

8)

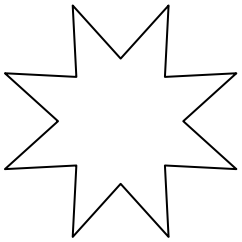

9)

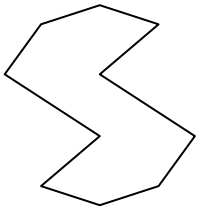

10)

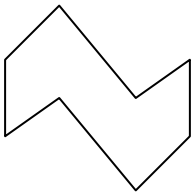

11)

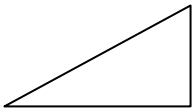

12)

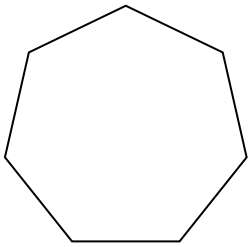

13)

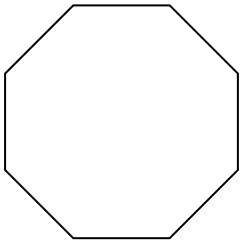

14)

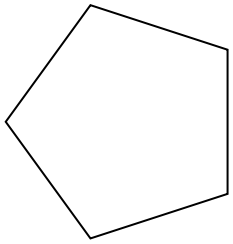

15)

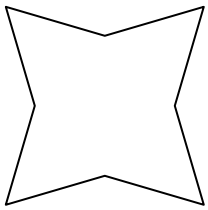

Respuestas

1. regular
2. regular
3. irregular
4. regular
5. regular
6. irregular
7. irregular
8. irregular
9. irregular
10. irregular
11. irregular
12. regular
13. regular
14. regular
15. irregular

1-10	93	87	80	73	67	60	53	47	40	33
11-15	27	20	13	7	0					