Llenando Rectas Numéricas

Nombre:

Llenar los espacios vaciós en la recta numérica. Cada recta numérica se incrementa de a 1.

1)

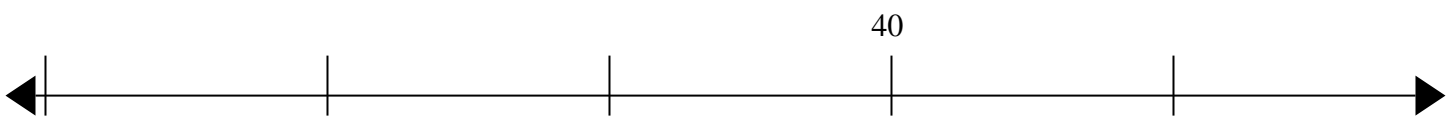

2)

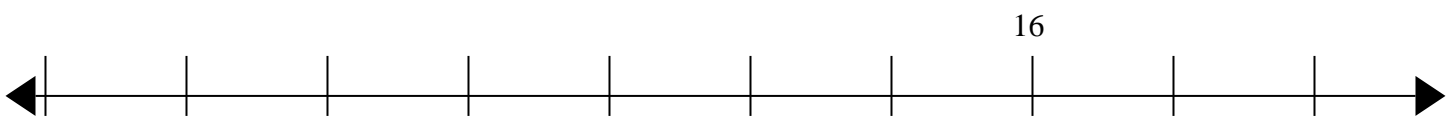

3)

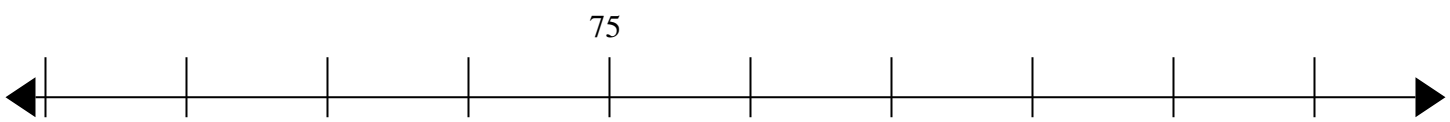

4)

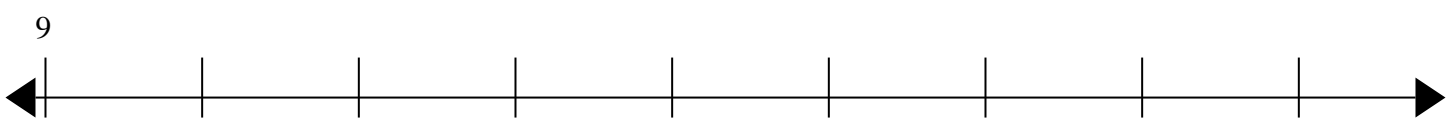

5)

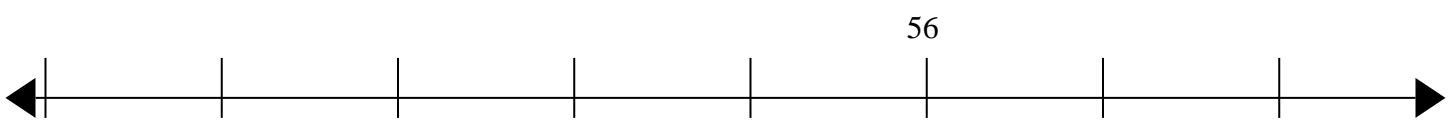

6)

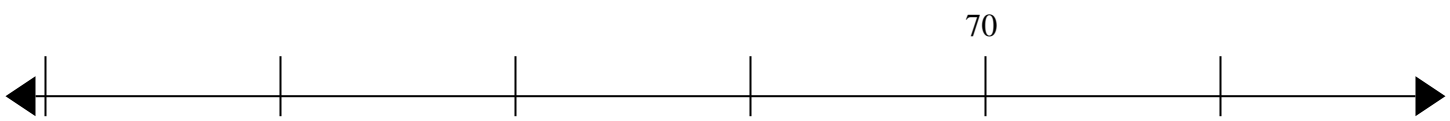

7)

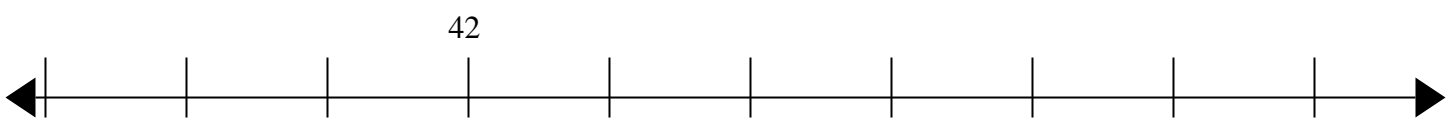

8)

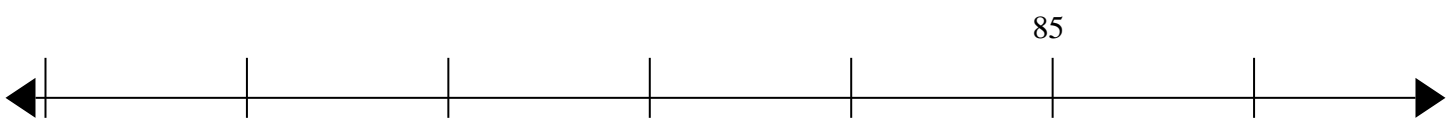

9)

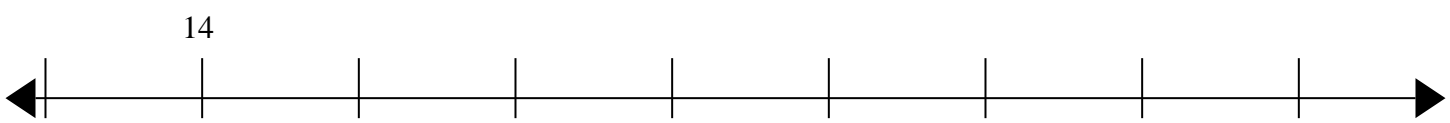

10)

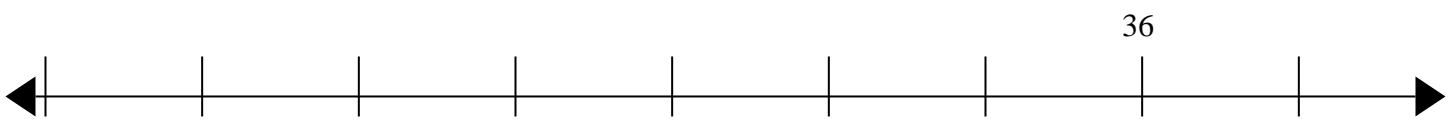

1-10	90	80	70	60	50	40	30	20	10	0

Llenando Rectas Numéricas

Nombre: **Clave De Respuestas**

Llenar los espacios vaciós en la recta numérica. Cada recta numérica se incrementa de a 1.

1) 37 38 39 40 41

2) 9 10 11 12 13 14 15 16 17 18

3) 71 72 73 74 75 76 77 78 79 80

4) 9 10 11 12 13 14 15 16 17

5) 51 52 53 54 55 56 57 58

6) 66 67 68 69 70 71

7) 39 40 41 42 43 44 45 46 47 48

8) 80 81 82 83 84 85 86

9) 13 14 15 16 17 18 19 20 21

10) 29 30 31 32 33 34 35 36 37

1-10	90	80	70	60	50	40	30	20	10	0