Llenando Rectas Numéricas Nombre:

Llenar los espacios vaciós en la recta numérica. Cada recta numérica se incrementa de a 1.

1)

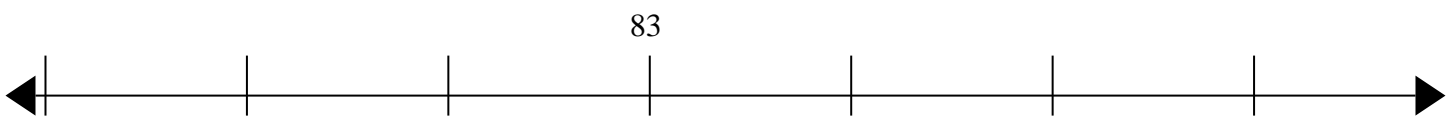

2)

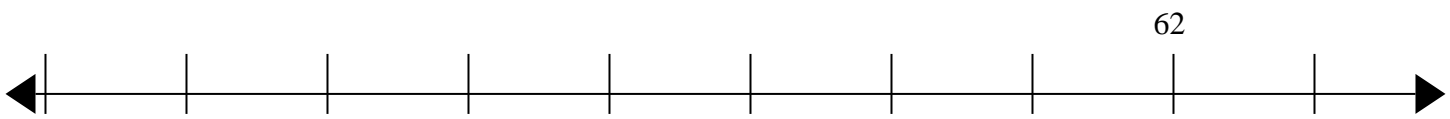

3)

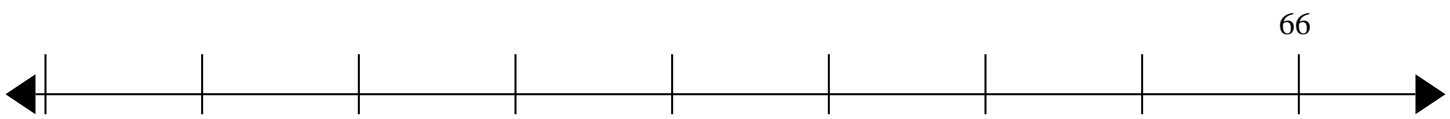

4)

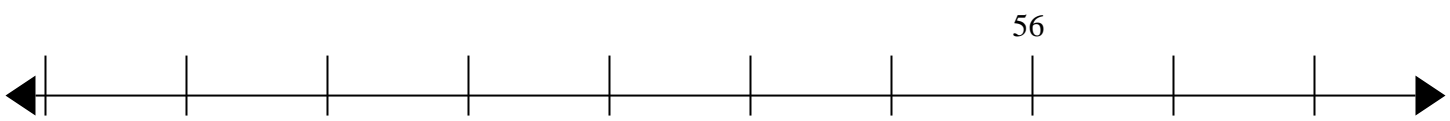

5)

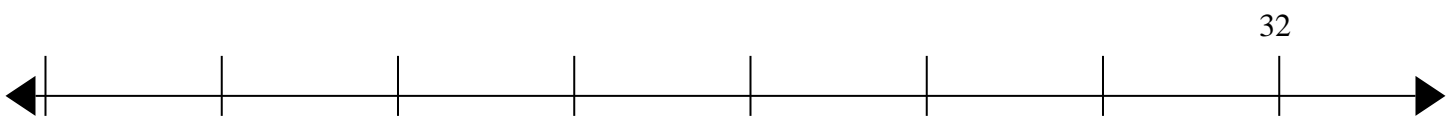

6)

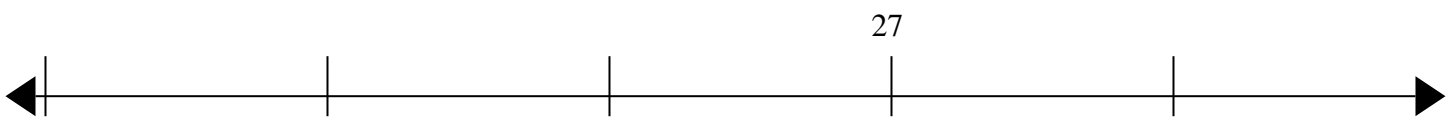

7)

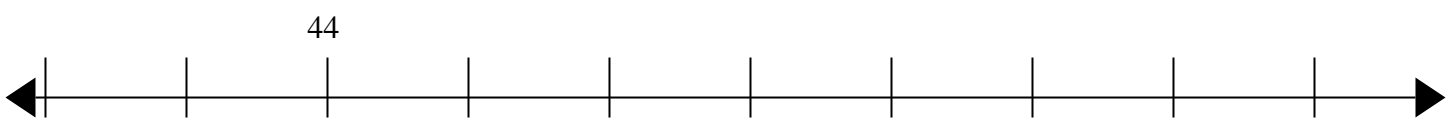

8)

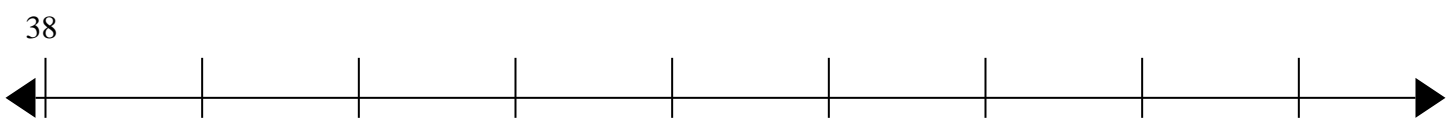

9)

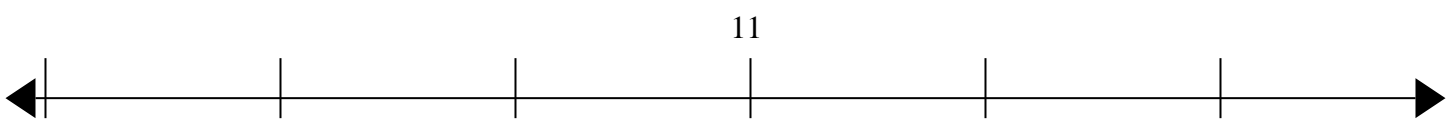

10)

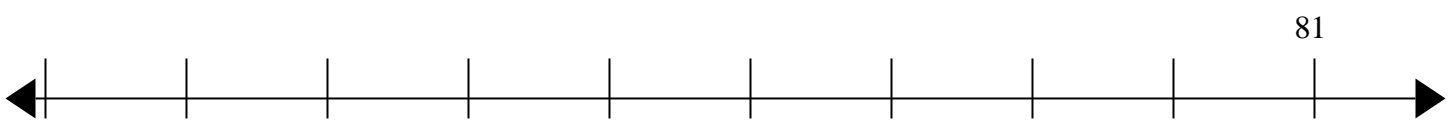

1-10	90	80	70	60	50	40	30	20	10	0

Llenar los espacios vaciós en la recta numérica. Cada recta numérica se incrementa de a 1.

1) 80 81 82 83 84 85 86

2) 54 55 56 57 58 59 60 61 62 63

3) 58 59 60 61 62 63 64 65 66

4) 49 50 51 52 53 54 55 56 57 58

5) 25 26 27 28 29 30 31 32

6) 24 25 26 27 28

7) 42 43 44 45 46 47 48 49 50 51

8) 38 39 40 41 42 43 44 45 46

9) 8 9 10 11 12 13

10) 72 73 74 75 76 77 78 79 80 81

1-10	90	80	70	60	50	40	30	20	10	0