Llenar los espacios vaciós en la recta numérica. Cada recta numérica se incrementa de a 1.

1)

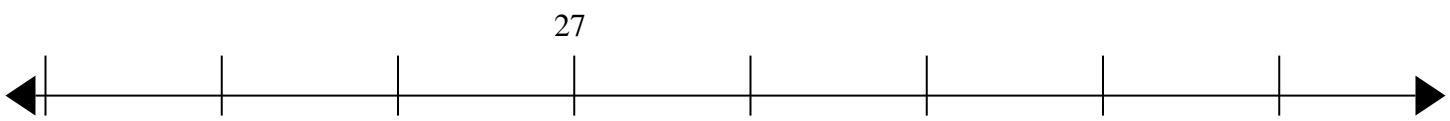

2)

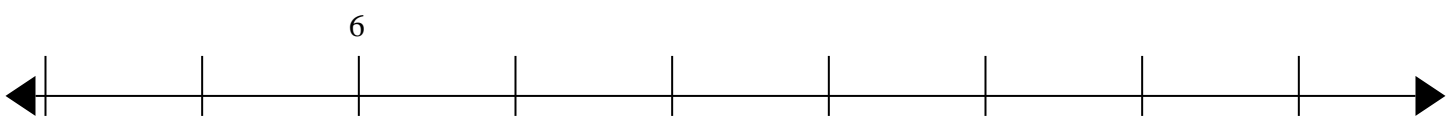

3)

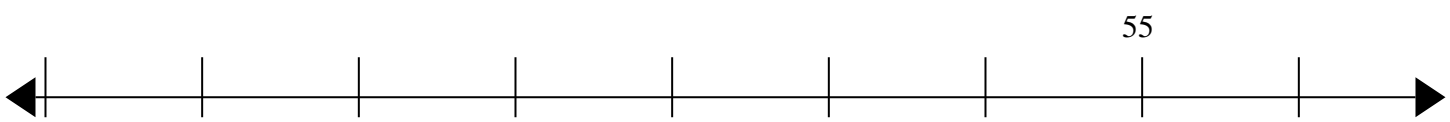

4)

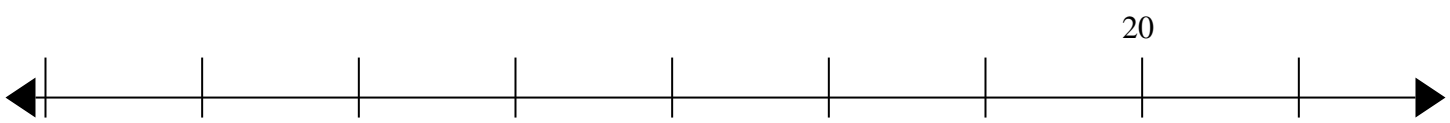

5)

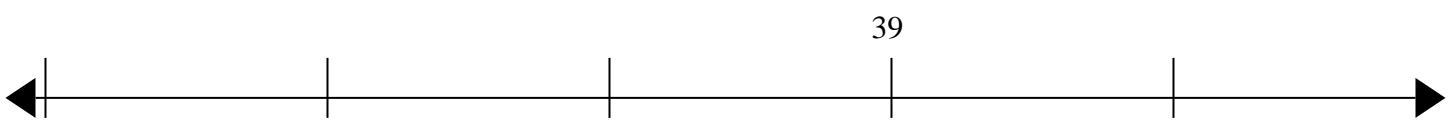

6)

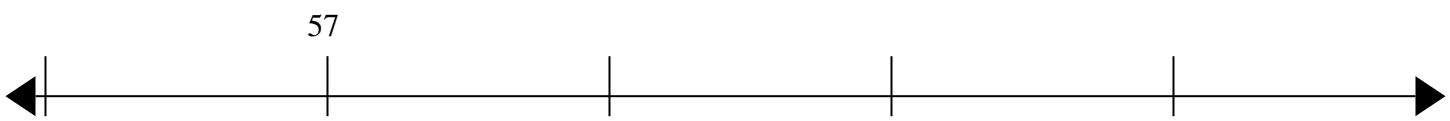

7)

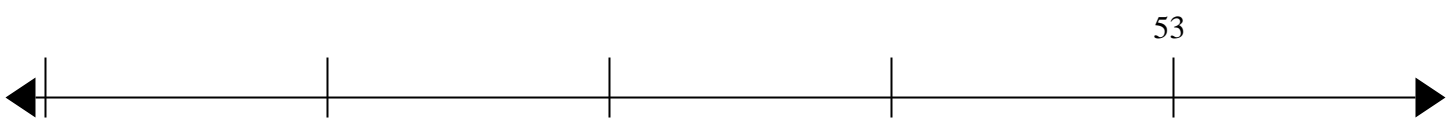

8)

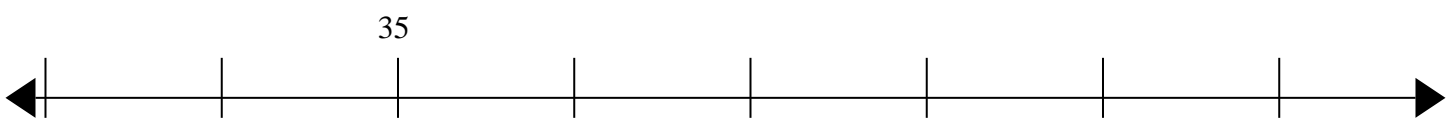

9)

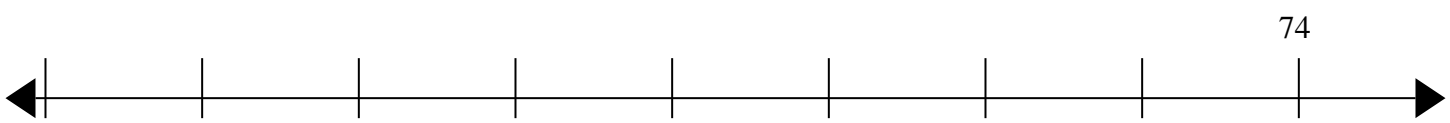

10)

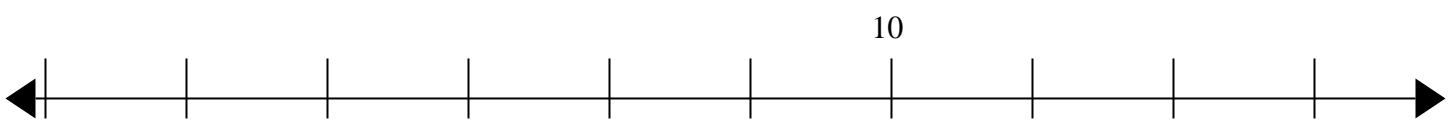

1-10	90	80	70	60	50	40	30	20	10	0

Nombre: **Clave De Respuestas**

Llenar los espacios vaciós en la recta numérica. Cada recta numérica se incrementa de a 1.

1) 24 25 26 27 28 29 30 31

2) 4 5 6 7 8 9 10 11 12

3) 48 49 50 51 52 53 54 55 56

4) 13 14 15 16 17 18 19 20 21

5) 36 37 38 39 40

6) 56 57 58 59 60

7) 49 50 51 52 53

8) 33 34 35 36 37 38 39 40

9) 66 67 68 69 70 71 72 73 74

10) 4 5 6 7 8 9 10 11 12 13

1-10	90	80	70	60	50	40	30	20	10	0