Llenando Rectas Numéricas Nombre:

Llenar los espacios vaciós en la recta numérica. Cada recta numérica se incrementa de a 1.

1)

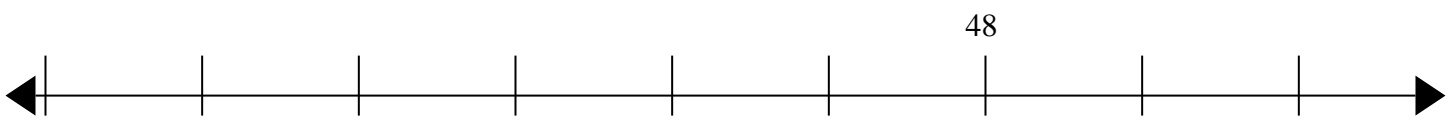

2)

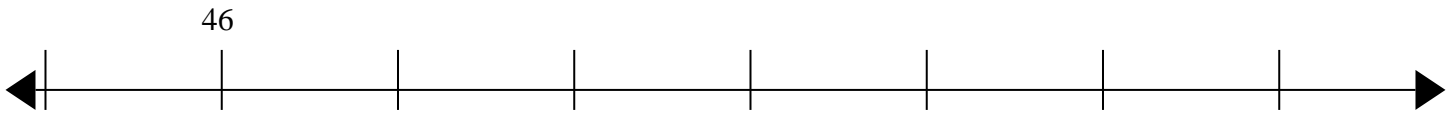

3)

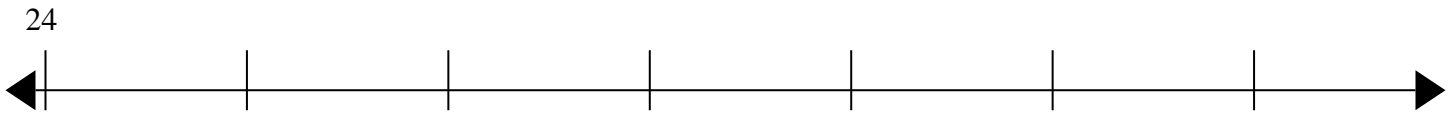

4)

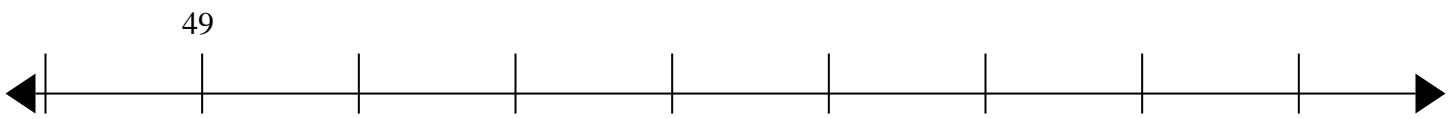

5)

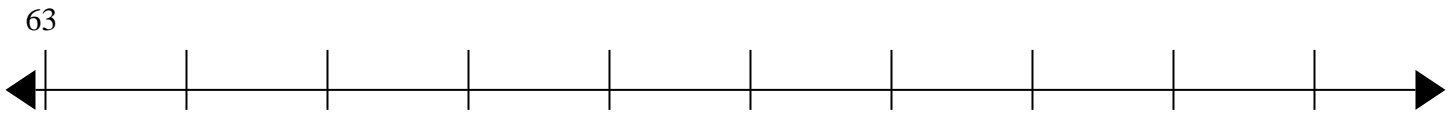

6)

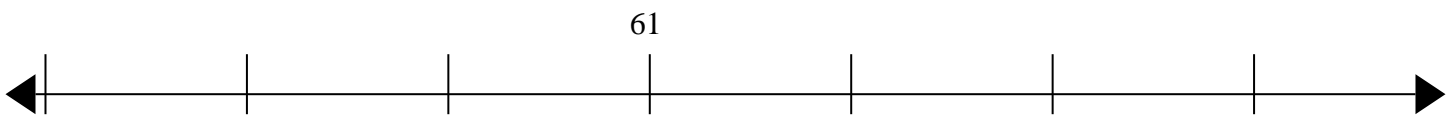

7)

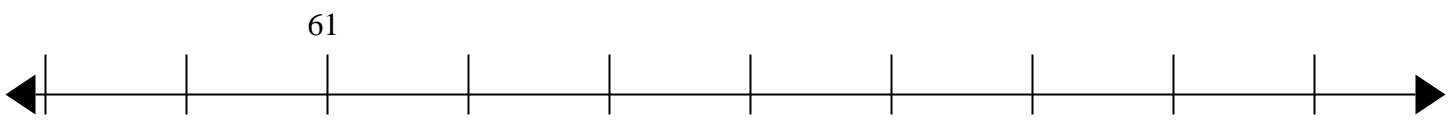

8)

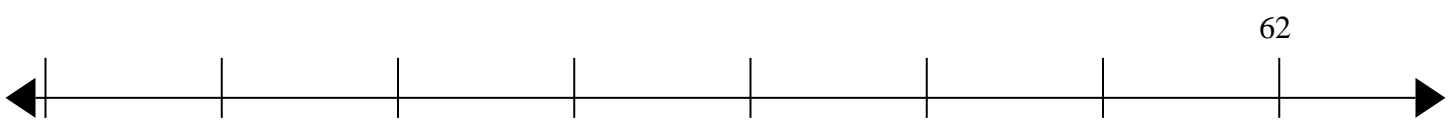

9)

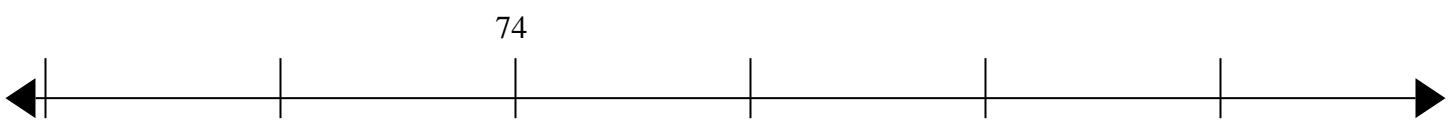

10)

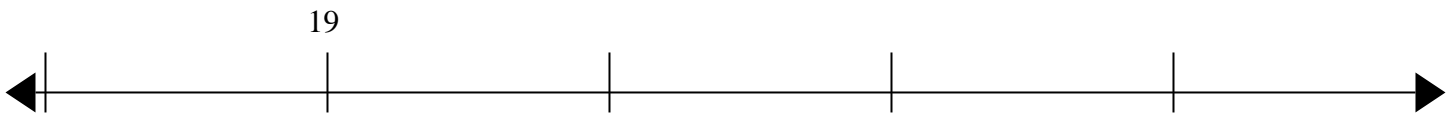

1-10	90	80	70	60	50	40	30	20	10	0

Llenando Rectas Numéricas

Nombre: **Clave De Respuestas**

Llenar los espacios vaciós en la recta numérica. Cada recta numérica se incrementa de a 1.

1) 42 43 44 45 46 47 48 49 50

2) 45 46 47 48 49 50 51 52

3) 24 25 26 27 28 29 30

4) 48 49 50 51 52 53 54 55 56

5) 63 64 65 66 67 68 69 70 71 72

6) 58 59 60 61 62 63 64

7) 59 60 61 62 63 64 65 66 67 68

8) 55 56 57 58 59 60 61 62

9) 72 73 74 75 76 77

10) 18 19 20 21 22

1-10	90	80	70	60	50	40	30	20	10	0