Llenando Rectas Numéricas

Nombre:

Llenar los espacios vaciós en la recta numérica. Cada recta numérica se incrementa de a 1.

1)

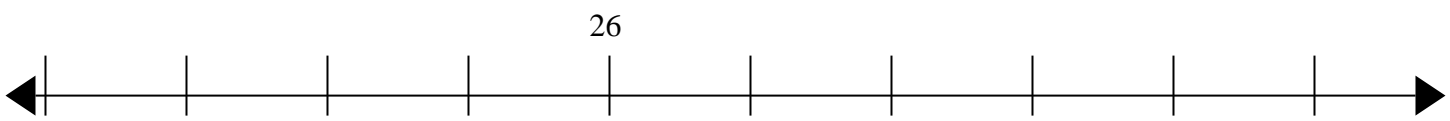

2)

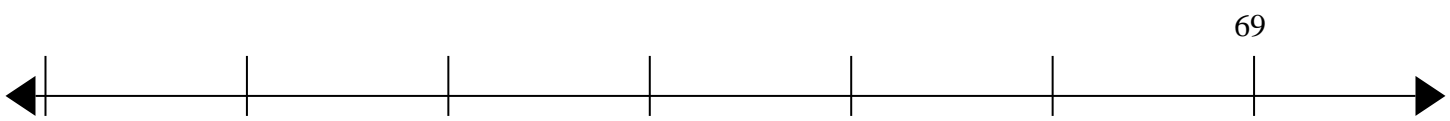

3)

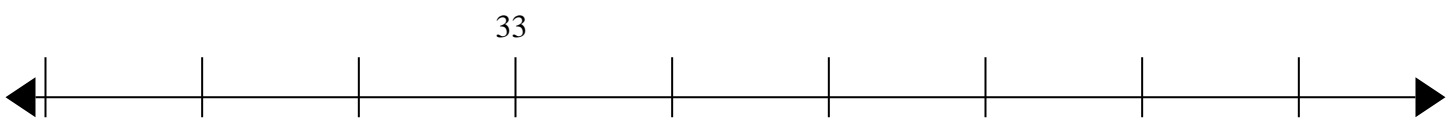

4)

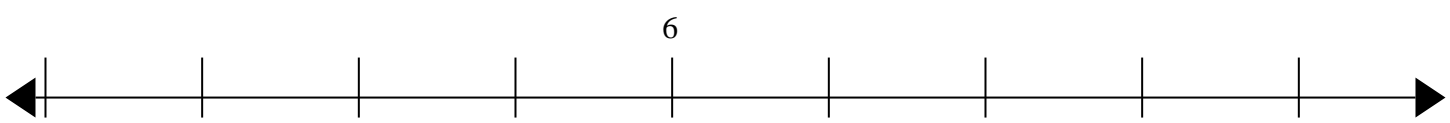

5)

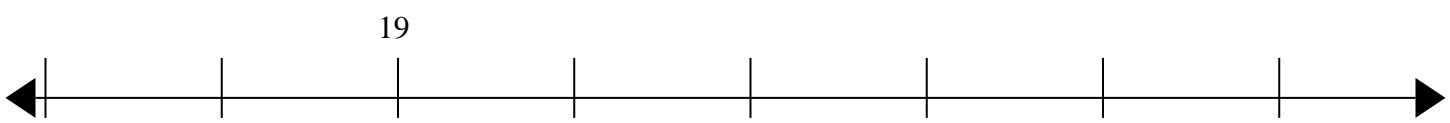

6)

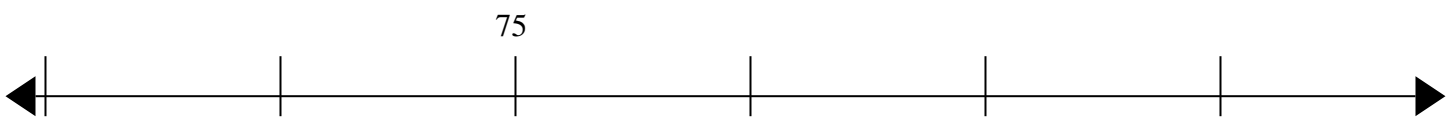

7)

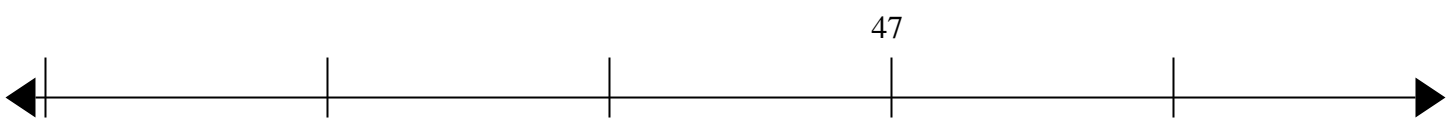

8)

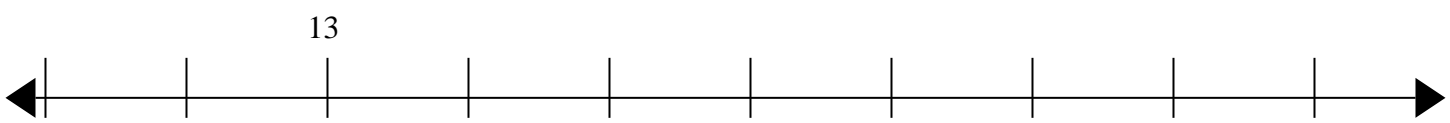

9)

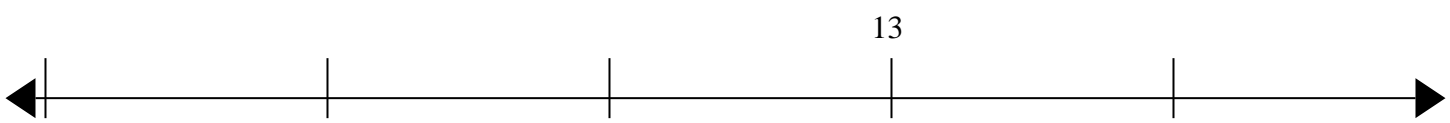

10)

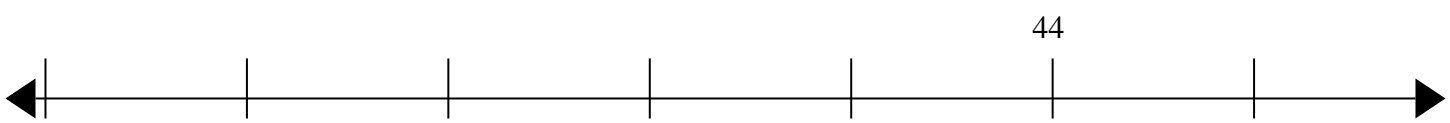

1-10	90	80	70	60	50	40	30	20	10	0

Nombre: **Clave De Respuestas**

Llenar los espacios vaciós en la recta numérica. Cada recta numérica se incrementa de a 1.

1) 22 23 24 25 26 27 28 29 30 31

2) 63 64 65 66 67 68 69

3) 30 31 32 33 34 35 36 37 38

4) 2 3 4 5 6 7 8 9 10

5) 17 18 19 20 21 22 23 24

6) 73 74 75 76 77 78

7) 44 45 46 47 48

8) 11 12 13 14 15 16 17 18 19 20

9) 10 11 12 13 14

10) 39 40 41 42 43 44 45

1-10	90	80	70	60	50	40	30	20	10	0