Llenar los espacios vaciós en la recta numérica. Cada recta numérica se incrementa de a 1.

1)

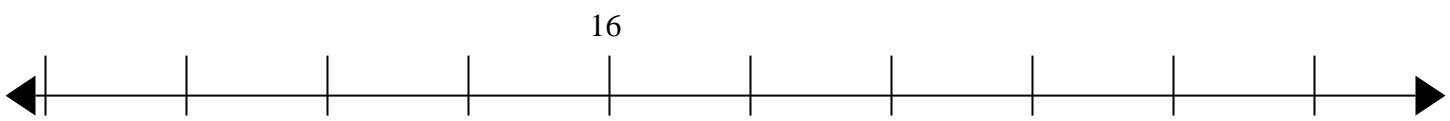

2)

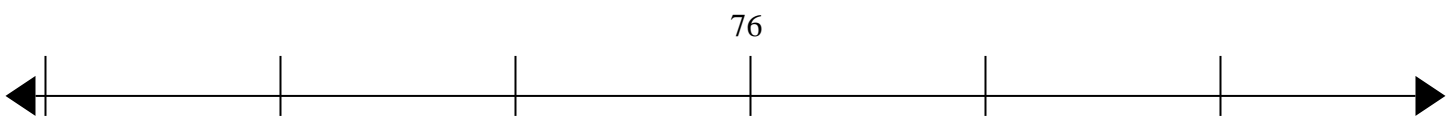

3)

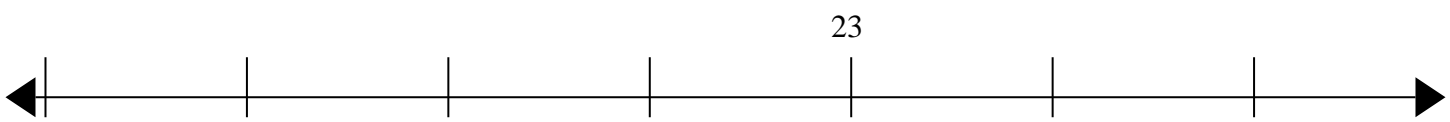

4)

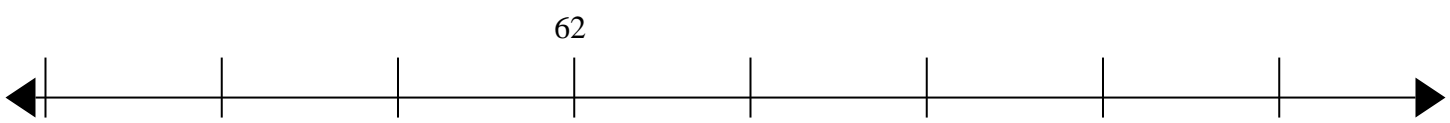

5)

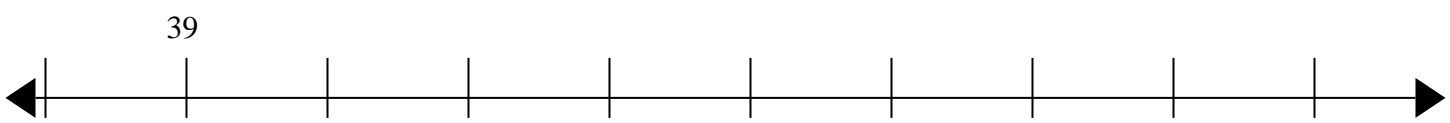

6)

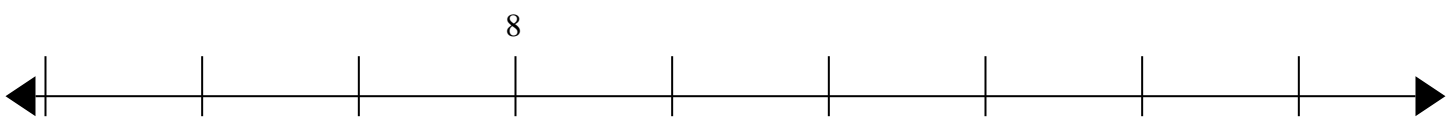

7)

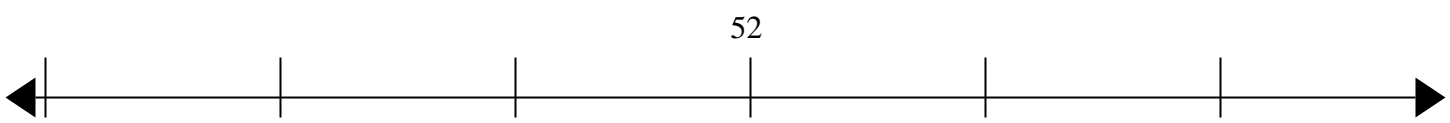

8)

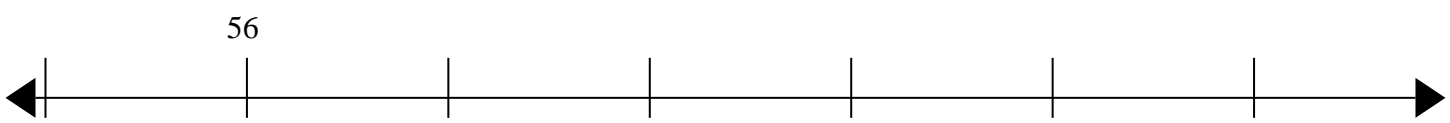

9)

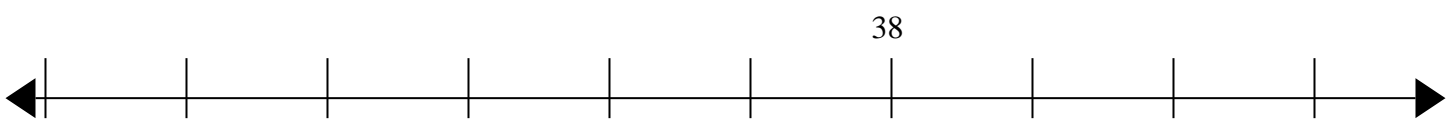

10)

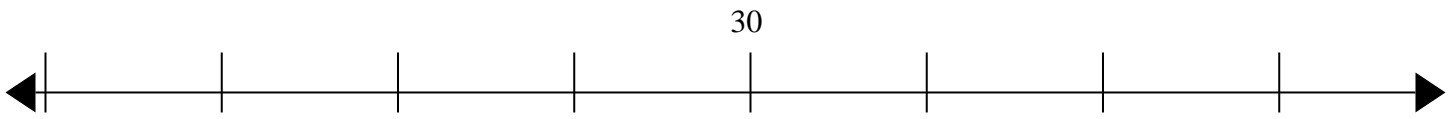

1-10	90	80	70	60	50	40	30	20	10	0

Llenar los espacios vaciós en la recta numérica. Cada recta numérica se incrementa de a 1.

1) 12 13 14 15 16 17 18 19 20 21

2) 73 74 75 76 77 78

3) 19 20 21 22 23 24 25

4) 59 60 61 62 63 64 65 66

5) 38 39 40 41 42 43 44 45 46 47

6) 5 6 7 8 9 10 11 12 13

7) 49 50 51 52 53 54

8) 55 56 57 58 59 60 61

9) 32 33 34 35 36 37 38 39 40 41

10) 26 27 28 29 30 31 32 33

1-10	90	80	70	60	50	40	30	20	10	0