Llenando Rectas Numéricas

Nombre:

Llenar los espacios vaciós en la recta numérica. Cada recta numérica se incrementa de a 1.

1)

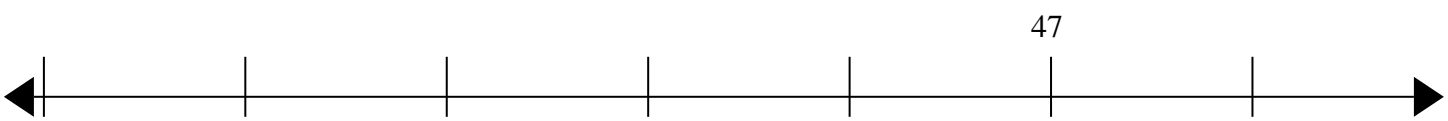

2)

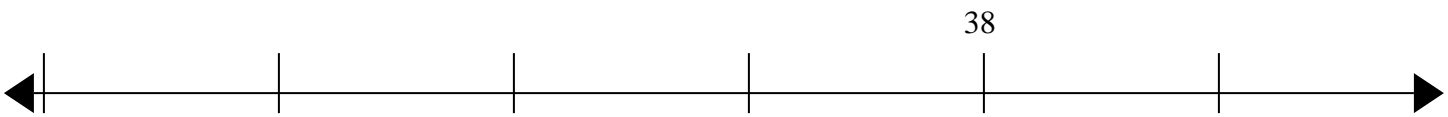

3)

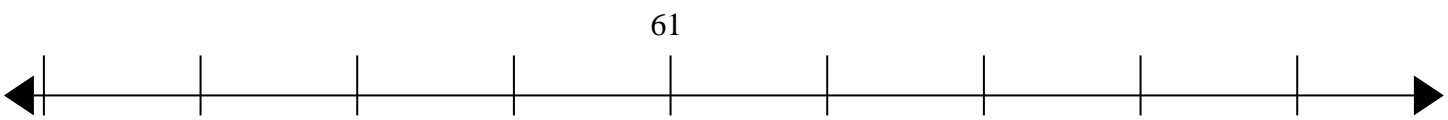

4)

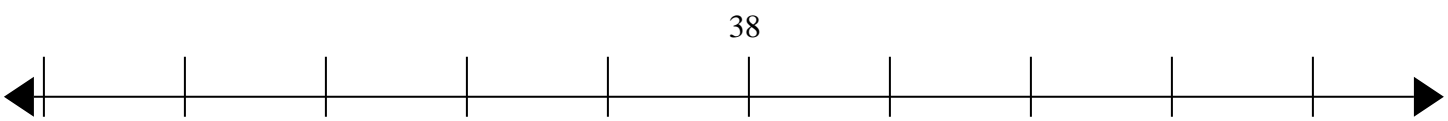

5)

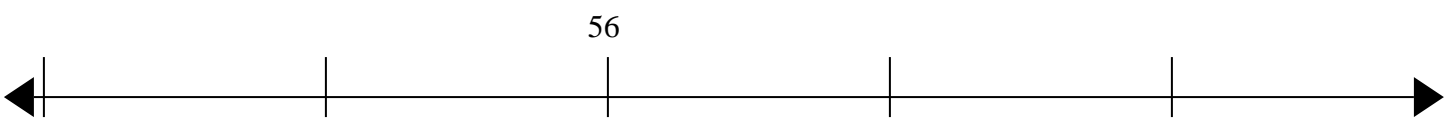

6)

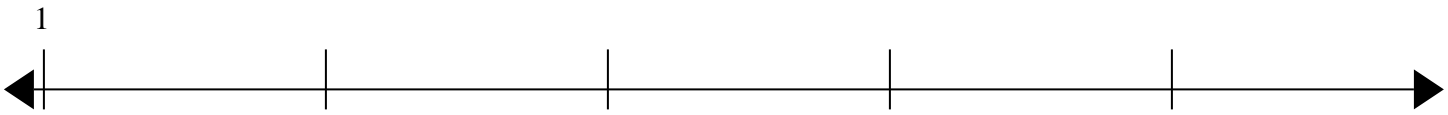

7)

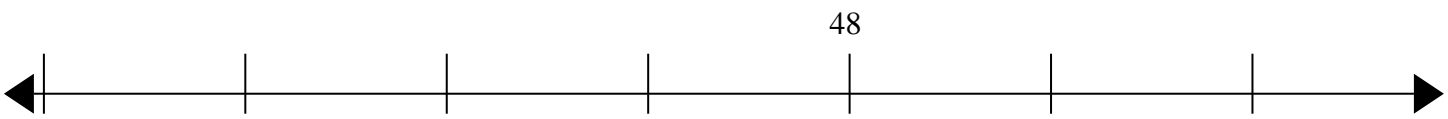

8)

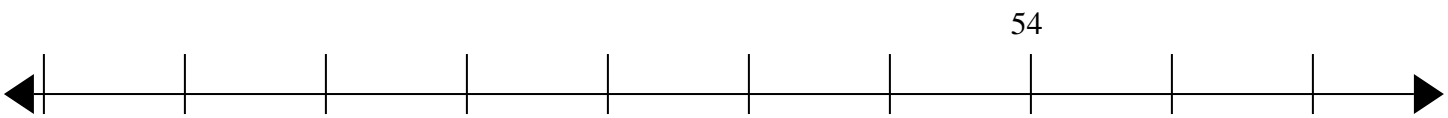

9)

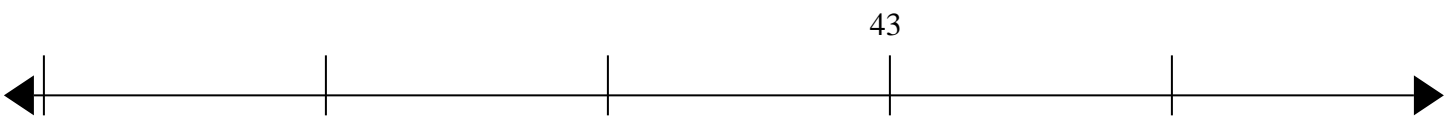

10)

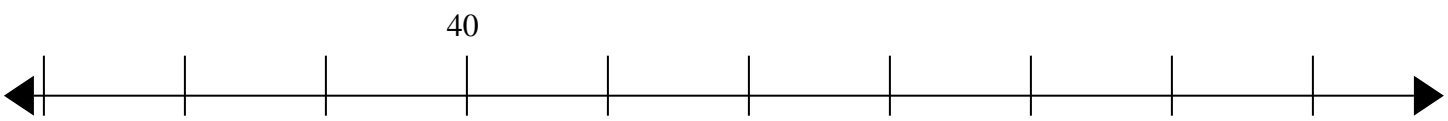

Llenando Rectas Numéricas

Nombre: **Clave De Respuestas**

Llenar los espacios vaciós en la recta numérica. Cada recta numérica se incrementa de a 1.

1) 42 43 44 45 46 47 48

2) 34 35 36 37 38 39

3) 57 58 59 60 61 62 63 64 65

4) 33 34 35 36 37 38 39 40 41 42

5) 54 55 56 57 58

6) 1 2 3 4 5

7) 44 45 46 47 48 49 50

8) 47 48 49 50 51 52 53 54 55 56

9) 40 41 42 43 44

10) 37 38 39 40 41 42 43 44 45 46

1-10	90	80	70	60	50	40	30	20	10	0