Contando Objetos

Nombre:

Cuenta la cantidad de cada de los diferentes objetos.

1) 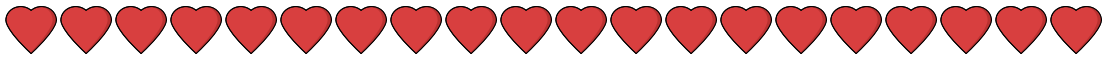

2) 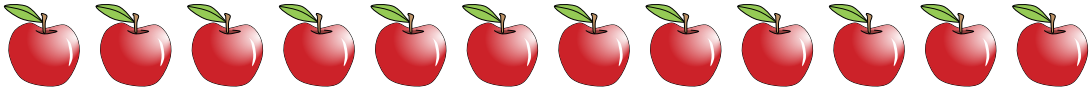

3) 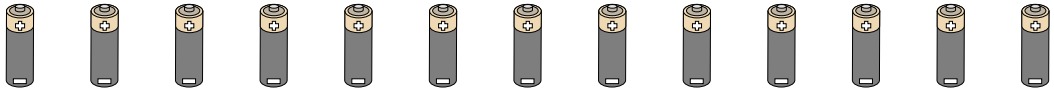

4) 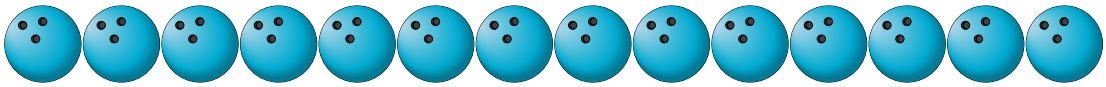

5) 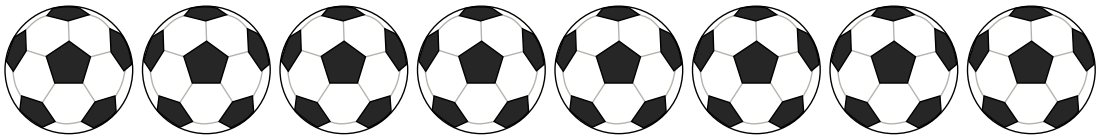

6) 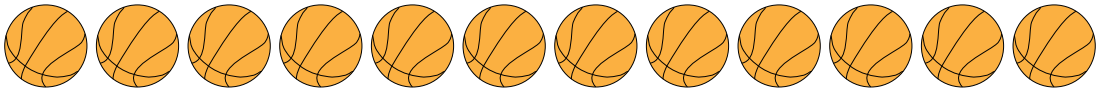

7) 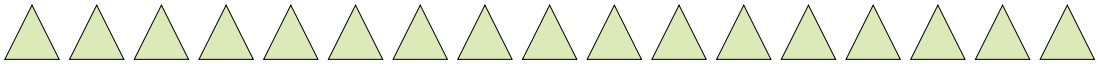

8) 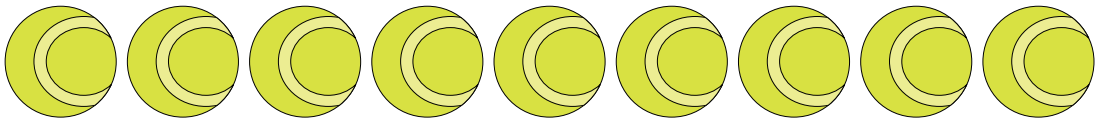

9) 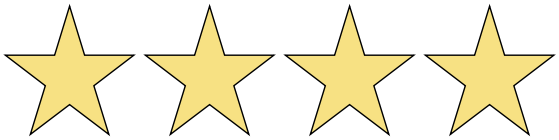

Respuestas

1. _____
2. _____
3. _____
4. _____
5. _____
6. _____
7. _____
8. _____
9. _____

1-9	89	78	67	56	44	33	22	11	0

Contando Objetos

Nombre: **Clave De Respuestas**

Cuenta la cantidad de cada de los diferentes objetos.

1) 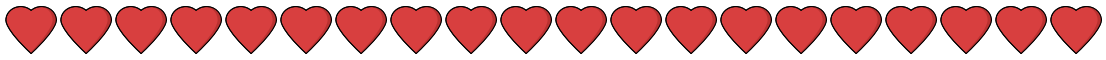

2) 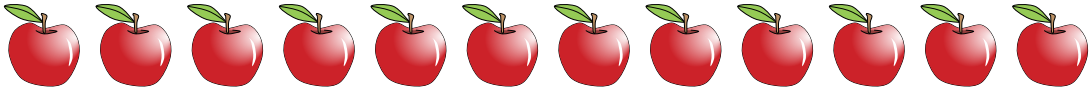

3) 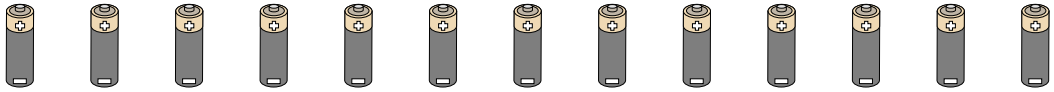

4) 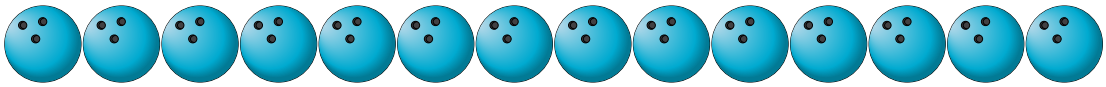

5) 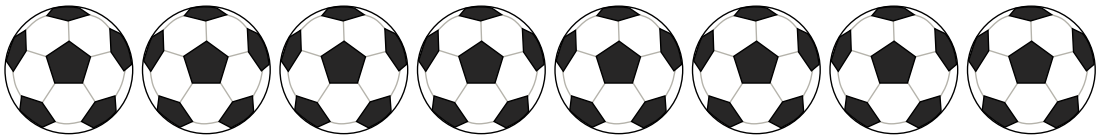

6) 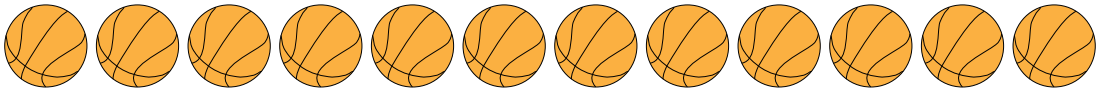

7) 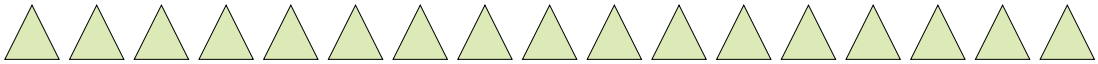

8) 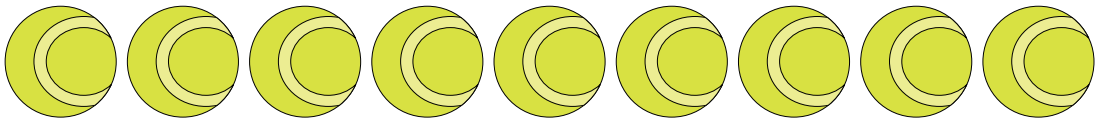

9) 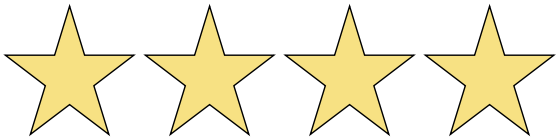

Respuestas

1. 20
2. 12
3. 13
4. 14
5. 8
6. 12
7. 17
8. 9
9. 4