Contar formas

Nombre:

Cuente el número de formas que se muestran.

1) 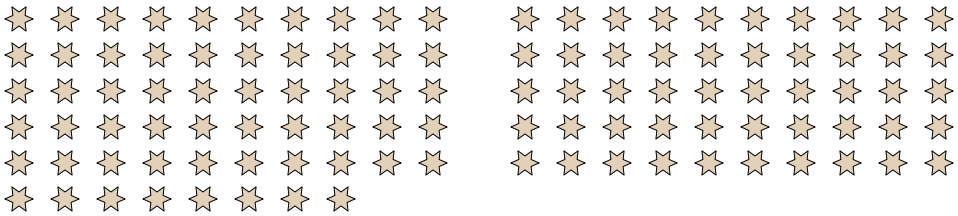

2) 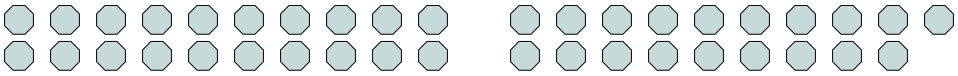

3) 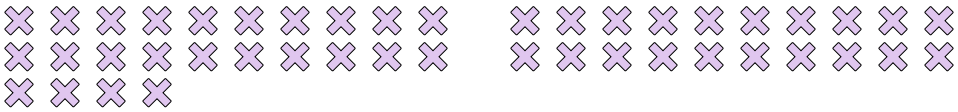

4) 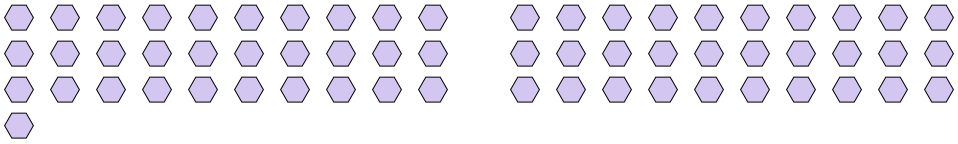

5) 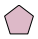

Respuestas

1. _____
2. _____
3. _____
4. _____
5. _____

1-5	80	60	40	20	0

Contar formas

Nombre: **Clave De Respuestas**

Cuente el número de formas que se muestran.

1) 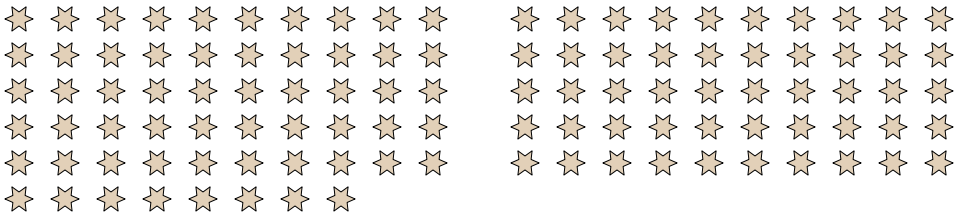

2) 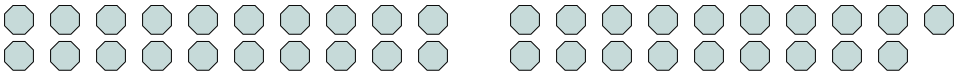

3) 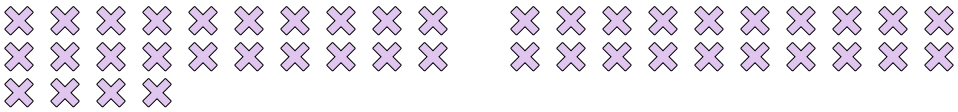

4) 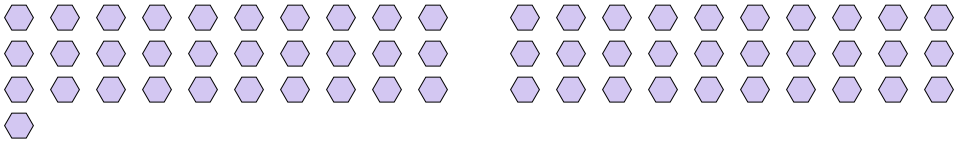

5) 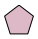

Respuestas

1. 108
2. 39
3. 44
4. 61
5. 1

1-5	80	60	40	20	0