Contar formas

Nombre:

Cuente el número de formas que se muestran.

1)

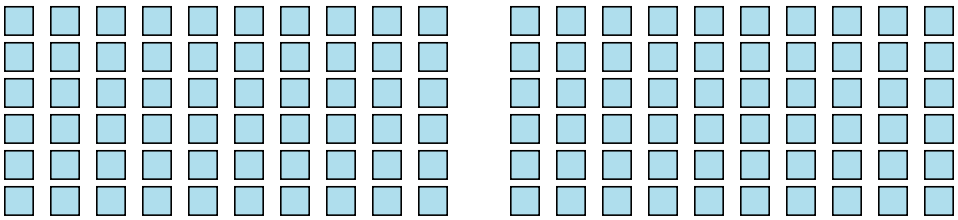

2)

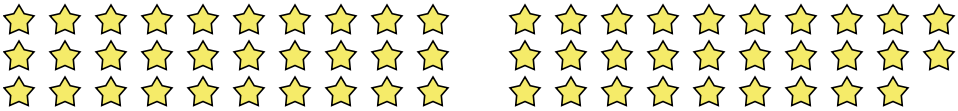

3)

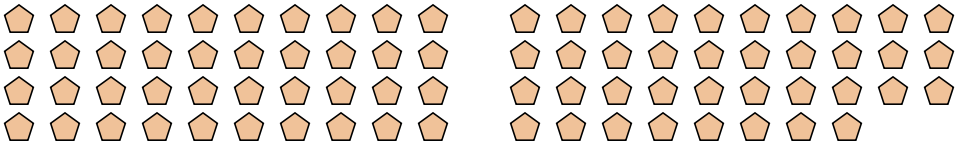

4)

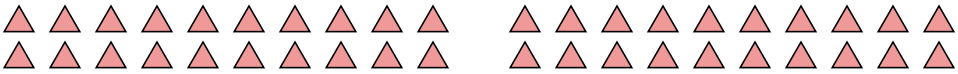

5)

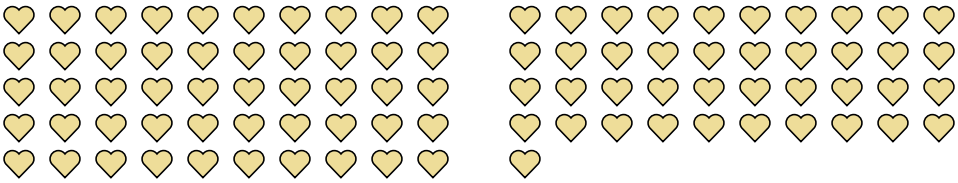

Respuestas

1. _____
2. _____
3. _____
4. _____
5. _____

1-5	80	60	40	20	0

Contar formas

Nombre: **Clave De Respuestas**

Cuente el número de formas que se muestran.

1)

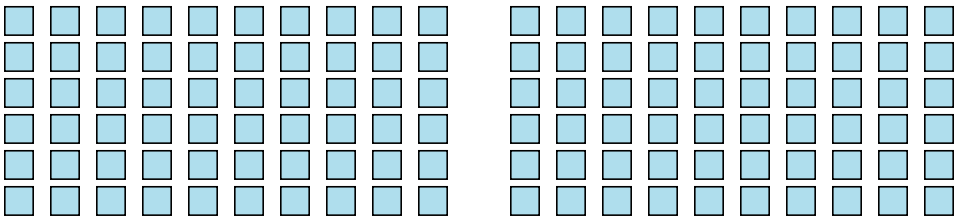

2)

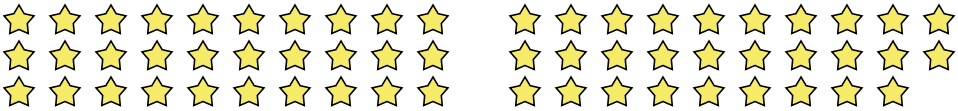

3)

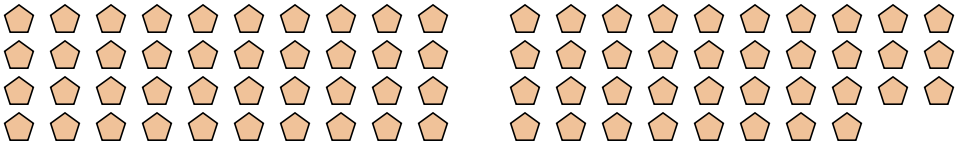

4)

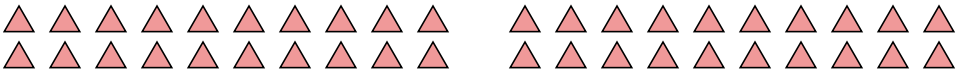

5)

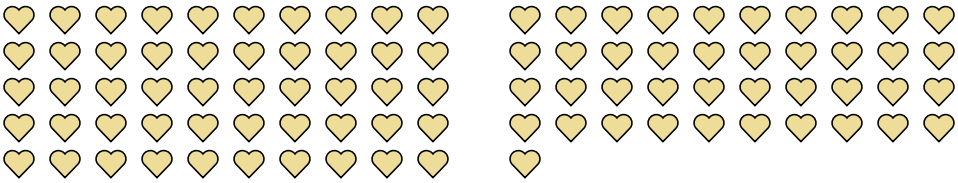

Respuestas

1. **120**
2. **59**
3. **78**
4. **40**
5. **91**

1-5	80	60	40	20	0