Creación de relojes Nombre:

Dibuje la manecilla de las horas y los minutos en el reloj para que represente la hora mostrada.

1) 2:15

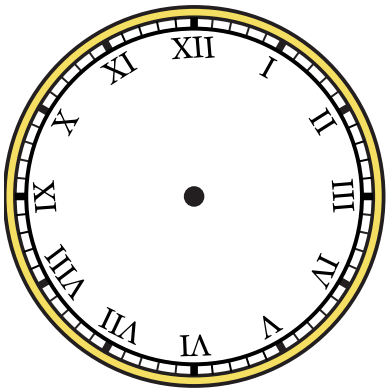

2) 5:45

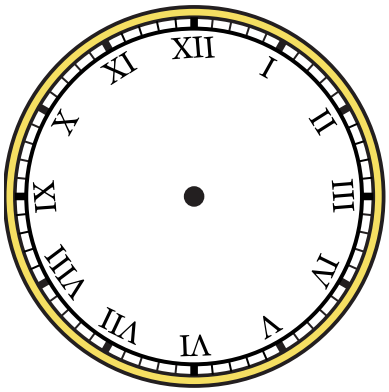

3) 5:00

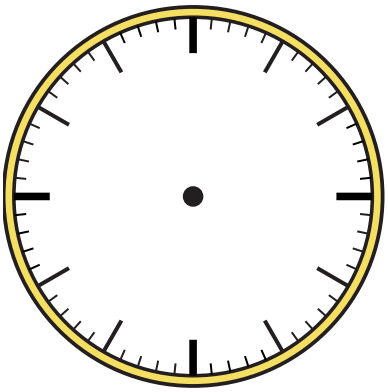

4) 3:00

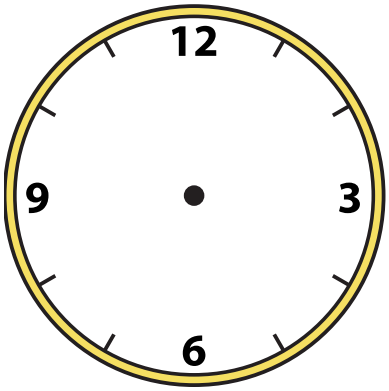

5) 3:30

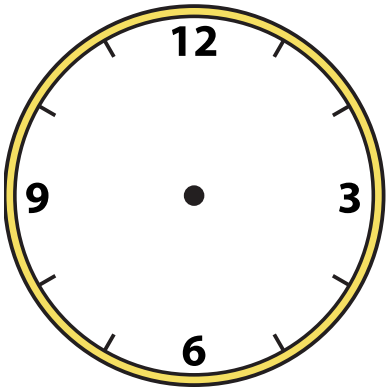

6)

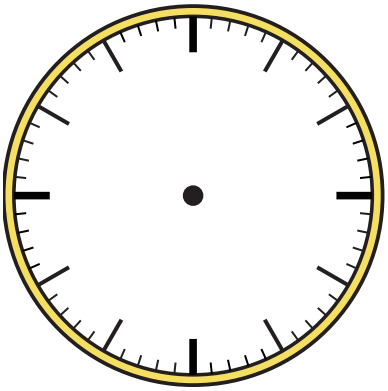

12:30

7)

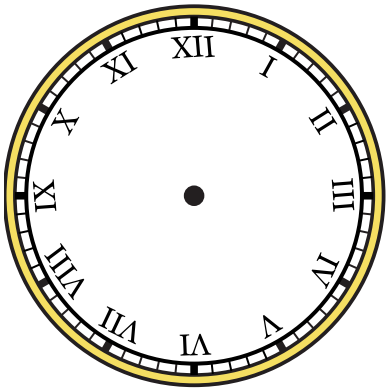

12:45

8)

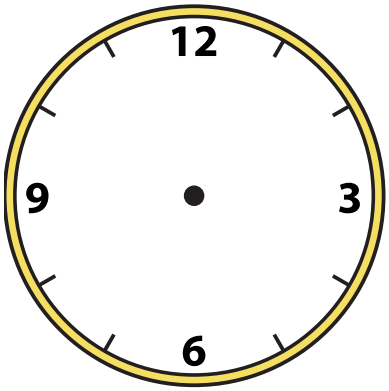

12:00

9) 3:45

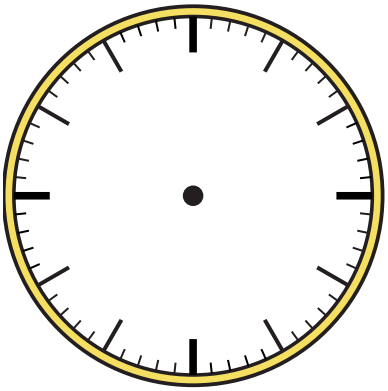

Creación de relojes

Nombre: **Clave De Respuestas**

Dibuje la manecilla de las horas y los minutos en el reloj para que represente la hora mostrada.

1) 2:15

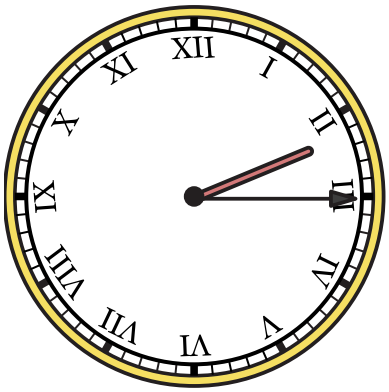

2) 5:45

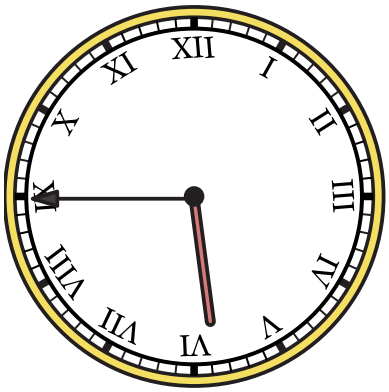

3) 5:00

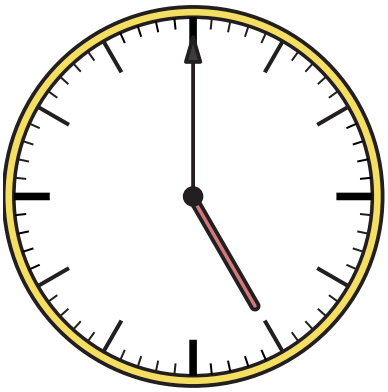

4) 3:00

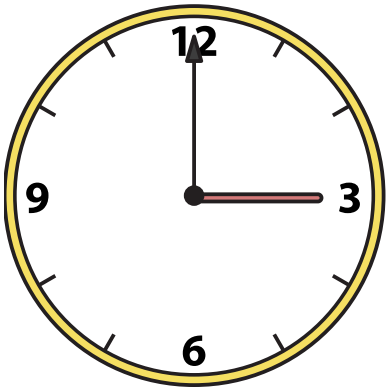

5) 3:30

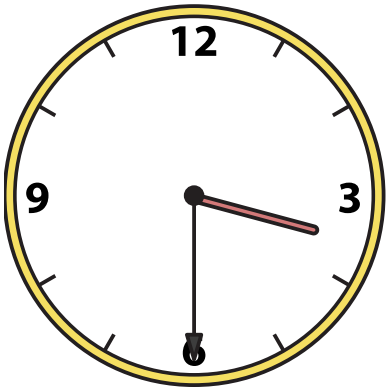

6)

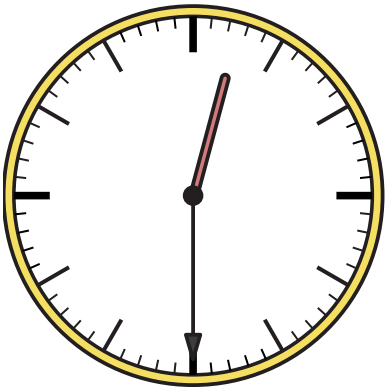

12:30

7)

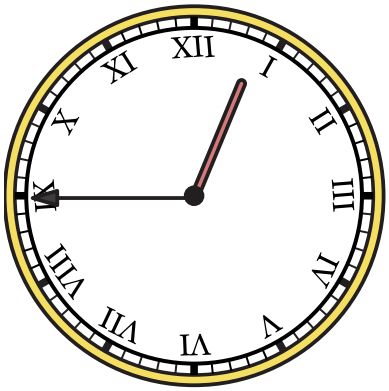

12:45

8)

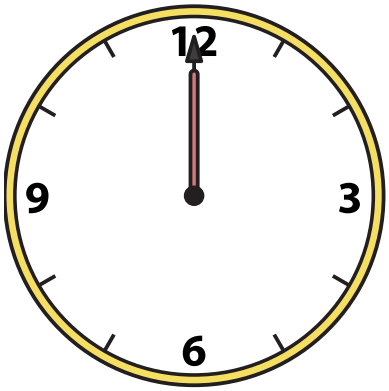

12:00

9) 3:45

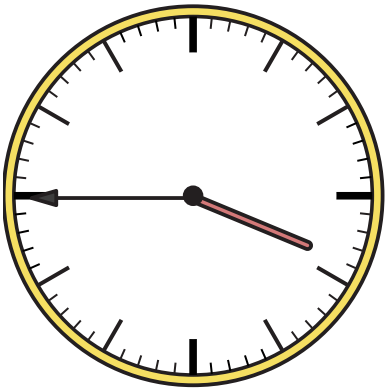

1-9	89	78	67	56	44	33	22	11	0