Creación de relojes Nombre:

**Dibuje la manecilla de las horas y los minutos en el reloj para que represente la hora mostrada.**

**1)** 9:15

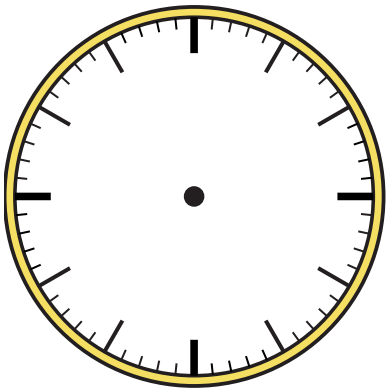

**2)**

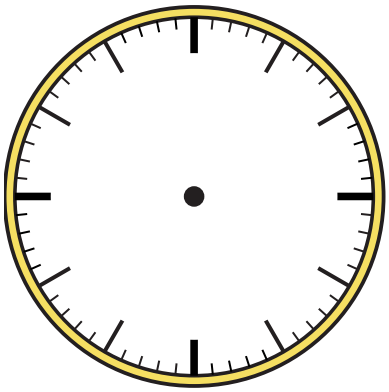

10:30

**3)** 6:00

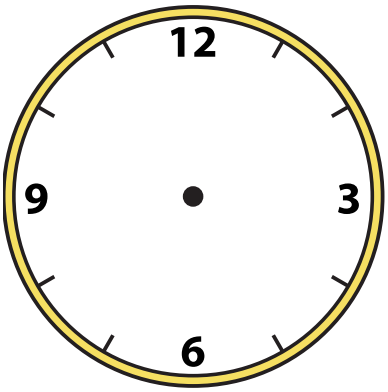


**4)**

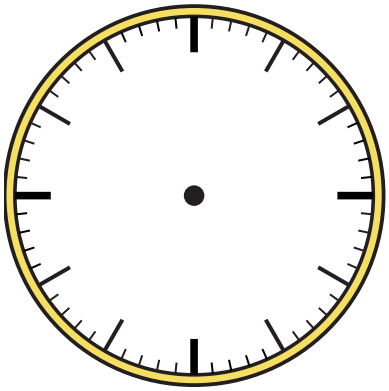

11:35

**5)** 1:25

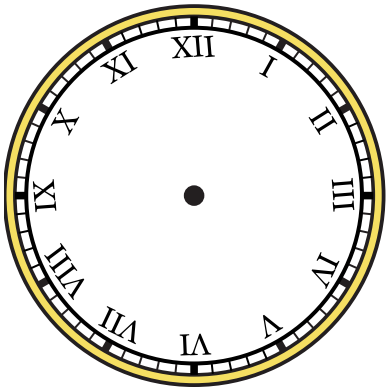


**6)** 6:15

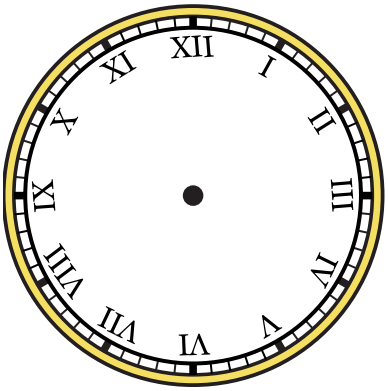


**7)** 1:50

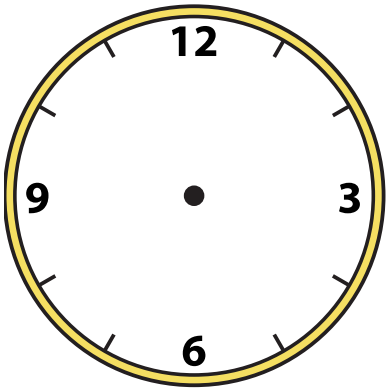


**8)** 1:00

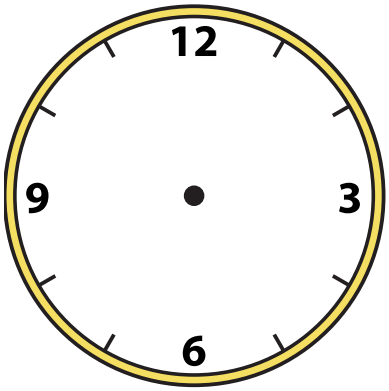


**9)** 1:15

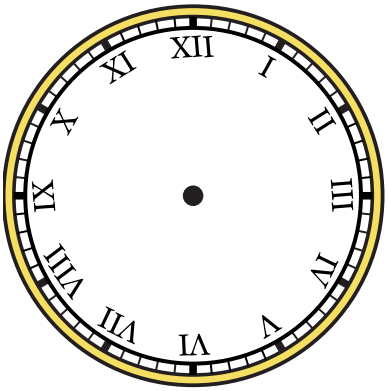

Creación de relojes

Nombre: **Clave De Respuestas**

**Dibuje la manecilla de las horas y los minutos en el reloj para que represente la hora mostrada.**

**1)** 9:15

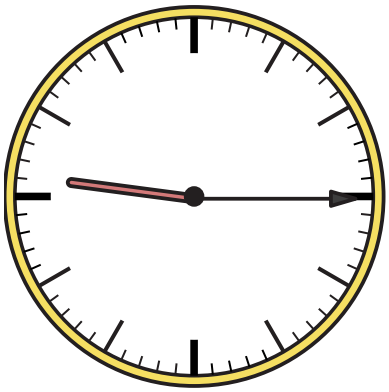

**2)**

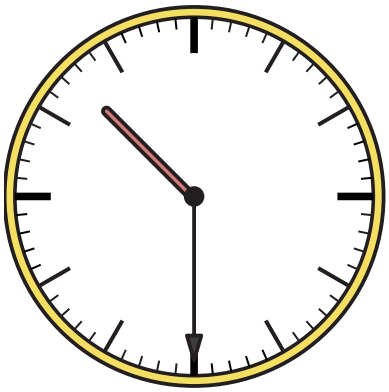

10:30

**3)** 6:00

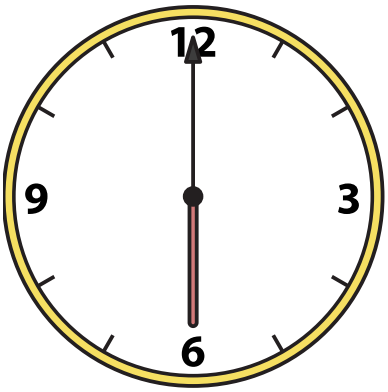


**4)**

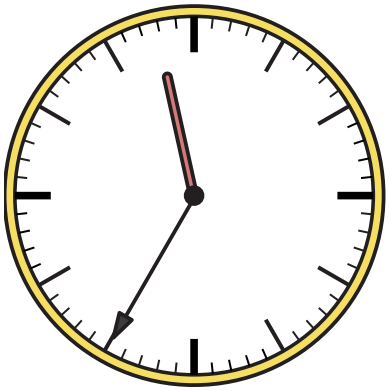

11:35

**5)** 1:25

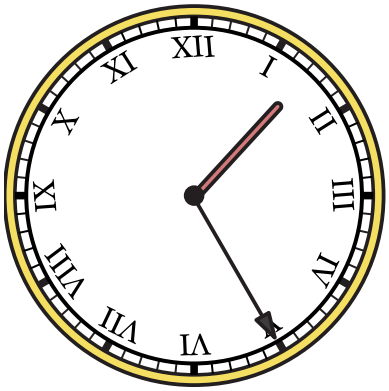


**6)** 6:15

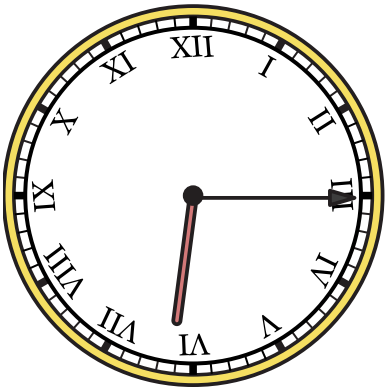


**7)** 1:50

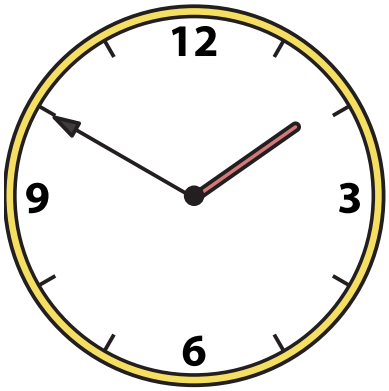


**8)** 1:00

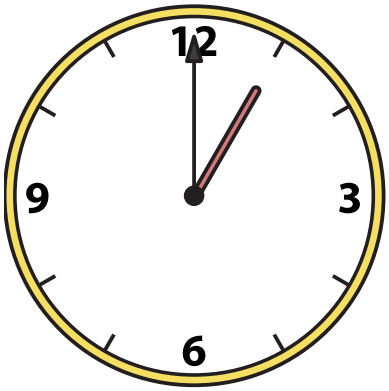


**9)** 1:15

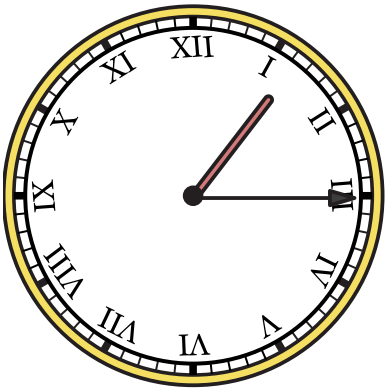




| 1-9 | 89 | 78 | 67 | 56 | 44 | 33 | 22 | 11 | 0 |
|---|---|---|---|---|---|---|---|---|---|