Llenando Rectas Numéricas Nombre:

Llenar los espacios vaciós en la recta numérica. Cada recta numérica se incrementa de a 1.

1)

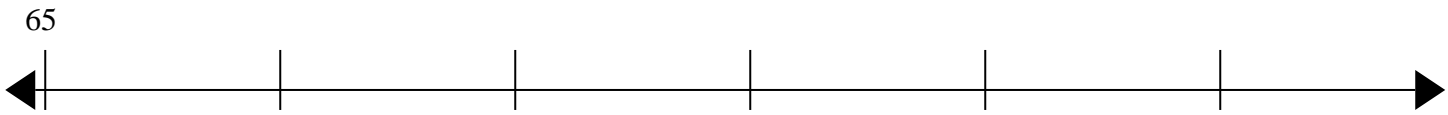

2)

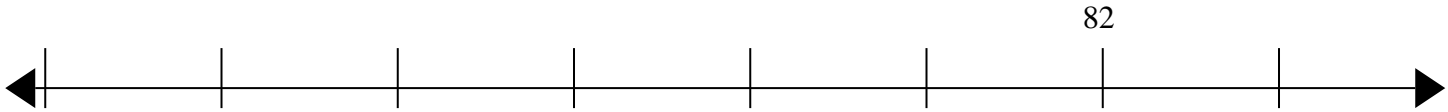

3)

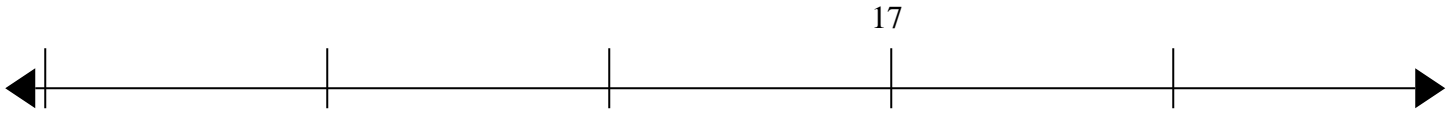

4)

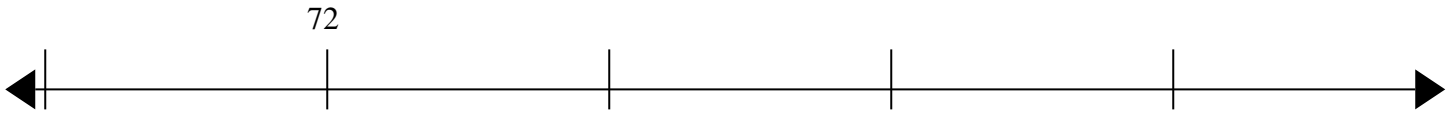

5)

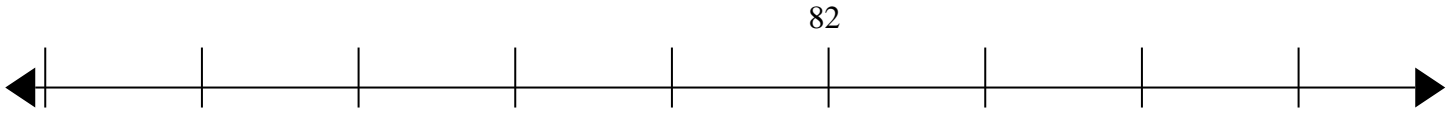

6)

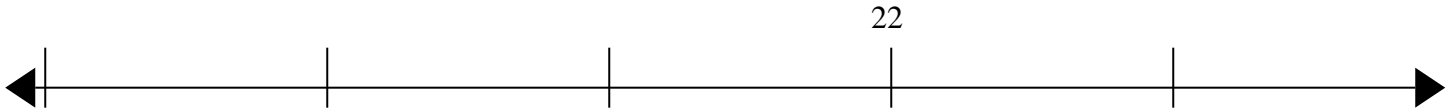

7)

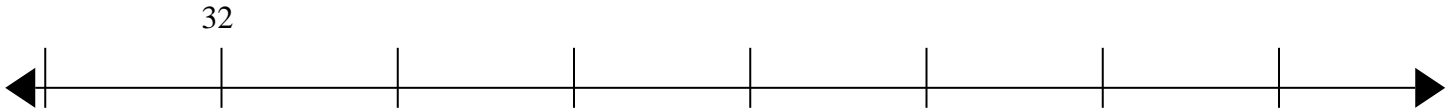

8)

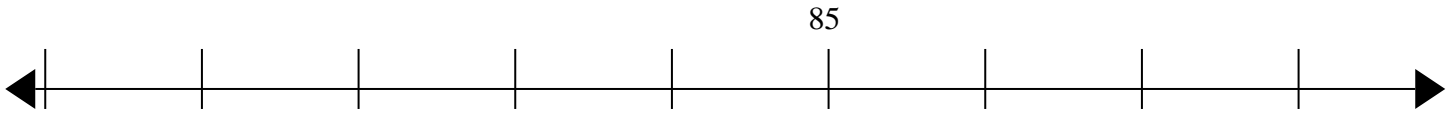

9)

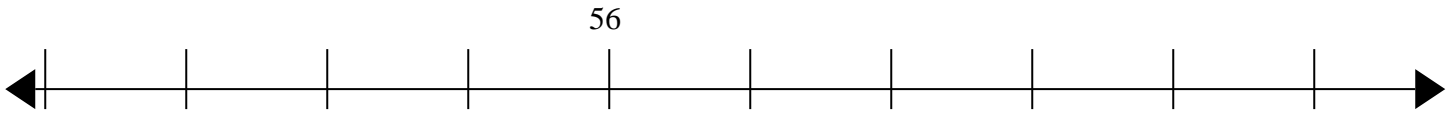

10)

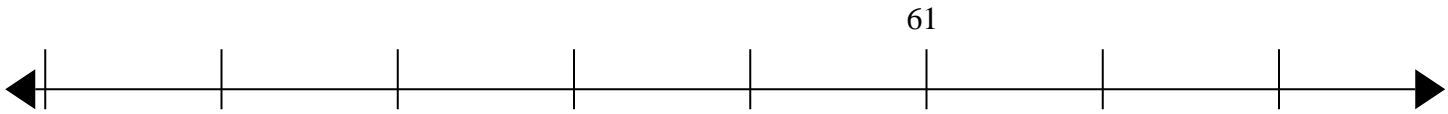

1-10	90	80	70	60	50	40	30	20	10	0

Llenar los espacios vaciós en la recta numérica. Cada recta numérica se incrementa de a 1.

1) 65 66 67 68 69 70

2) 76 77 78 79 80 81 82 83

3) 14 15 16 17 18

4) 71 72 73 74 75

5) 77 78 79 80 81 82 83 84 85

6) 19 20 21 22 23

7) 31 32 33 34 35 36 37 38

8) 80 81 82 83 84 85 86 87 88

9) 52 53 54 55 56 57 58 59 60 61

10) 56 57 58 59 60 61 62 63

1-10	90	80	70	60	50	40	30	20	10	0