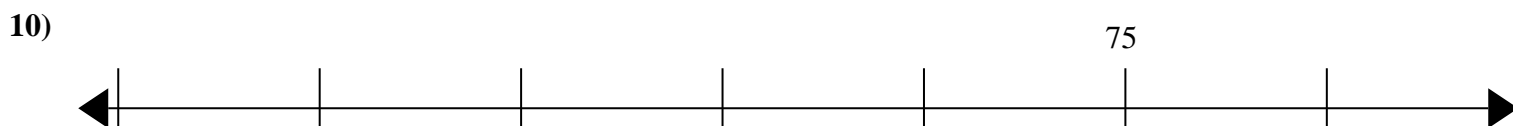



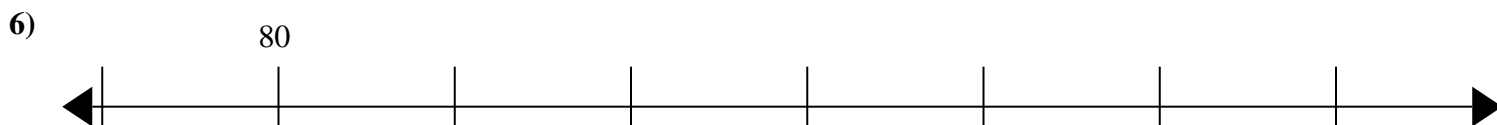





Llenar los espacios vacíos en la recta numérica. Cada recta numérica se incrementa de a 1.





Llenar los espacios vacíos en la recta numérica. Cada recta numérica se incrementa de a 1.

