Llenando Rectas Numéricas

Nombre:

Llenar los espacios vaciós en la recta numérica. Cada recta numérica se incrementa de a 1.

1)

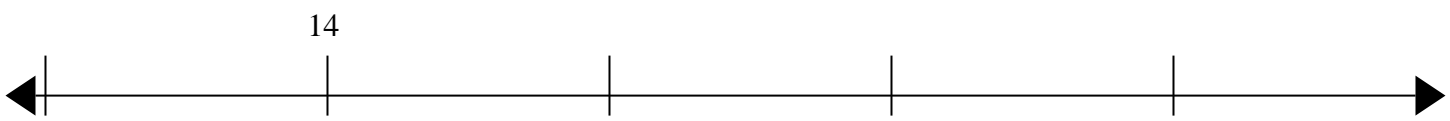

2)

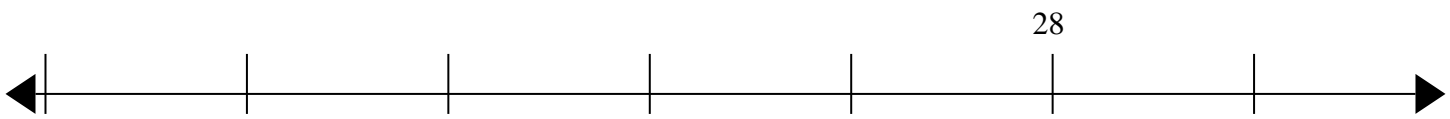

3)

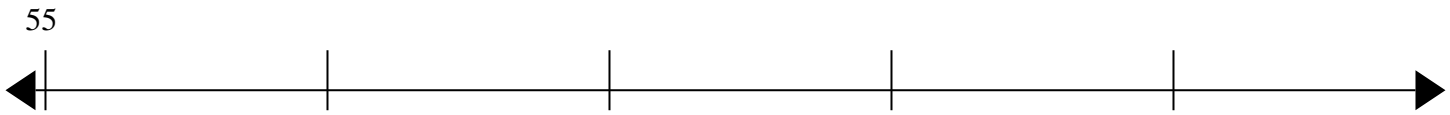

4)

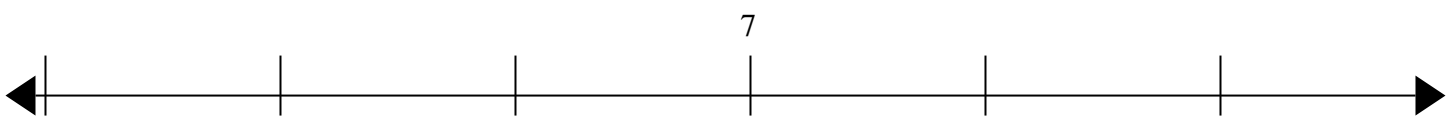

5)

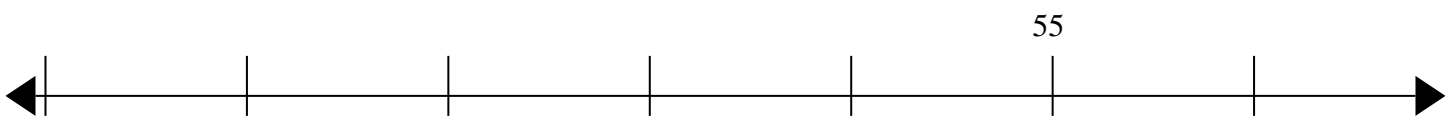

6)

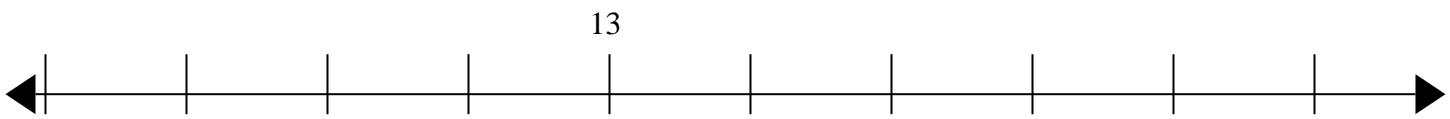

7)

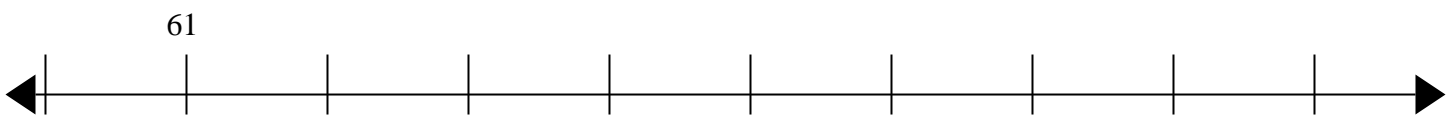

8)

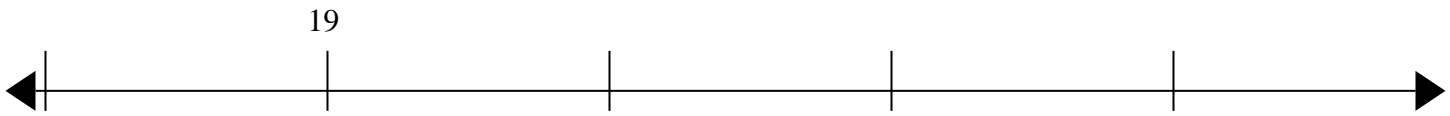

9)

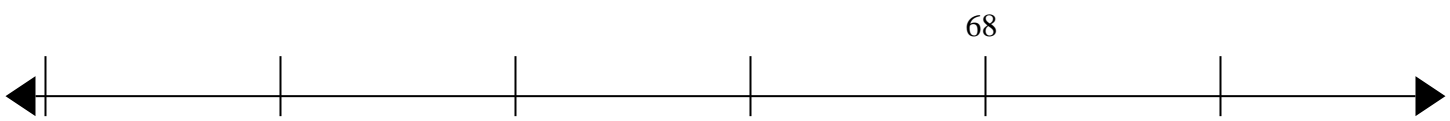

10)

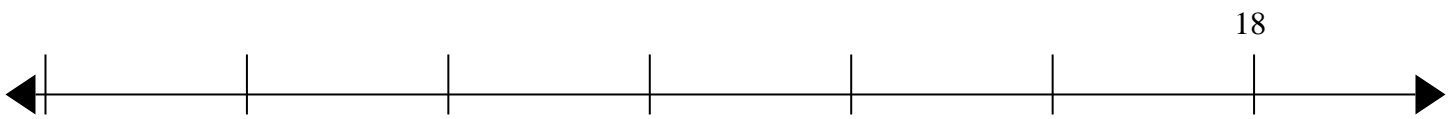

1-10	90	80	70	60	50	40	30	20	10	0

Llenar los espacios vaciós en la recta numérica. Cada recta numérica se incrementa de a 1.

1) 13 14 15 16 17

2) 23 24 25 26 27 28 29

3) 55 56 57 58 59

4) 4 5 6 7 8 9

5) 50 51 52 53 54 55 56

6) 9 10 11 12 13 14 15 16 17 18

7) 60 61 62 63 64 65 66 67 68 69

8) 18 19 20 21 22

9) 64 65 66 67 68 69

10) 12 13 14 15 16 17 18

1-10	90	80	70	60	50	40	30	20	10	0