Llenando Rectas Numéricas Nombre:

Llenar los espacios vaciós en la recta numérica. Cada recta numérica se incrementa de a 1.

1)

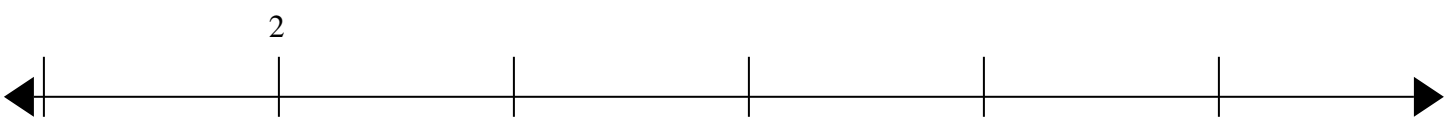

2)

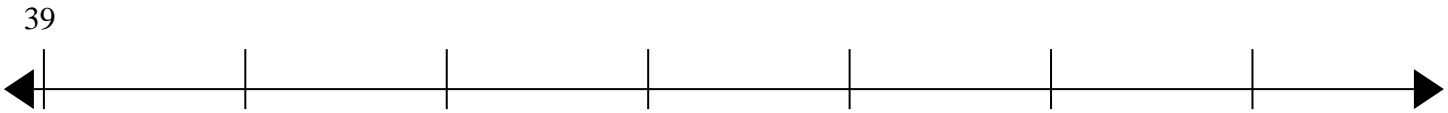

3)

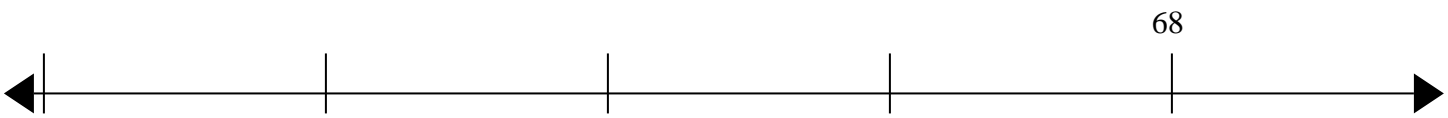

4)

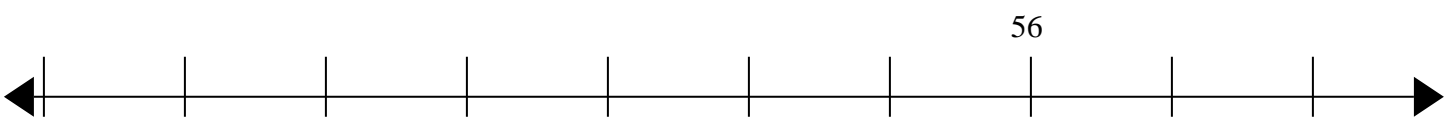

5)

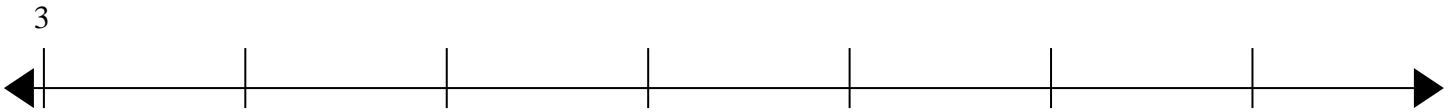

6)

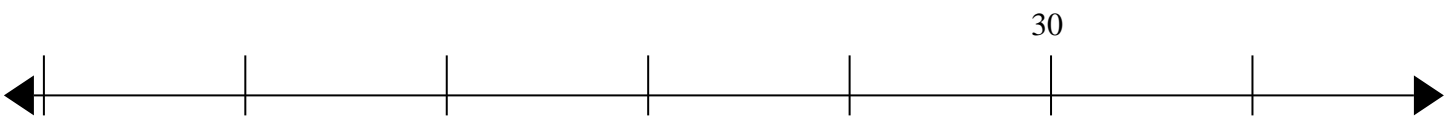

7)

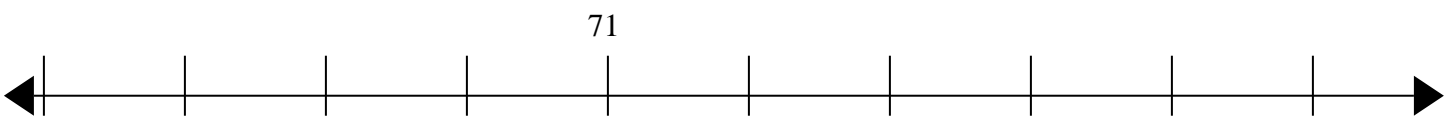

8)

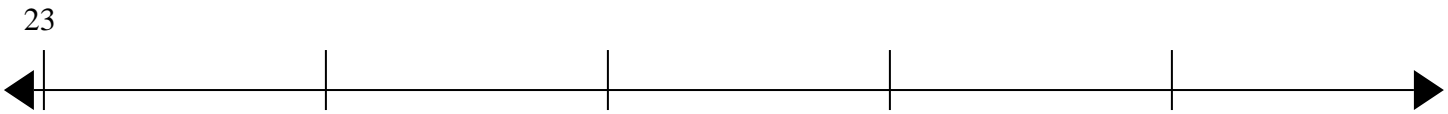

9)

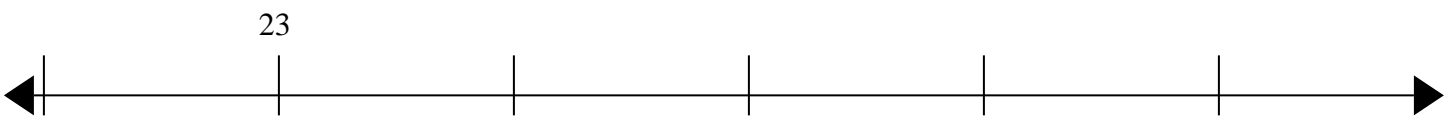

10)

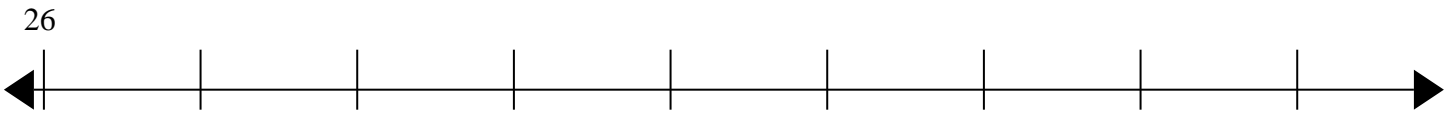

1-10	90	80	70	60	50	40	30	20	10	0

Llenando Rectas Numéricas

Nombre: **Clave De Respuestas**

Llenar los espacios vaciós en la recta numérica. Cada recta numérica se incrementa de a 1.

1) 1 2 3 4 5 6

2) 39 40 41 42 43 44 45

3) 64 65 66 67 68

4) 49 50 51 52 53 54 55 56 57 58

5) 3 4 5 6 7 8 9

6) 25 26 27 28 29 30 31

7) 67 68 69 70 71 72 73 74 75 76

8) 23 24 25 26 27

9) 22 23 24 25 26 27

10) 26 27 28 29 30 31 32 33 34

1-10	90	80	70	60	50	40	30	20	10	0