Igualando la Suma

Nombre:

Exprese el problema visual como una ecuación con respuesta.

1) 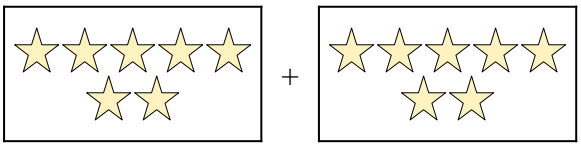

2) 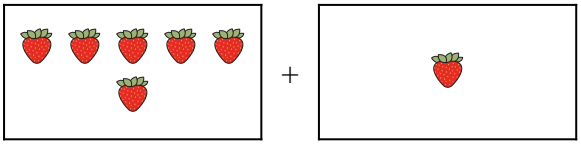

3) 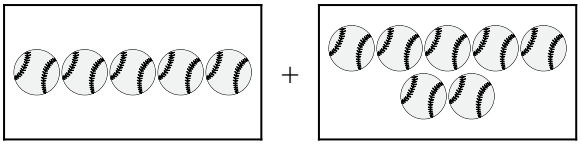

4) 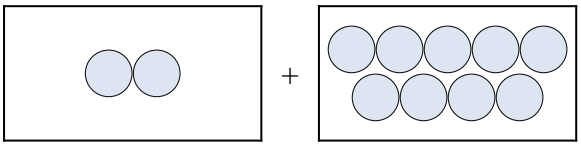

5) 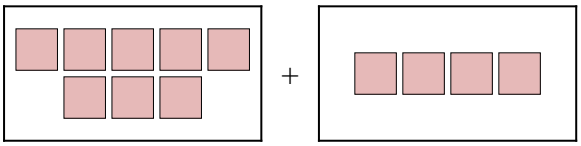

6) 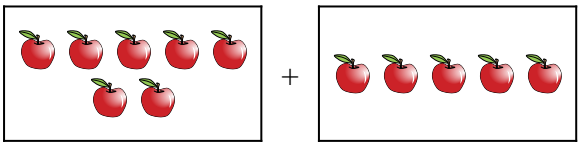

7) 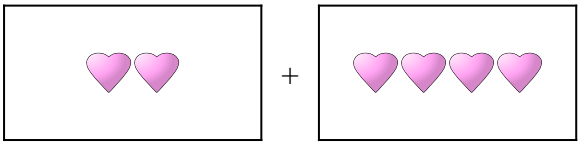

8) 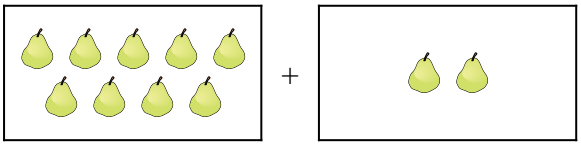

9) 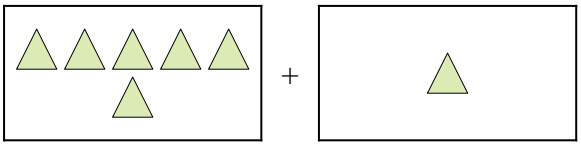

10) 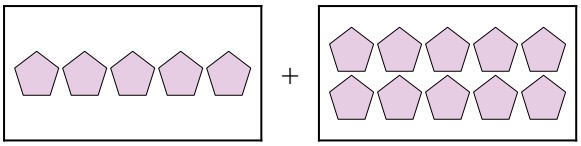

Respuestas

1. _____
2. _____
3. _____
4. _____
5. _____
6. _____
7. _____
8. _____
9. _____
10. _____

1-10	90	80	70	60	50	40	30	20	10	0

Igualando la Suma

Nombre: **Clave De Respuestas**

Exprese el problema visual como una ecuación con respuesta.

1) 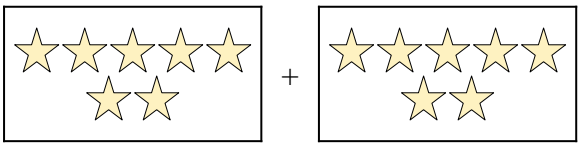

2) 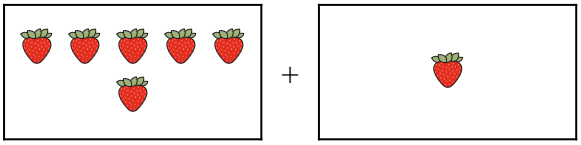

3) 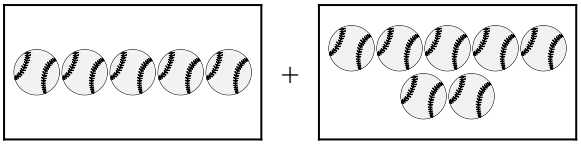

4) 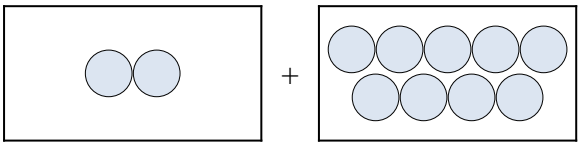

5) 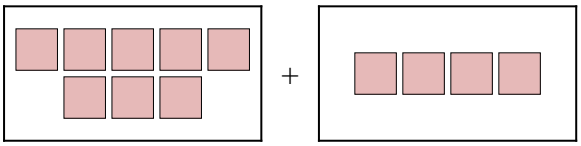

6) 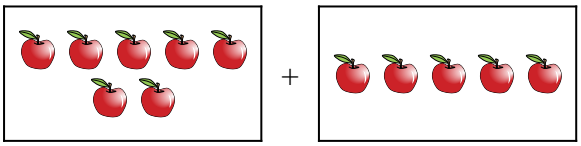

7) 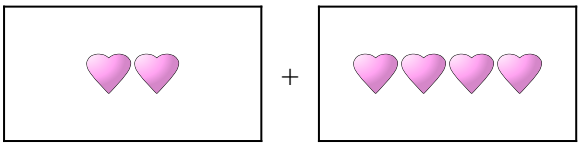

8) 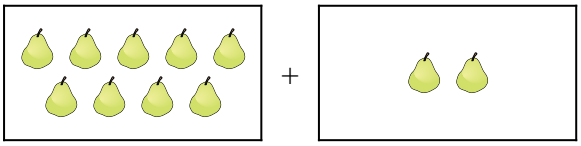

9) 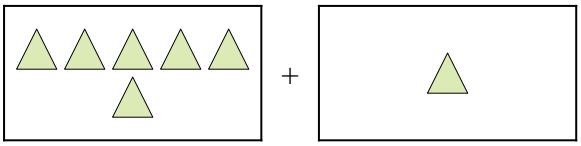

10) 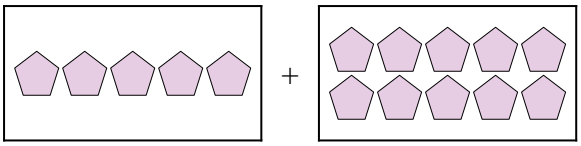

Respuestas

1. **7 + 7 = 14**
2. **6 + 1 = 7**
3. **5 + 7 = 12**
4. **2 + 9 = 11**
5. **8 + 4 = 12**
6. **7 + 5 = 12**
7. **2 + 4 = 6**
8. **9 + 2 = 11**
9. **6 + 1 = 7**
10. **5 + 10 = 15**

1-10	90	80	70	60	50	40	30	20	10	0