Multiplicar fracciones unitarias con la recta numérica Nombre:

Usa la recta numérica para resolver.

1)

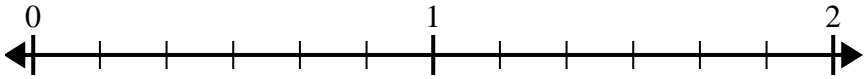

$6 \times \frac{1}{6} =$

2)

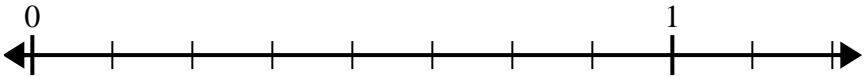

$4 \times \frac{1}{8} =$

3)

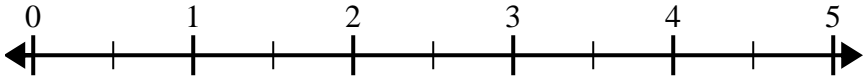

$\frac{1}{2} \times 9 =$

4)

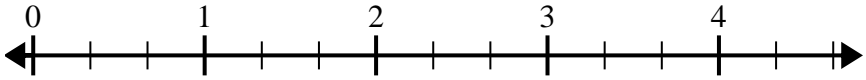

$8 \times \frac{1}{3} =$

5)

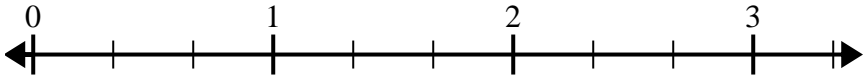

$7 \times \frac{1}{3} =$

6)

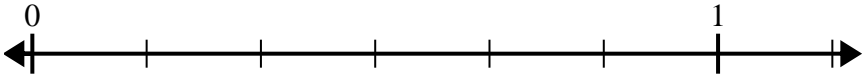

$\frac{1}{6} \times 2 =$

7)

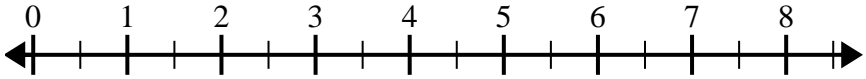

$8 \times \frac{1}{2} =$

8)

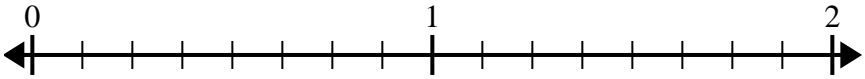

$\frac{1}{8} \times 6 =$

9)

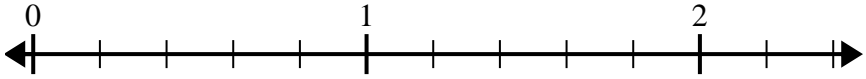

$\frac{1}{5} \times 8 =$

10)

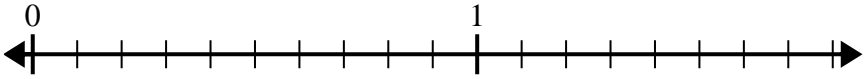

$\frac{1}{10} \times 6 =$

Respuestas

1. _____
2. _____
3. _____
4. _____
5. _____
6. _____
7. _____
8. _____
9. _____
10. _____

1-10	90	80	70	60	50	40	30	20	10	0

Multiplicar fracciones unitarias con la recta numérica Nombre: **Clave De Respuestas**

Usa la recta numérica para resolver.

1)

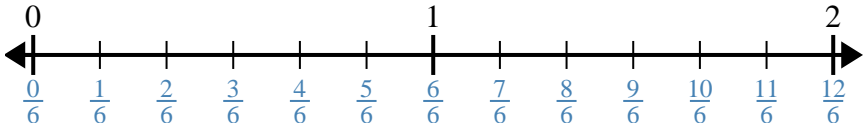

$6 \times \frac{1}{6} = 1\frac{0}{6}$

2)

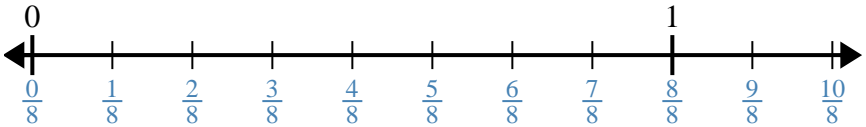

$4 \times \frac{1}{8} = \frac{4}{8}$

3)

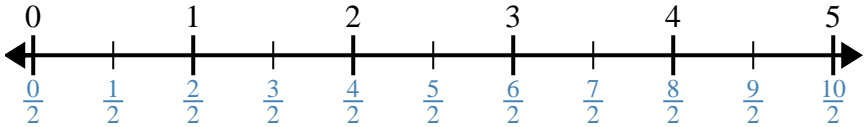

$\frac{1}{2} \times 9 = 4\frac{1}{2}$

4)

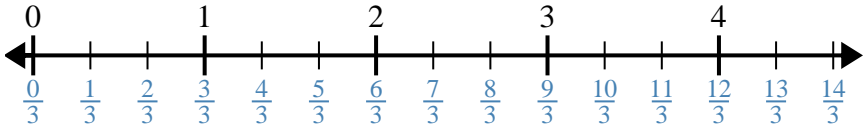

$8 \times \frac{1}{3} = 2\frac{2}{3}$

5)

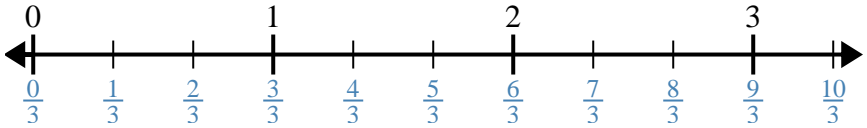

$7 \times \frac{1}{3} = 2\frac{1}{3}$

6)

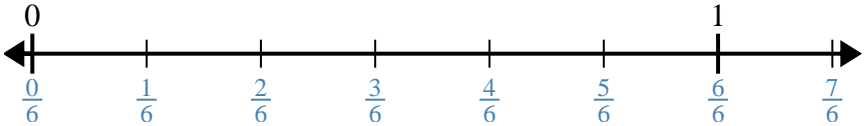

$\frac{1}{6} \times 2 = \frac{2}{6}$

7)

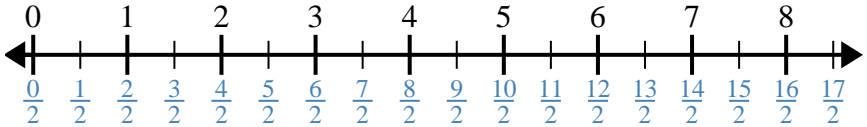

$8 \times \frac{1}{2} = 4\frac{0}{2}$

8)

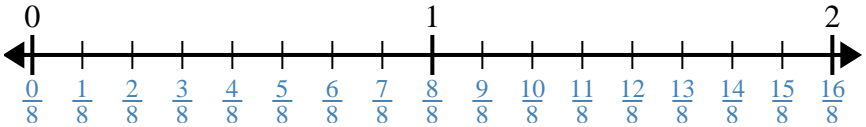

$\frac{1}{8} \times 6 = \frac{6}{8}$

9)

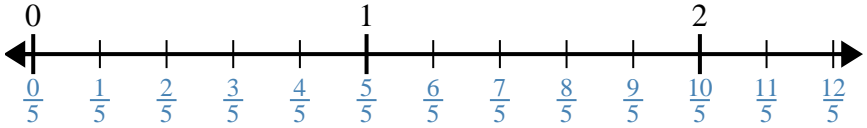

$\frac{1}{5} \times 8 = 1\frac{3}{5}$

10)

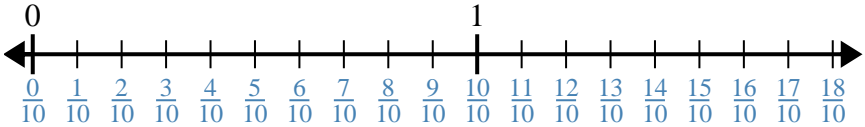

$\frac{1}{10} \times 6 = \frac{6}{10}$

Respuestas

1. $1\frac{0}{6}$
2. $\frac{4}{8}$
3. $4\frac{1}{2}$
4. $2\frac{2}{3}$
5. $2\frac{1}{3}$
6. $\frac{2}{6}$
7. $4\frac{0}{2}$
8. $\frac{6}{8}$
9. $1\frac{3}{5}$
10. $\frac{6}{10}$

1-10	90	80	70	60	50	40	30	20	10	0

Multiplicar fracciones unitarias con la recta numérica Nombre:

Usa la recta numérica para resolver.

$2\frac{2}{3}$	$2\frac{1}{3}$	$\frac{6}{10}$	$\frac{6}{8}$
$\frac{4}{8}$	$4\frac{1}{2}$	$4\frac{0}{2}$	$1\frac{3}{5}$
$1\frac{0}{6}$	$\frac{2}{6}$		

1)

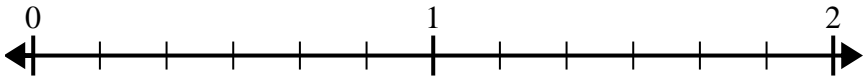

$6 \times \frac{1}{6} =$

2)

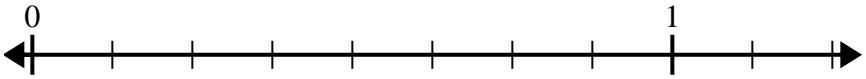

$4 \times \frac{1}{8} =$

3)

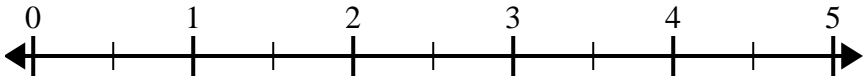

$\frac{1}{2} \times 9 =$

4)

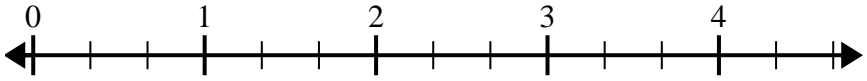

$8 \times \frac{1}{3} =$

5)

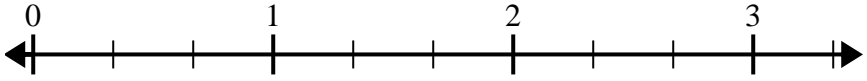

$7 \times \frac{1}{3} =$

6)

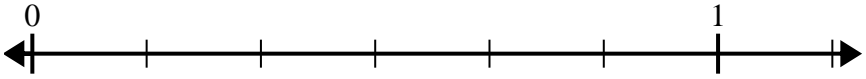

$\frac{1}{6} \times 2 =$

7)

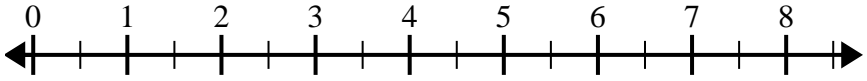

$8 \times \frac{1}{2} =$

8)

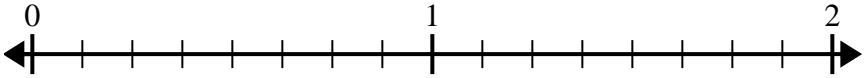

$\frac{1}{8} \times 6 =$

9)

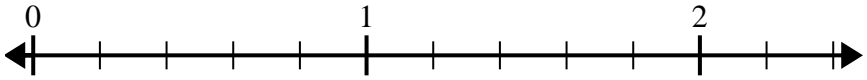

$\frac{1}{5} \times 8 =$

10)

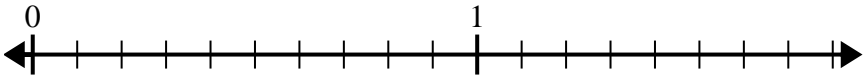

$\frac{1}{10} \times 6 =$

Respuestas

1. _____
2. _____
3. _____
4. _____
5. _____
6. _____
7. _____
8. _____
9. _____
10. _____