Identificando Figuras

Nombre:

Determinar si la forma mostrada es un 'Triángulo', 'Cuadrado', 'Rectángulo', 'Hexágono' u 'Otro'.

1)

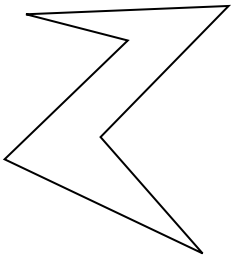

2)

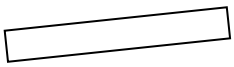

3)

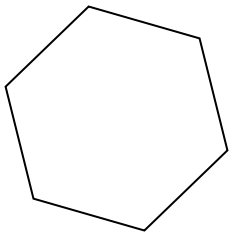

4)

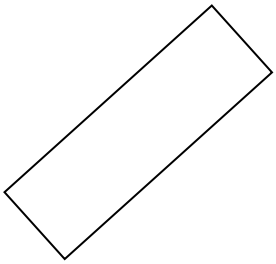

5)

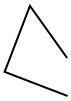

6)

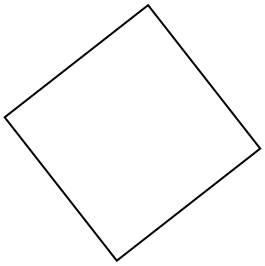

7)

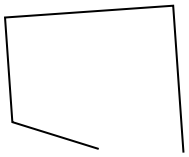

8)

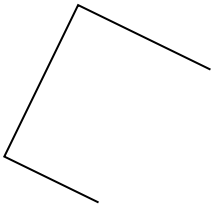

9)

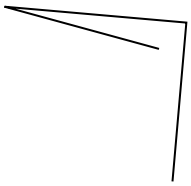

10)

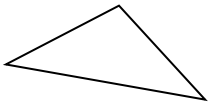

11)

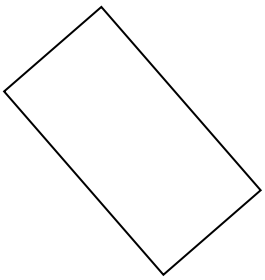

12)

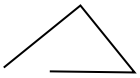

13)

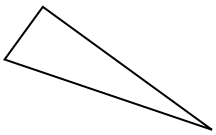

14)

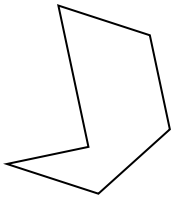

15)

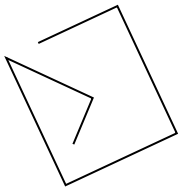

Respuestas

1. _____
2. _____
3. _____
4. _____
5. _____
6. _____
7. _____
8. _____
9. _____
10. _____
11. _____
12. _____
13. _____
14. _____
15. _____

1-10	93	87	80	73	67	60	53	47	40	33
11-15	27	20	13	7	0					

Identificando Figuras

Nombre: **Clave De Respuestas**

Determinar si la forma mostrada es un 'Triángulo', 'Cuadrado', 'Rectángulo', 'Hexágono' u 'Otro'.

1)

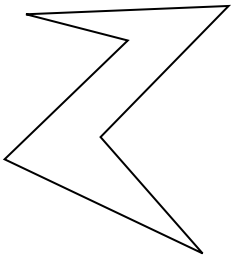

2)

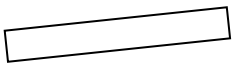

3)

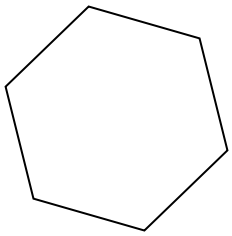

4)

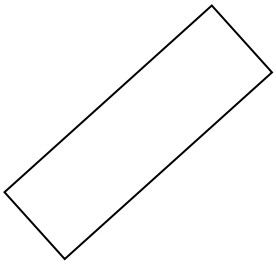

5)

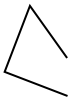

6)

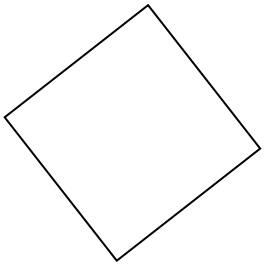

7)

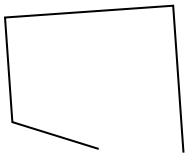

8)

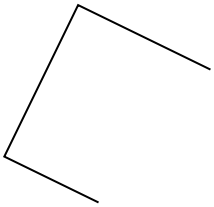

9)

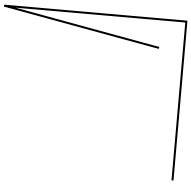

10)

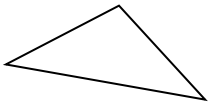

11)

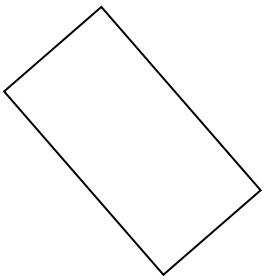

12)

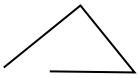

13)

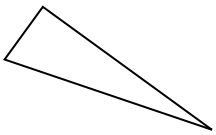

14)

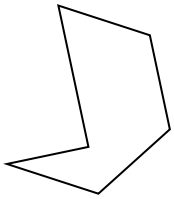

15)

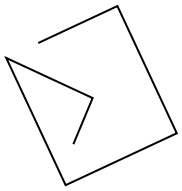

Respuestas

1. hexágono
2. rectangle
3. hexágono
4. rectangle
5. Otra
6. square
7. Otra
8. Otra
9. Otra
10. triangle
11. rectangle
12. Otra
13. triangle
14. hexágono
15. Otra

1-10	93	87	80	73	67	60	53	47	40	33
11-15	27	20	13	7	0					