**Dibuje la manecilla de las horas y los minutos en el reloj para que represente la hora mostrada.**

**1)**

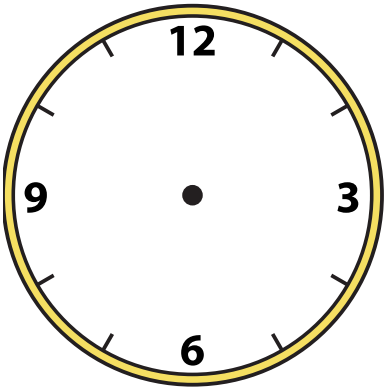

12:00

**2)** 6:15

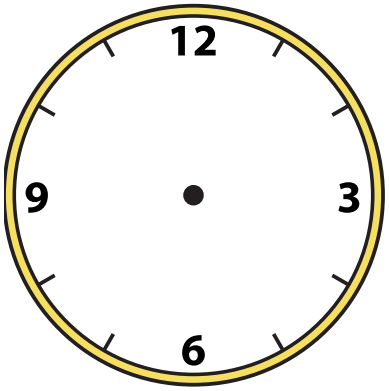


**3)** 7:45

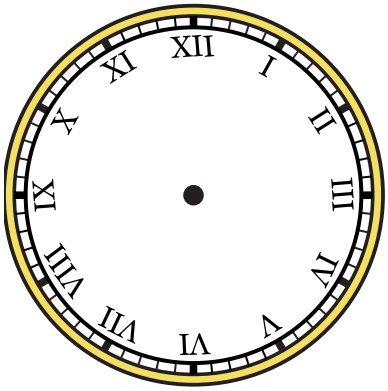


**4)** 8:30

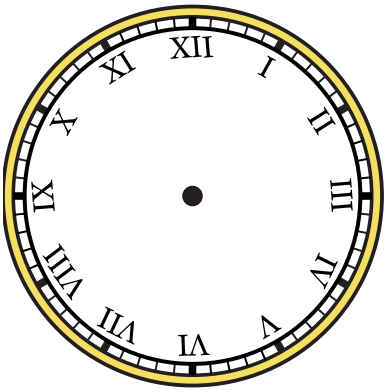


**5)** 2:00

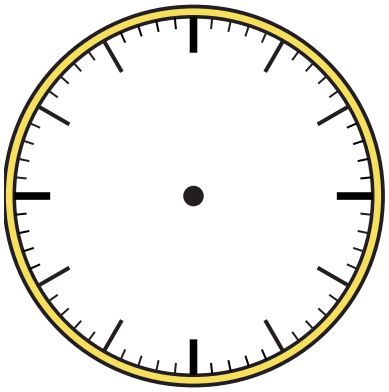

**6)** 2:45

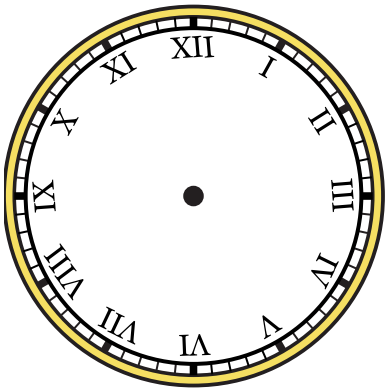


**7)**

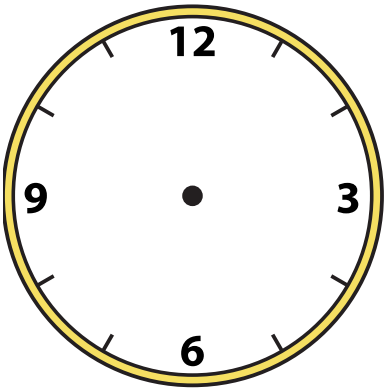

12:15

**8)** 2:30

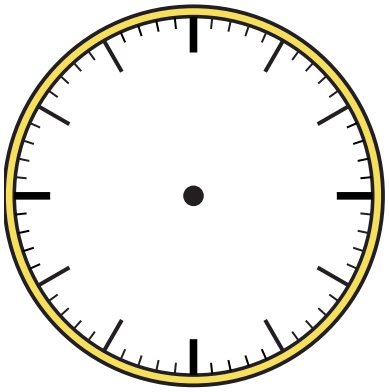

**9)** 9:45

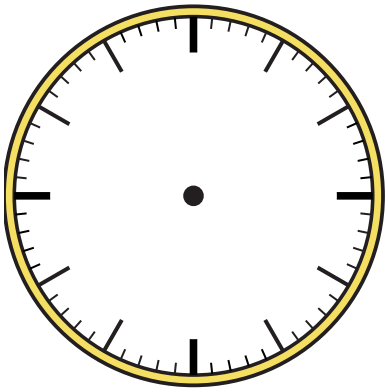



| 1-9 | 89 | 78 | 67 | 56 | 44 | 33 | 22 | 11 | 0 |
|---|---|---|---|---|---|---|---|---|---|

**Dibuje la manecilla de las horas y los minutos en el reloj para que represente la hora mostrada.**

**1)**

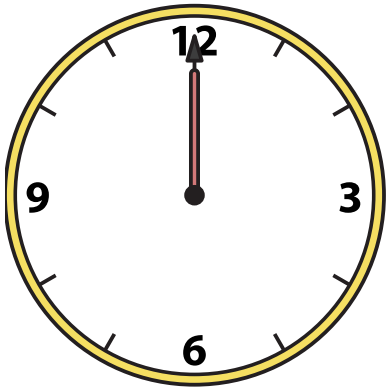

12:00

**2)** 6:15

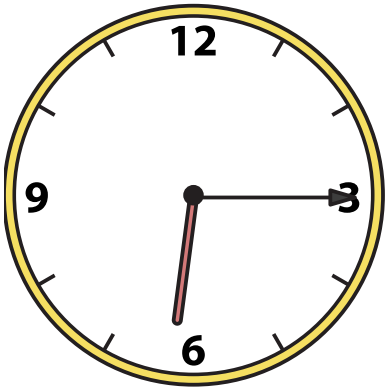


**3)** 7:45

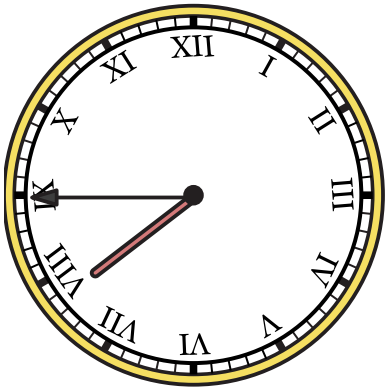


**4)** 8:30

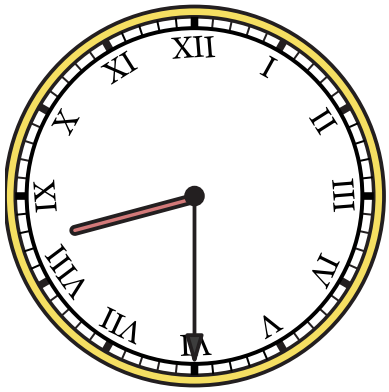


**5)** 2:00

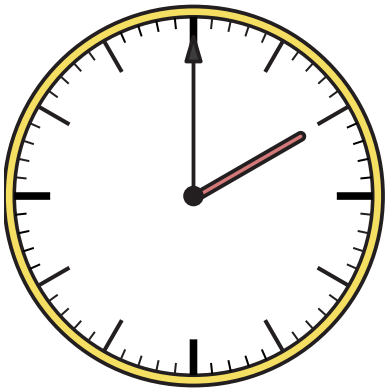

**6)** 2:45

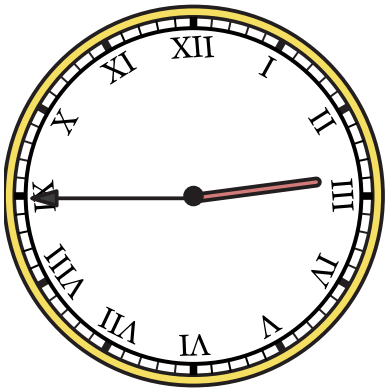


**7)**

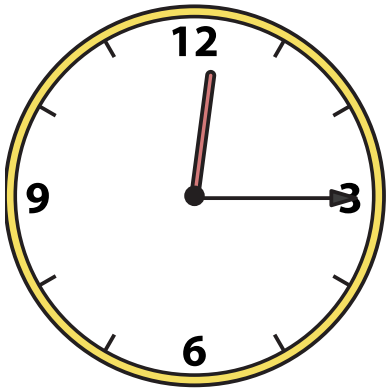

12:15

**8)** 2:30

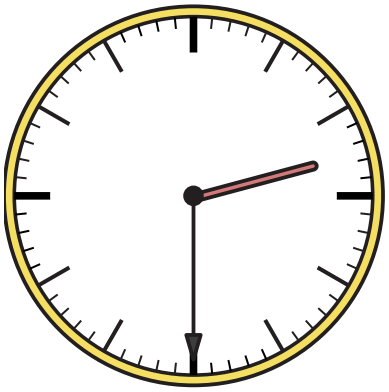

**9)** 9:45

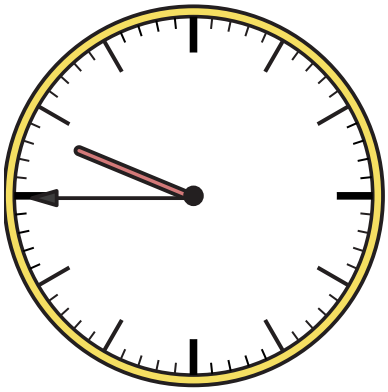



| 1-9 | 89 | 78 | 67 | 56 | 44 | 33 | 22 | 11 | 0 |
|---|---|---|---|---|---|---|---|---|---|