Creación de relojes Nombre:

Dibuje la manecilla de las horas y los minutos en el reloj para que represente la hora mostrada.

1) 4:30

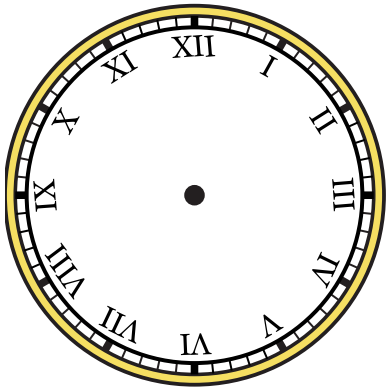

2) 3:45

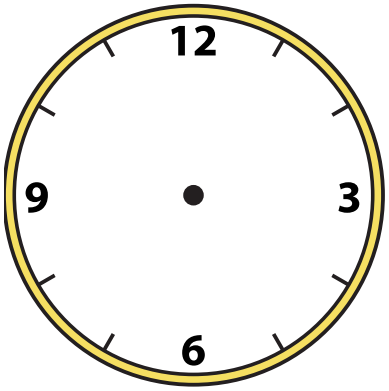

3) 8:15

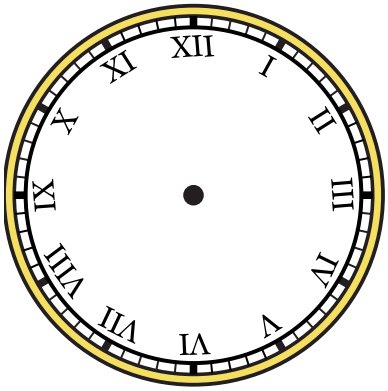

4)

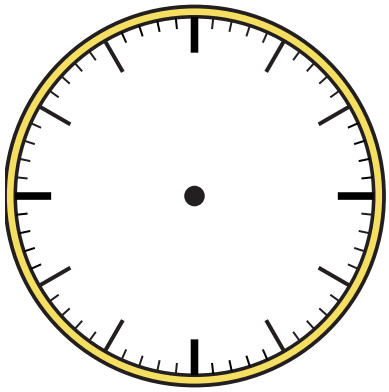

12:45

5)

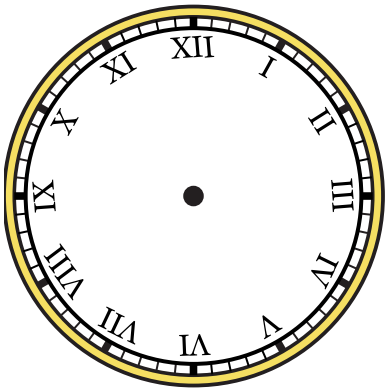

12:15

6) 6:00

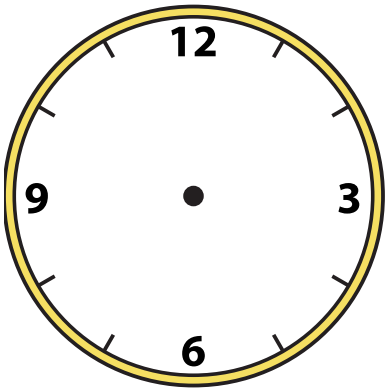

7) 2:30

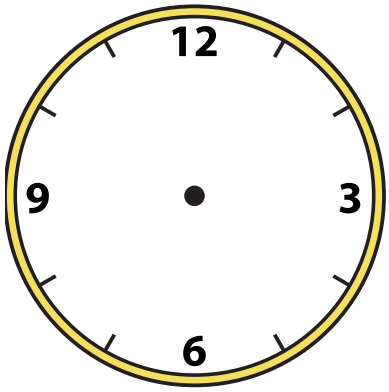

8)

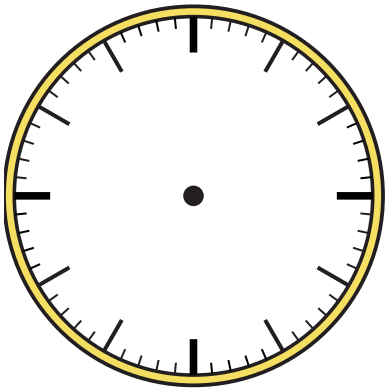

12:45

9) 8:00

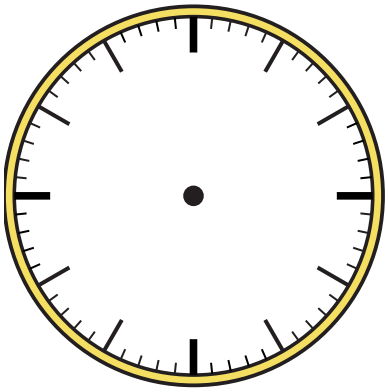

Creación de relojes

Nombre: **Clave De Respuestas**

Dibuje la manecilla de las horas y los minutos en el reloj para que represente la hora mostrada.

1) 4:30

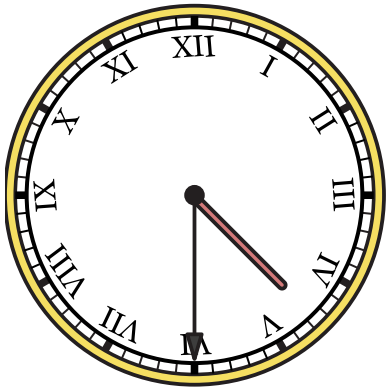

2) 3:45

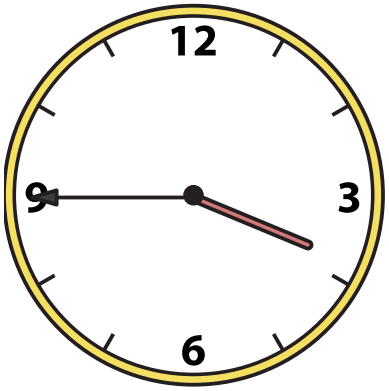

3) 8:15

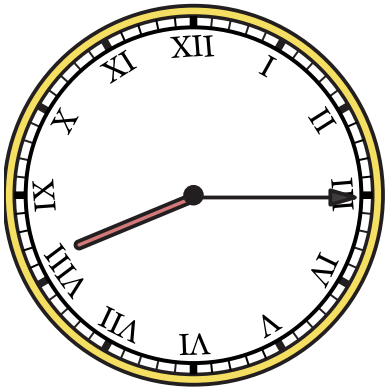

4)

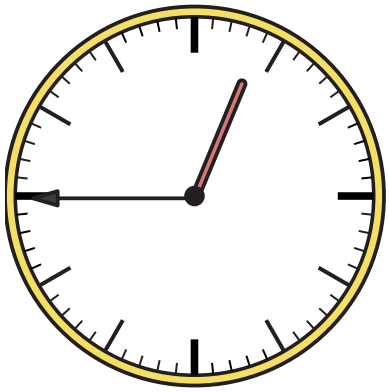

12:45

5)

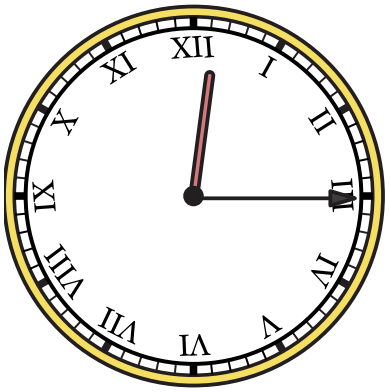

12:15

6) 6:00

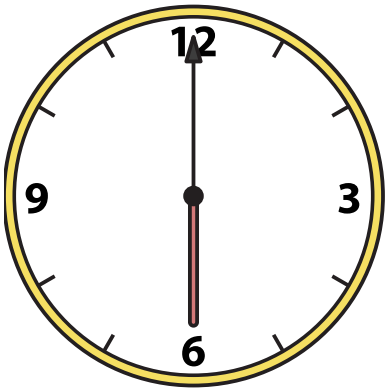

7) 2:30

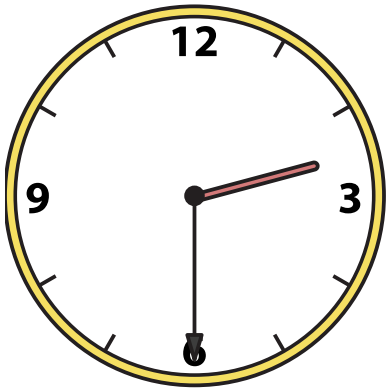

8)

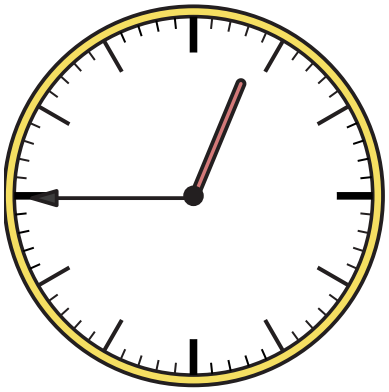

12:45

9) 8:00

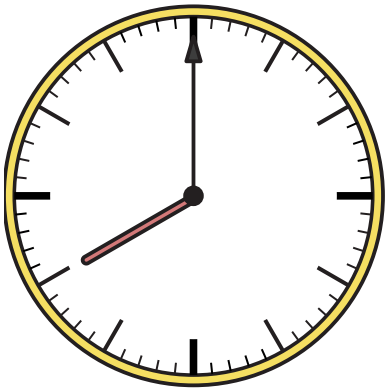