Creación de relojes Nombre:

Dibuje la manecilla de las horas y los minutos en el reloj para que represente la hora mostrada.

1) 7:18

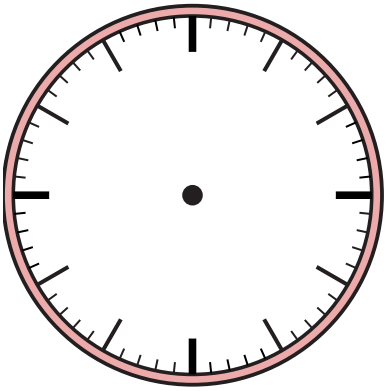

2) 2:26

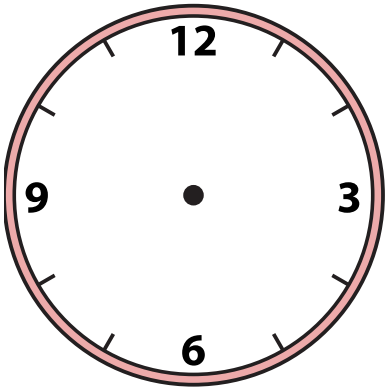

3) 5:18

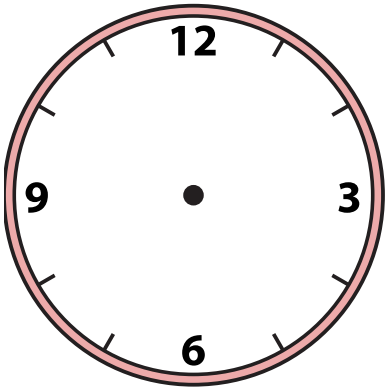

4)

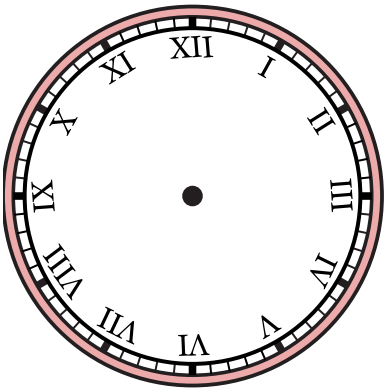

11:42

5)

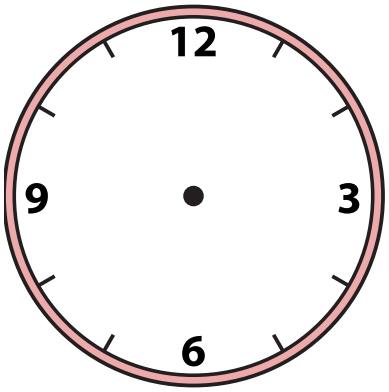

11:35

6)

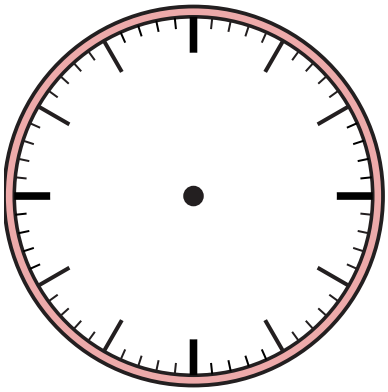

12:31

7)

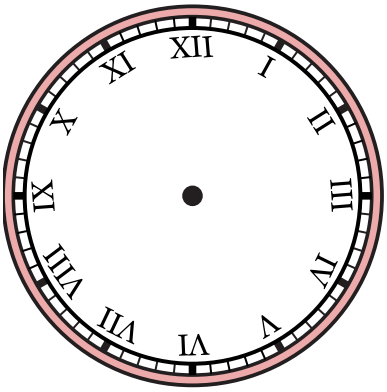

11:56

8)

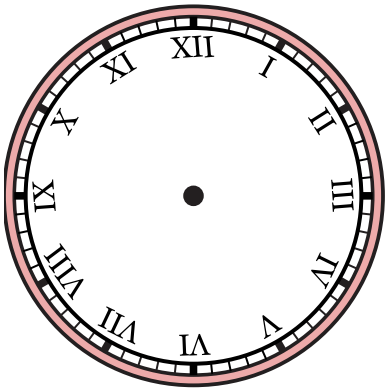

12:02

9) 7:12

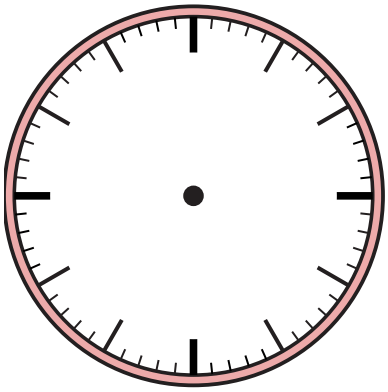

Creación de relojes

Nombre: **Clave De Respuestas**

Dibuje la manecilla de las horas y los minutos en el reloj para que represente la hora mostrada.

1) 7:18

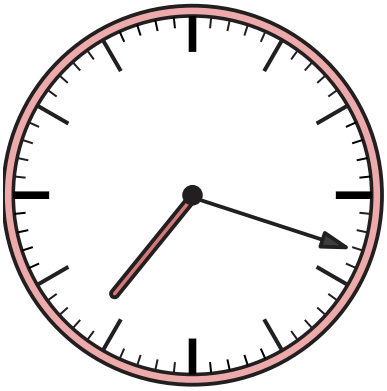

2) 2:26

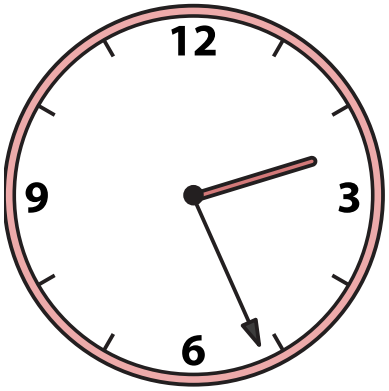

3) 5:18

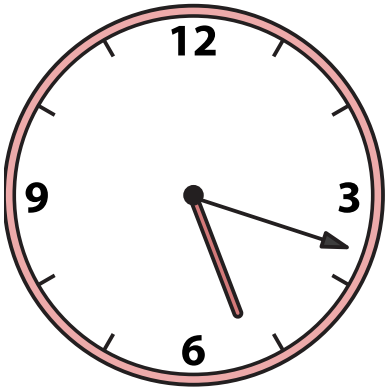

4)

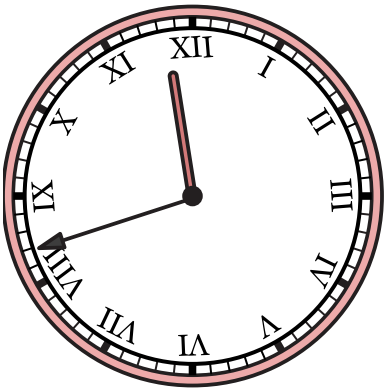

11:42

5)

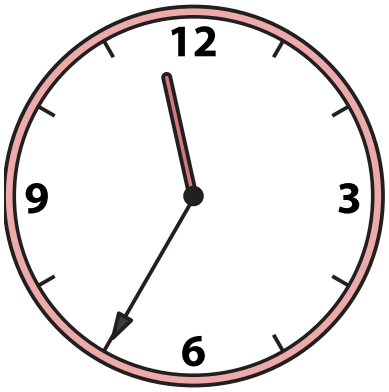

11:35

6)

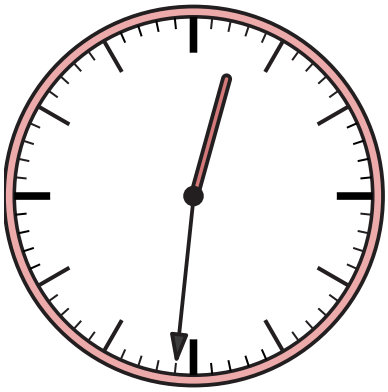

12:31

7)

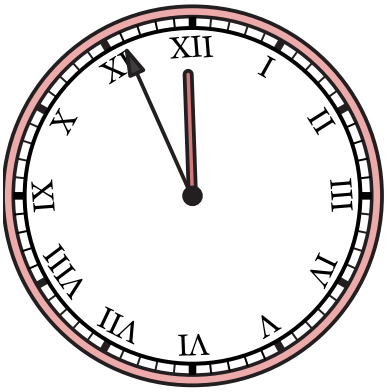

11:56

8)

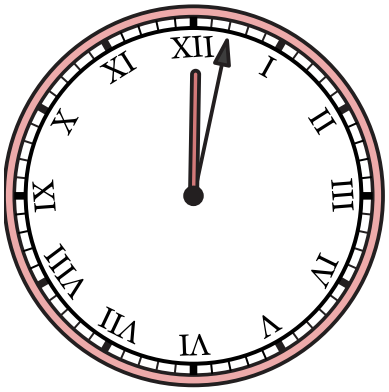

12:02

9) 7:12

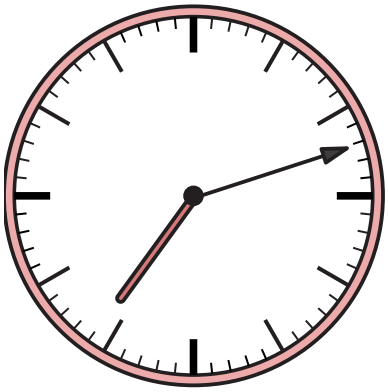

1-9	89	78	67	56	44	33	22	11	0