Creación de relojes Nombre:

Dibuje la manecilla de las horas y los minutos en el reloj para que represente la hora mostrada.

1)

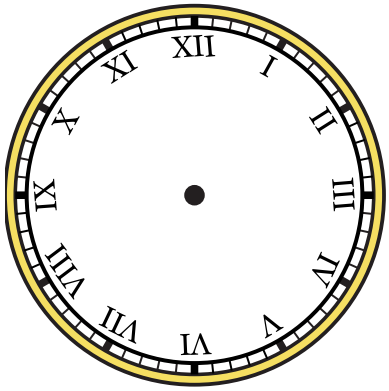

12:35

2)

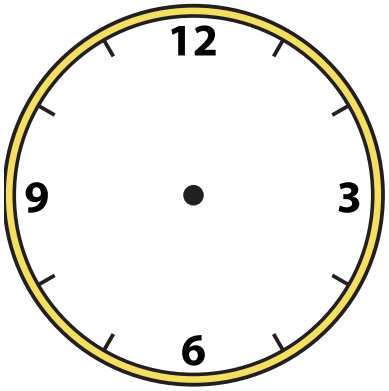

12:25

3)

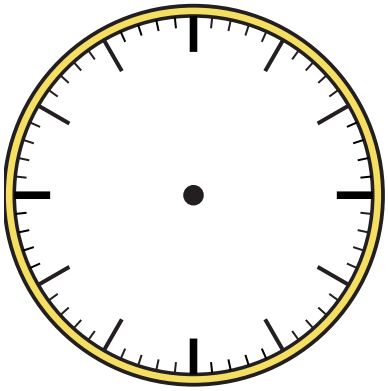

11:55

4)

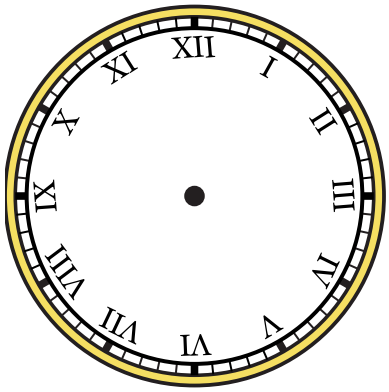

12:00

5) 5:15

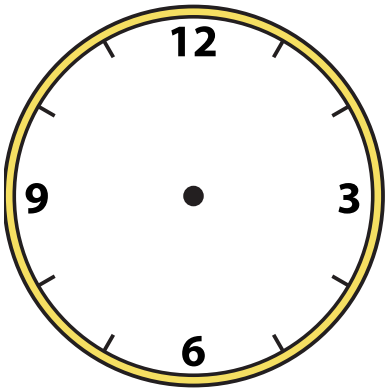

6) 3:40

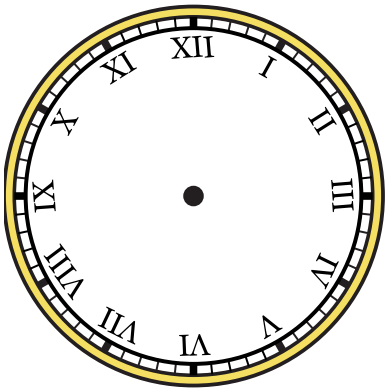

7) 4:30

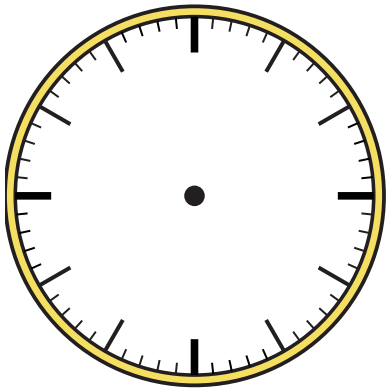

8)

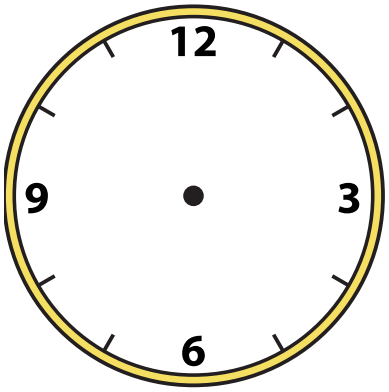

11:20

9)

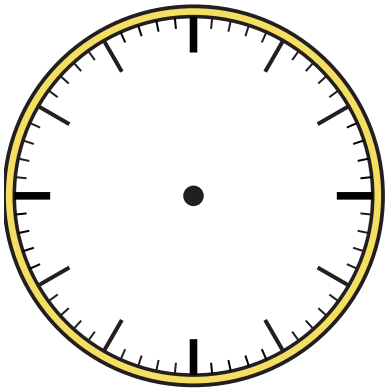

12:55

Creación de relojes

Nombre: **Clave De Respuestas**

Dibuje la manecilla de las horas y los minutos en el reloj para que represente la hora mostrada.

1)

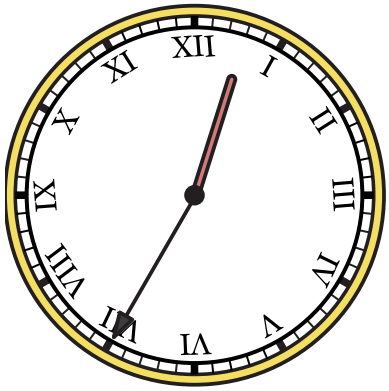

12:35

2)

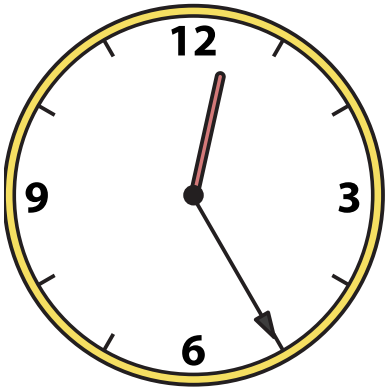

12:25

3)

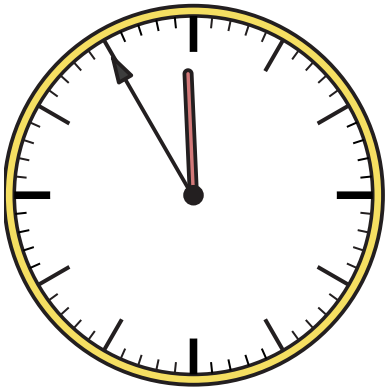

11:55

4)

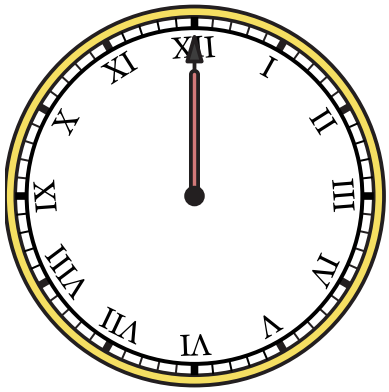

12:00

5) 5:15

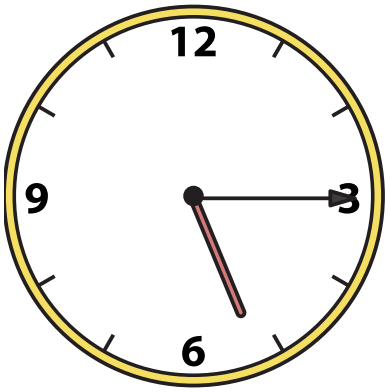

6) 3:40

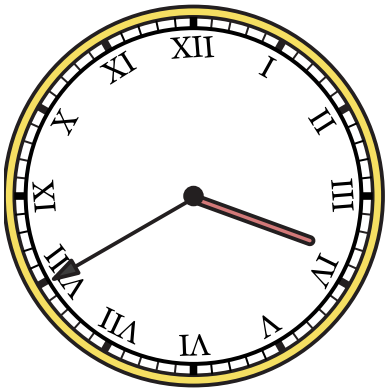

7) 4:30

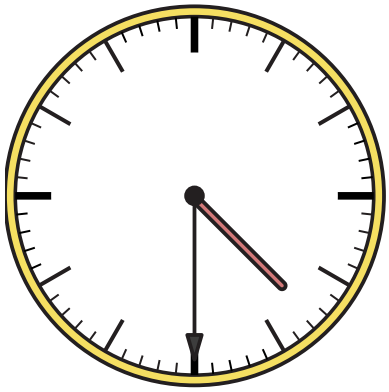

8)

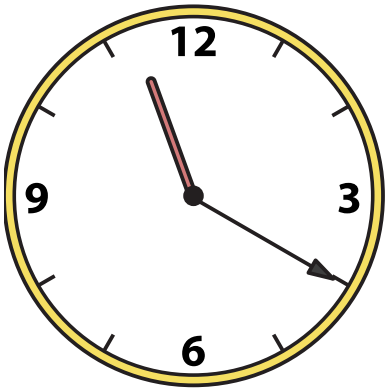

11:20

9)

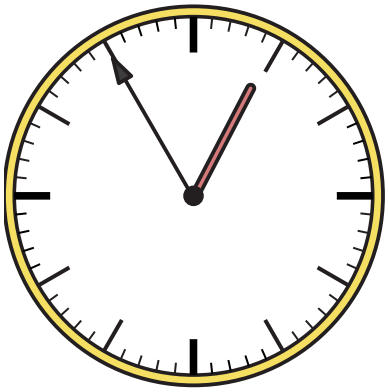

12:55