Llenando Rectas Numéricas Nombre:

Llenar los espacios vaciós en la recta numérica. Cada recta numérica se incrementa de a 1.

1)

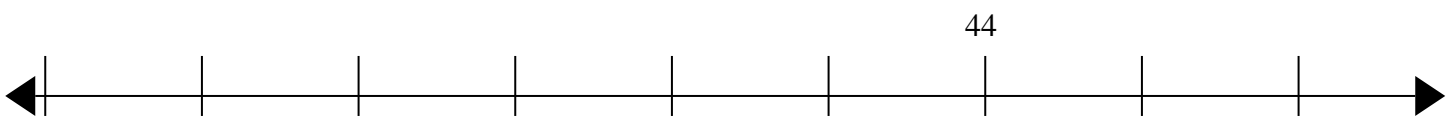

2)

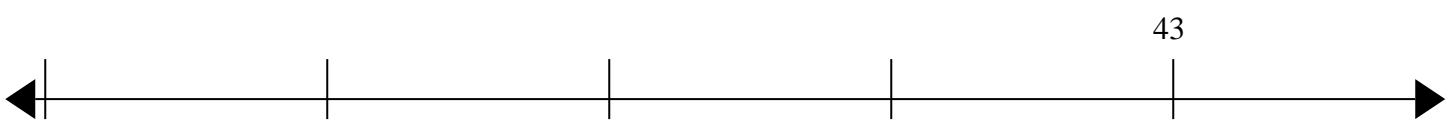

3)

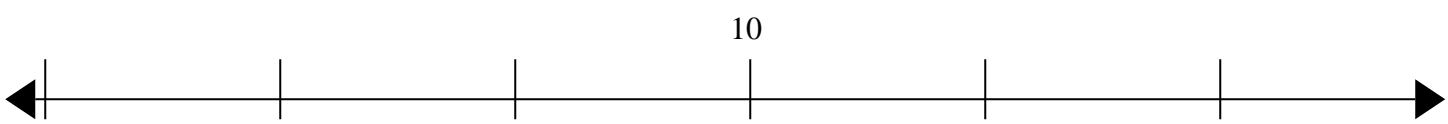

4)

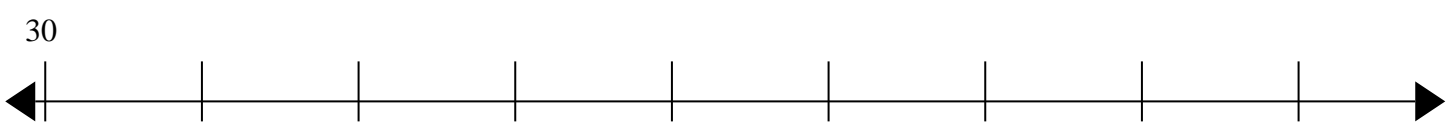

5)

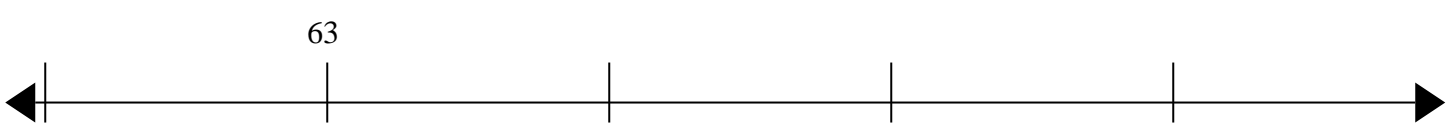

6)

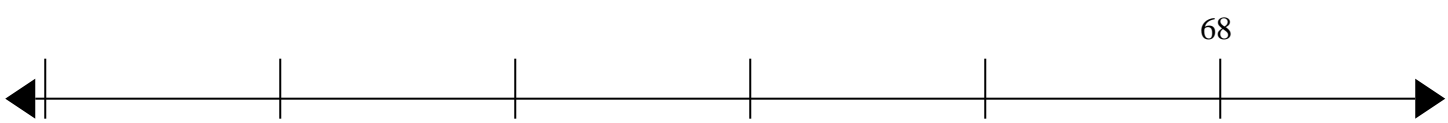

7)

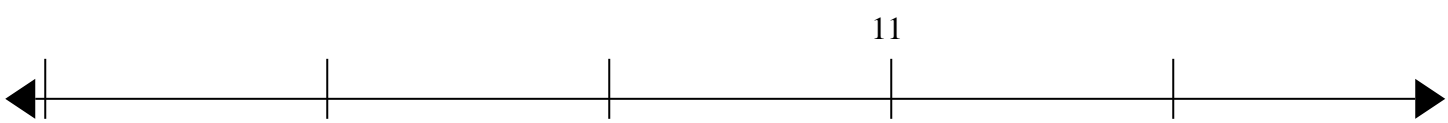

8)

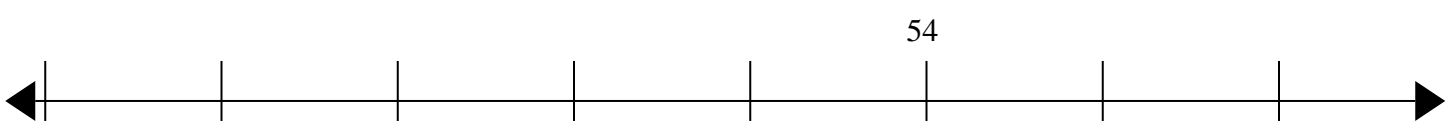

9)

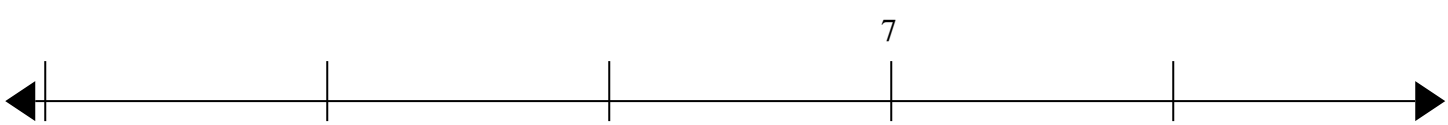

10)

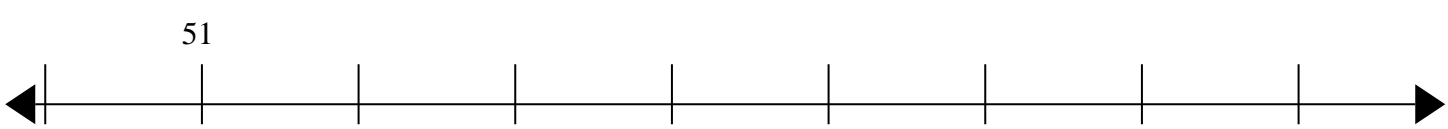

1-10	90	80	70	60	50	40	30	20	10	0

Llenando Rectas Numéricas

Nombre: **Clave De Respuestas**

Llenar los espacios vaciós en la recta numérica. Cada recta numérica se incrementa de a 1.

1)

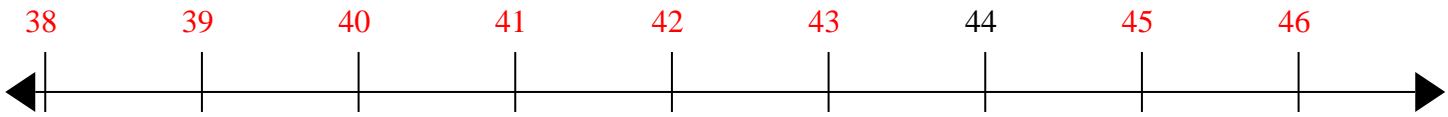

2)

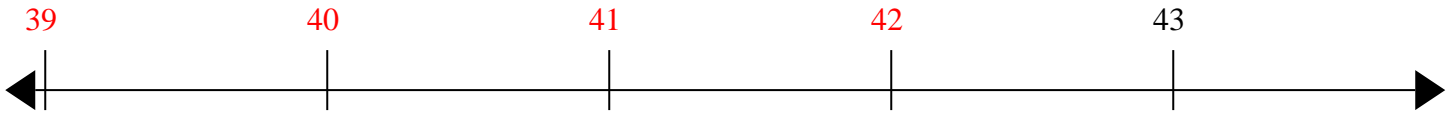

3)

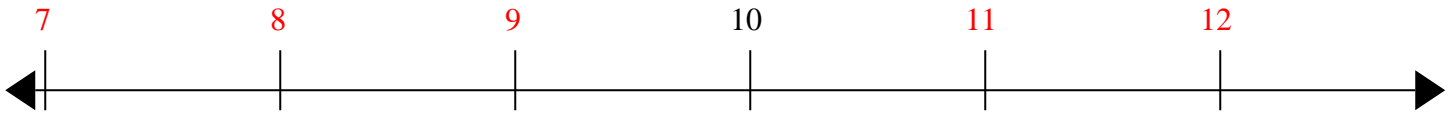

4)

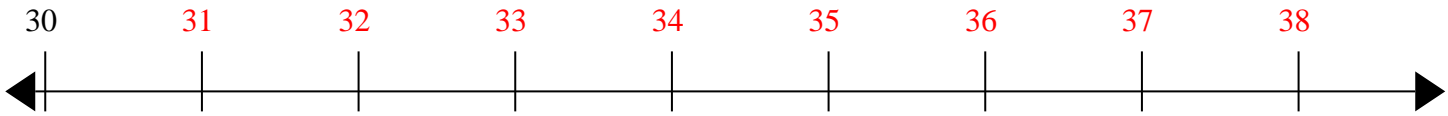

5)

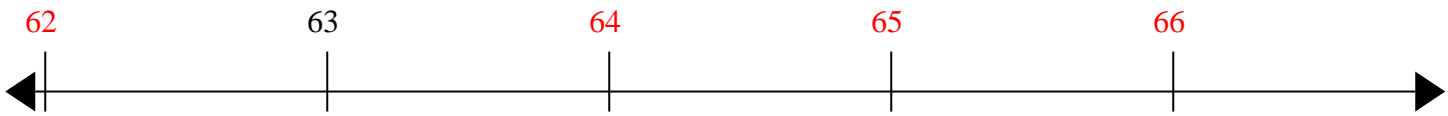

6)

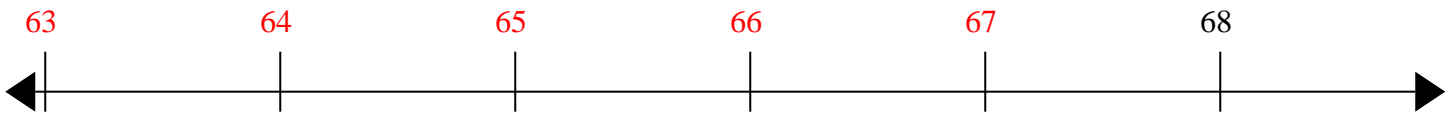

7)

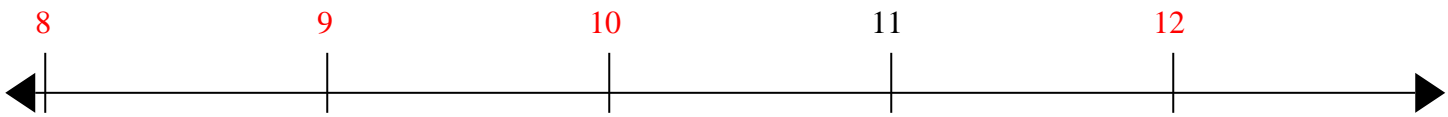

8)

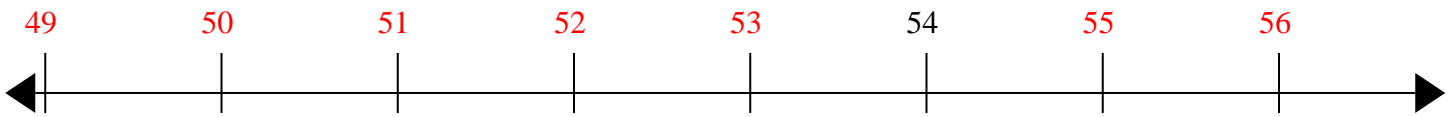

9)

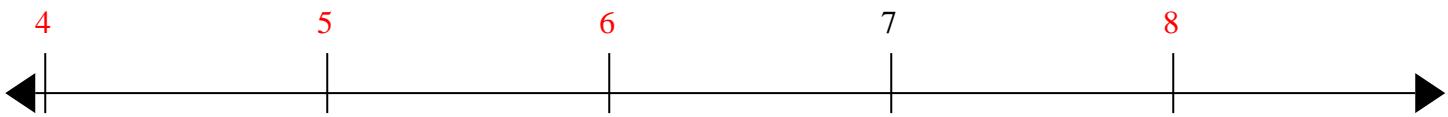

10)

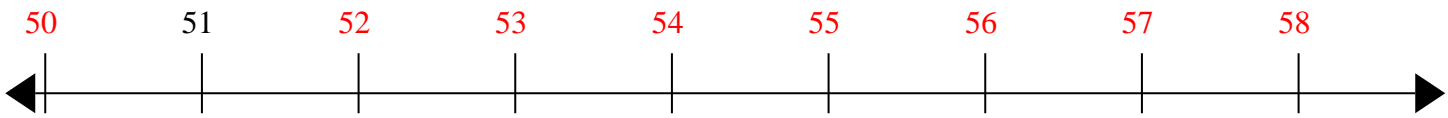

1-10	90	80	70	60	50	40	30	20	10	0